Name: _____

Decimals: Tenths

Write the decimal <u>and</u> the fraction shown by each square.

a.

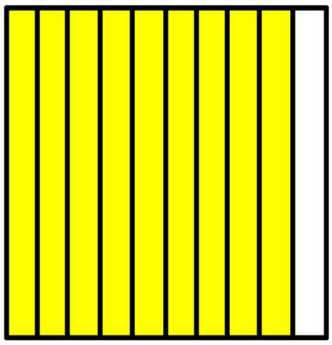

_____

b.

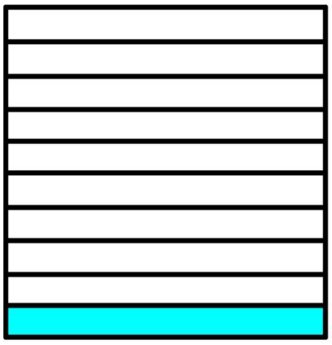

_____

c.

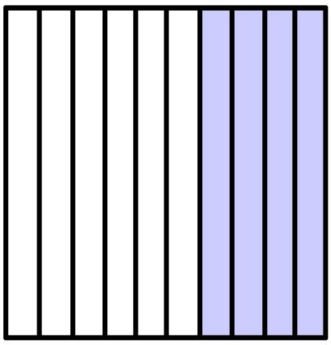

_____

d.

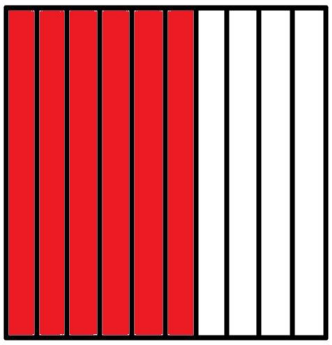

_____

e.

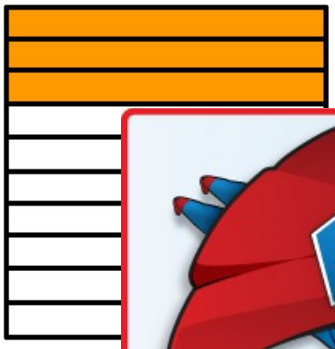

_____

f.

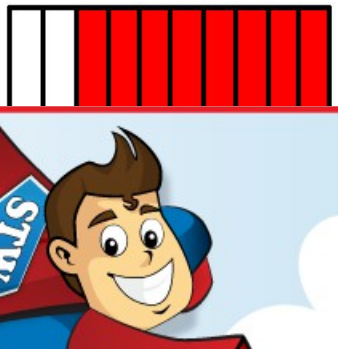

g.

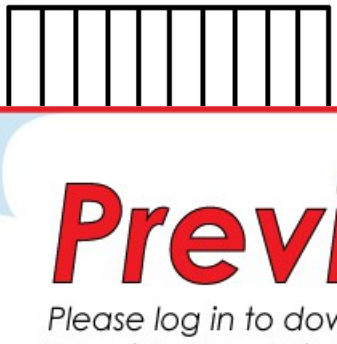

h.

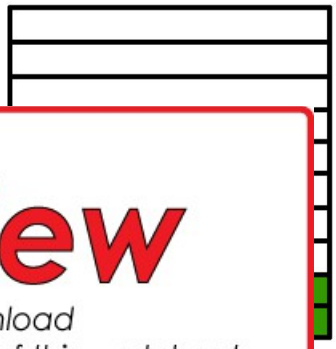

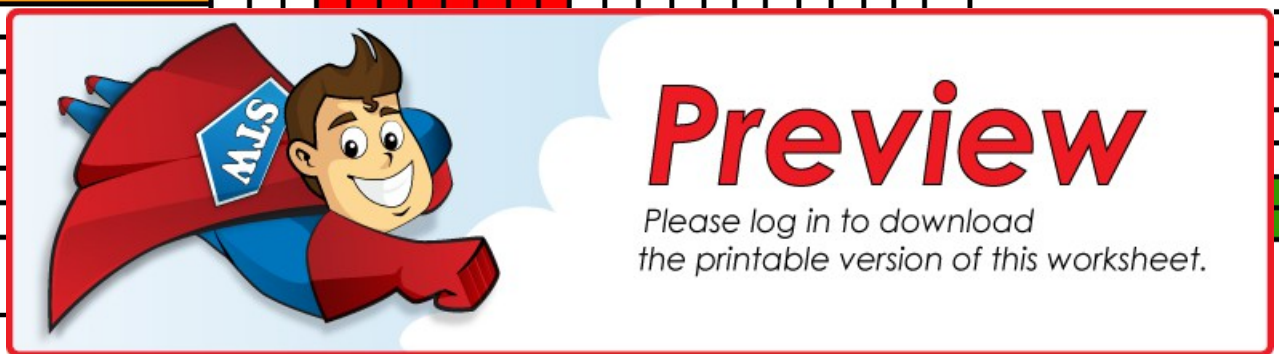

i.

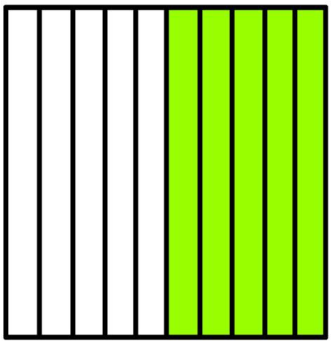

_____

j.

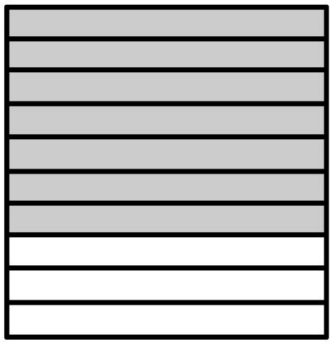

_____

k.

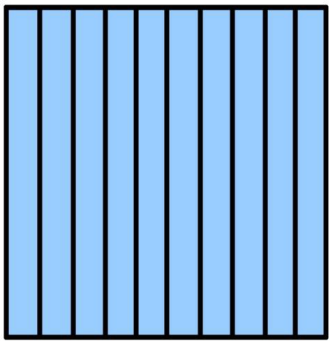

_____

ANSWER KEY

Decimals: Tenths

Write the decimal and the fraction shown by each square.

a.

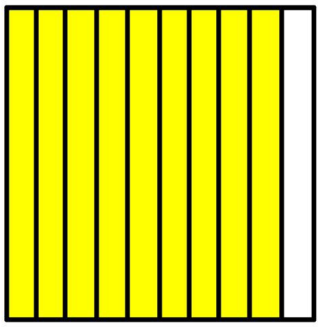

b.

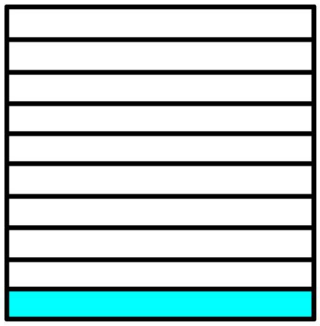

c.

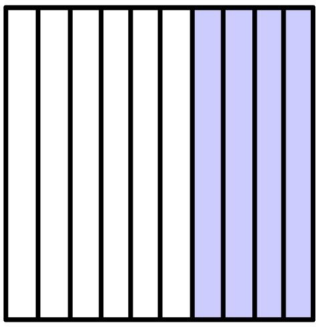

d.

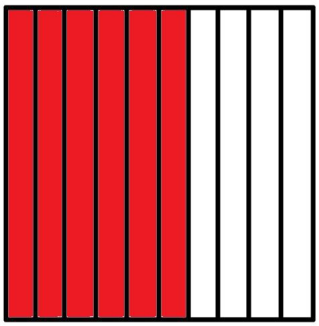

6/10

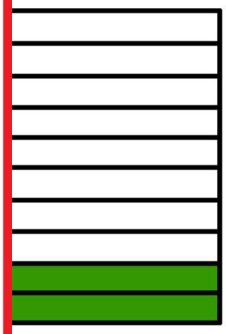

2/10

Preview

Please log in to download
the printable version of this worksheet.

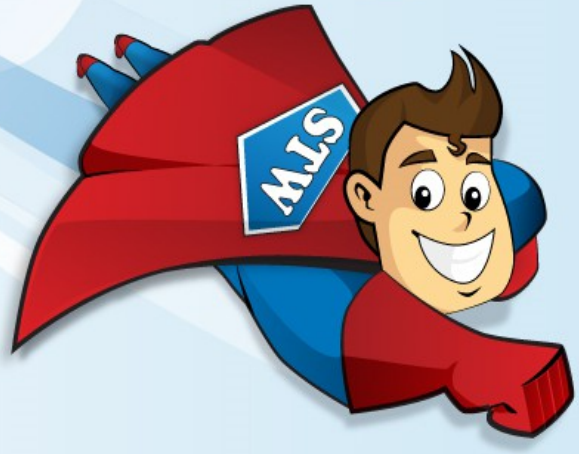