Name: _____

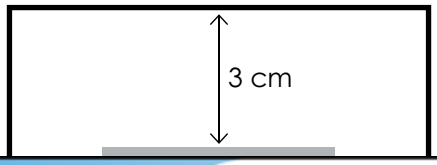

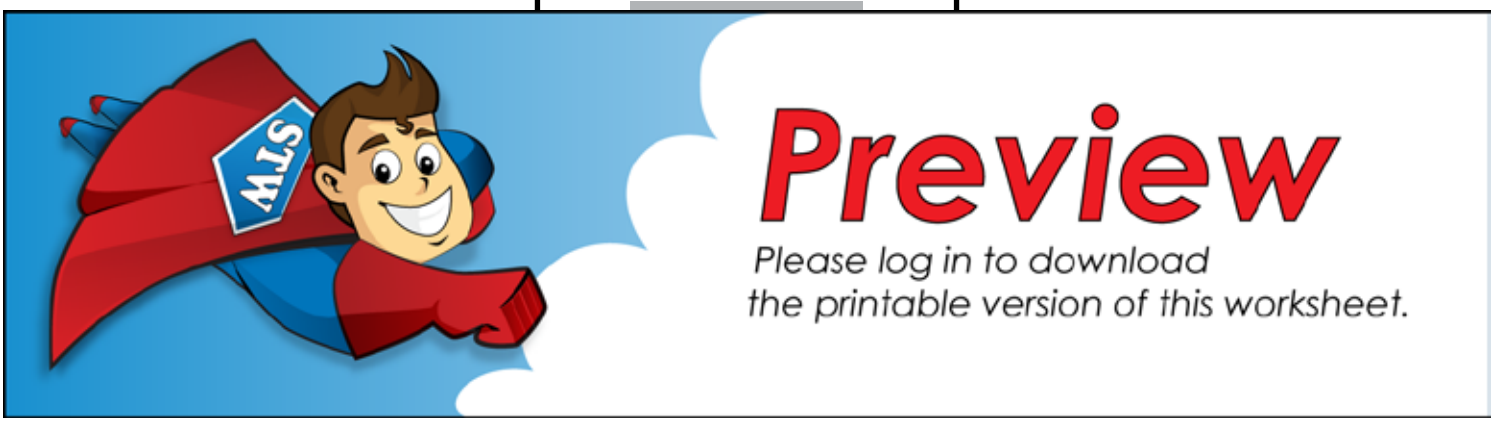

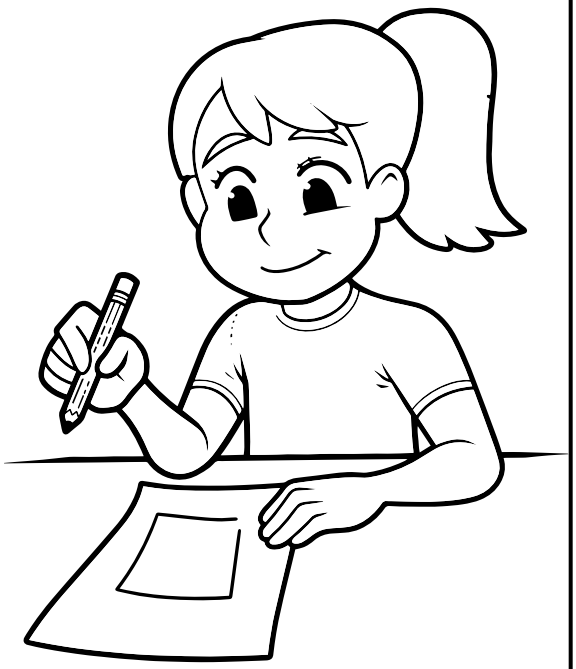

C-141 Area; Operations **Multi-Step**

Daily Word Problem

Rylee drew a square.

Then she drew a rectangle in the middle of it.

Use the diagram below to help you find the area of the shaded rectangle.

answer: _____

Name: _____

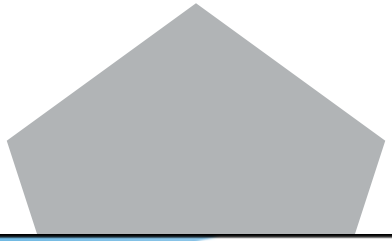

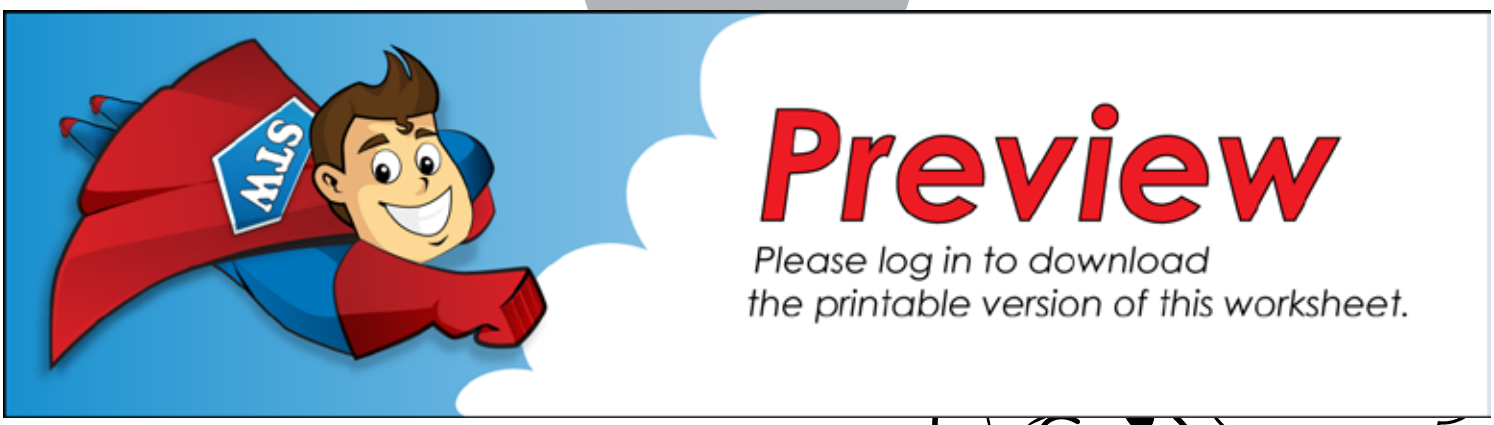

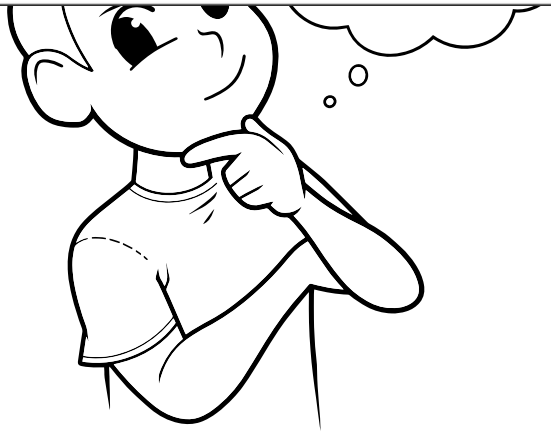

C-142 Perimeter

Daily Word Problem

Carson says that he cannot find the perimeter of the regular pentagon below because he only knows the length of one side. Jace says that the perimeter is 40 cm because 8 × 5 = 40.

answer: _____

_____

_____

Name: _____

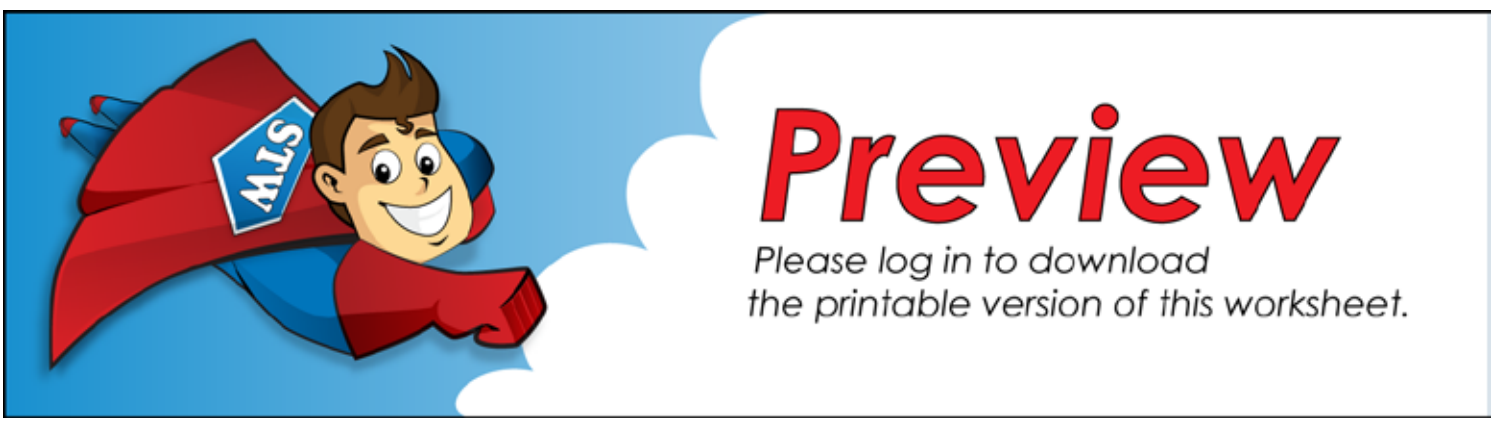

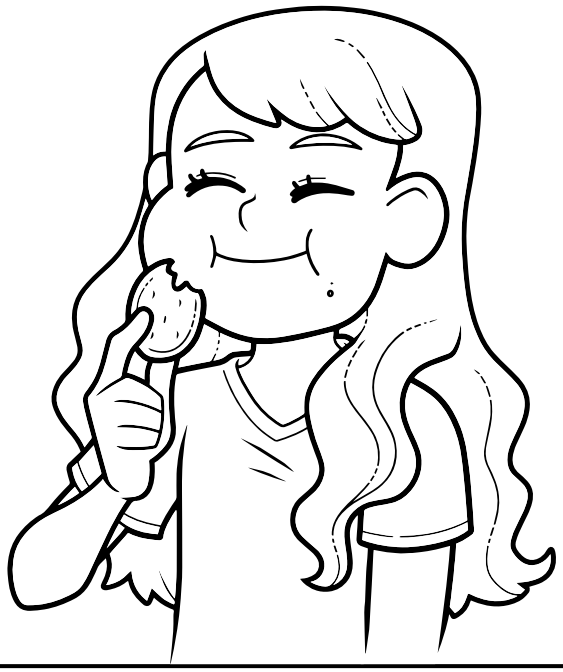

C-143 Fractions

Daily Word Problem

Piper, Easton, and Luis all brought the same number of crackers for snack. Piper ate $\frac{2}{6}$ of her crackers, Easton ate $\frac{5}{8}$ of his crackers, and Luis ate $\frac{2}{4}$ of his crackers.
Who ate the fewest crackers for snack?

Show your work.

answer: _____

Name: _____

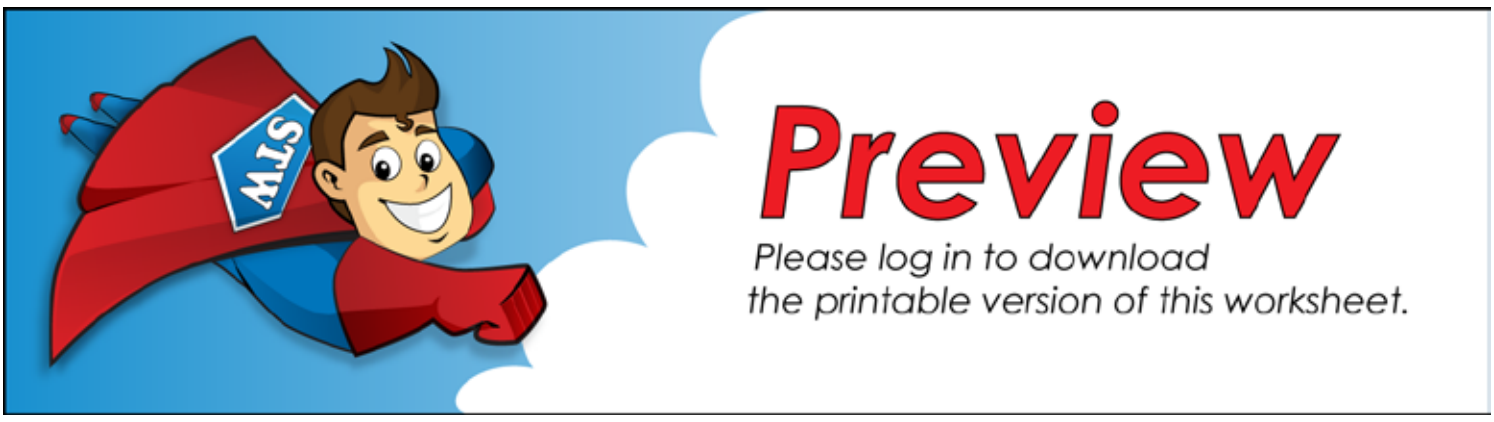

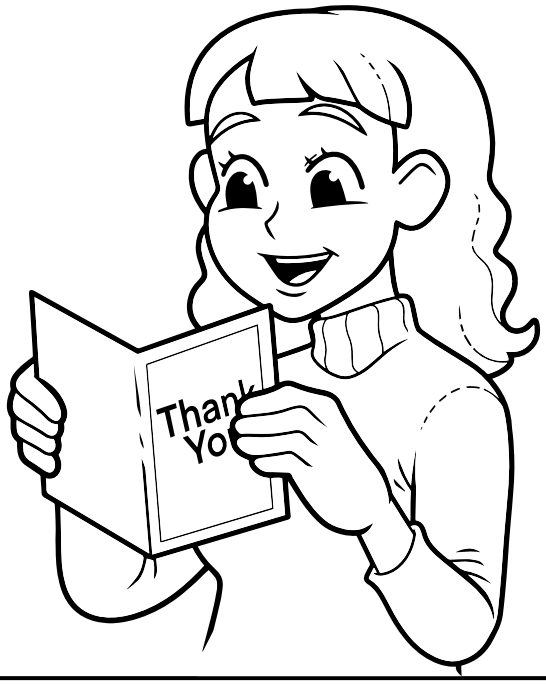

C-144 Operations **Multi-Step**

Daily Word Problem

Naomi bought 3 boxes of thank you cards.
Each box had 8 cards.
Naomi put all the cards together and then split them into groups of 6.
How many cards did she put in each group?

Show your work.

answer: _____

Name: _____

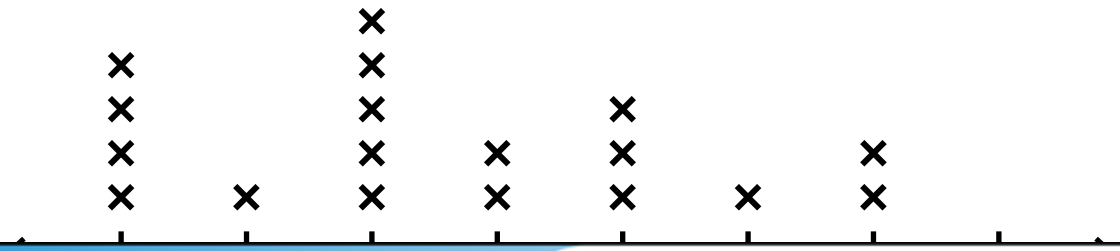

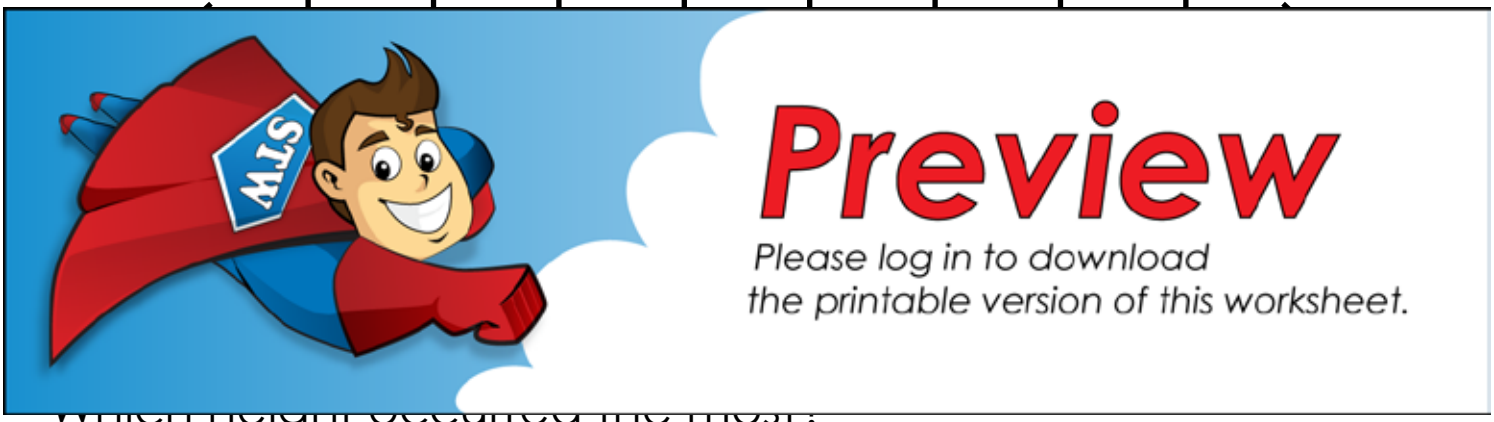

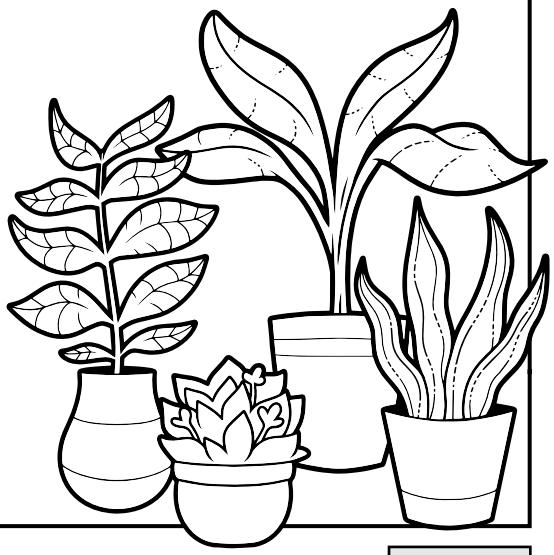

C-145 Reading and Interpreting Data on a Line Plot

Daily Word Problem

Mr. Bell's class is growing plants.

The line plot below shows the height in inches of the plants.

Use the data from the line plot to answer the questions.

Which height occurred the most? _____

How many more plants are 1 inch tall than 2 inches tall? _____

C-141 through C-145 ANSWERS

Daily Word Problem

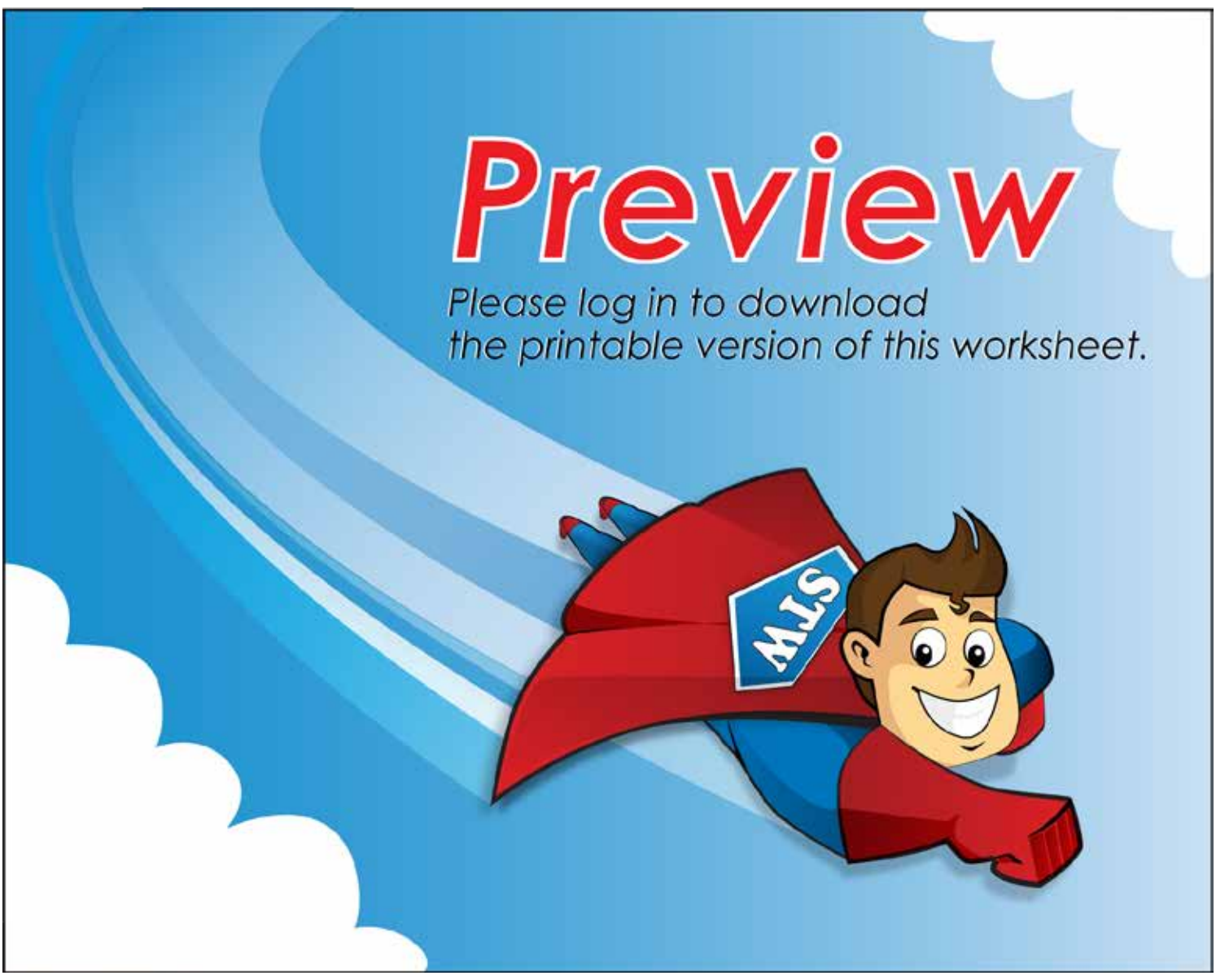

Super Teacher Worksheets - *www.superteacherworksheets.com*