Name: _____

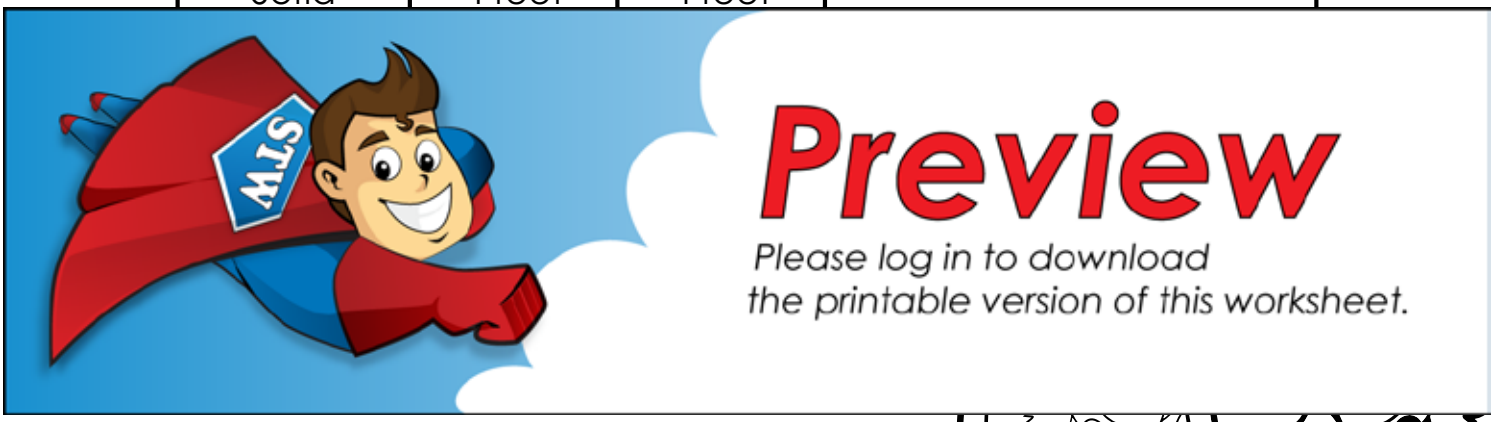

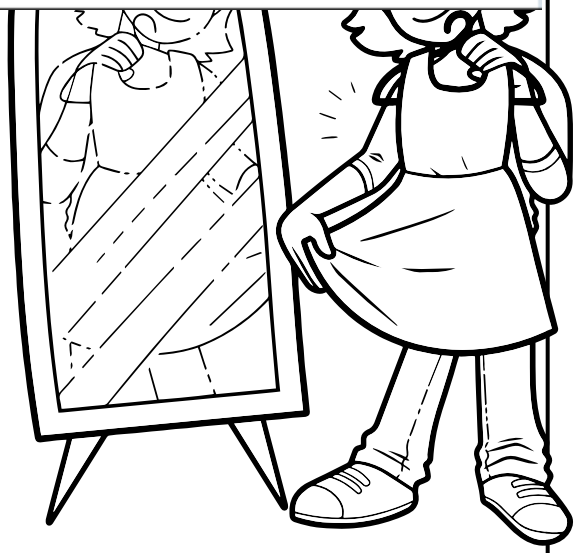

C-131 Area; Operations **Multi-Step**

Daily Word Problem

Sofia, Juliana, and Evelyn are comparing the size of their closets. Juliana says that her closet has the largest area because it's the longest. Is she correct? Why or why not? Complete the chart below to support your answer.

Name	Length (feet)	Width (feet)	Area (square feet)
Sofia	4 feet	4 feet	

answer: _____

_____

Name: _____

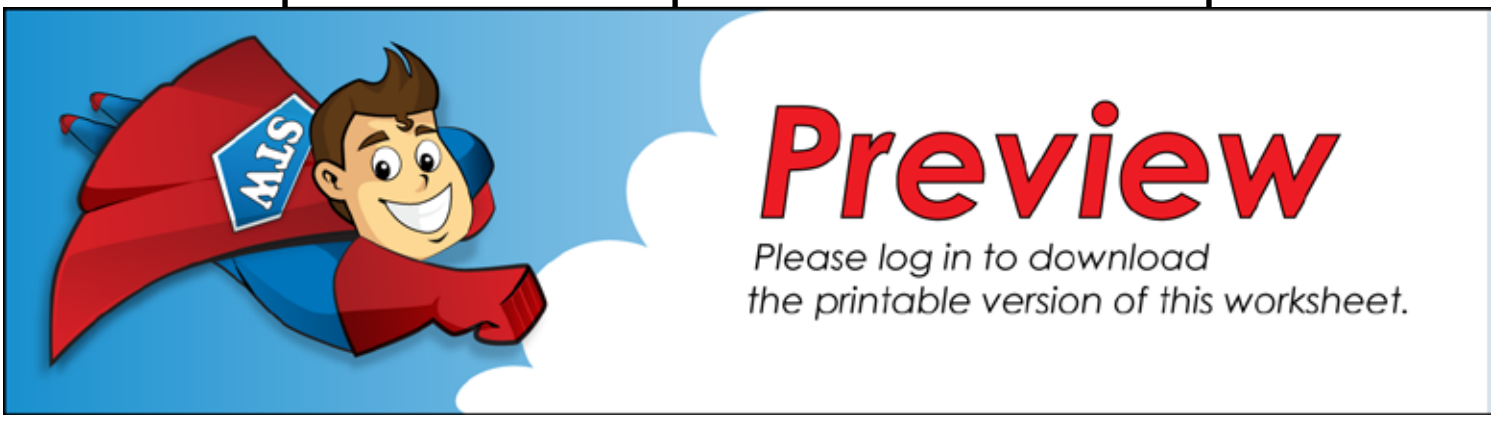

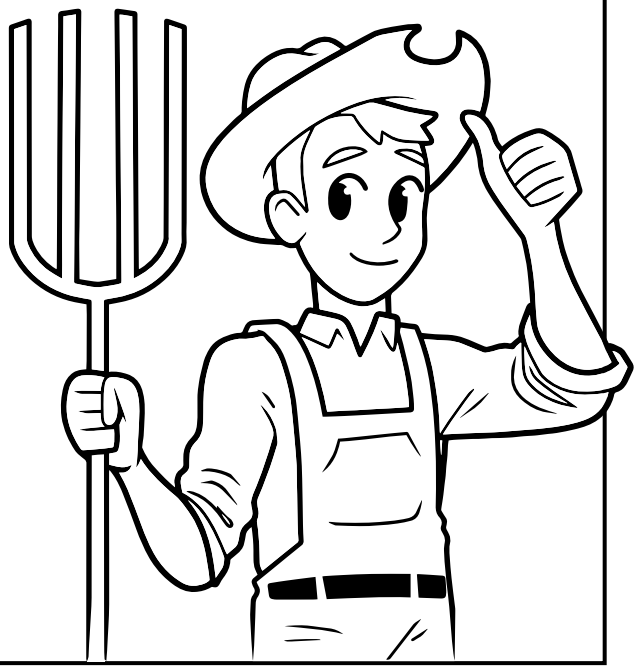

C-132 Comparing Fractions

Daily Word Problem

The chart below shows the fraction of corn, beans, and squash that a farmer plants in his field.

Name	Amount Planted
corn	$\frac{1}{3}$ of the field
beans	$\frac{1}{6}$ of the field

answer: _____

Name: _____

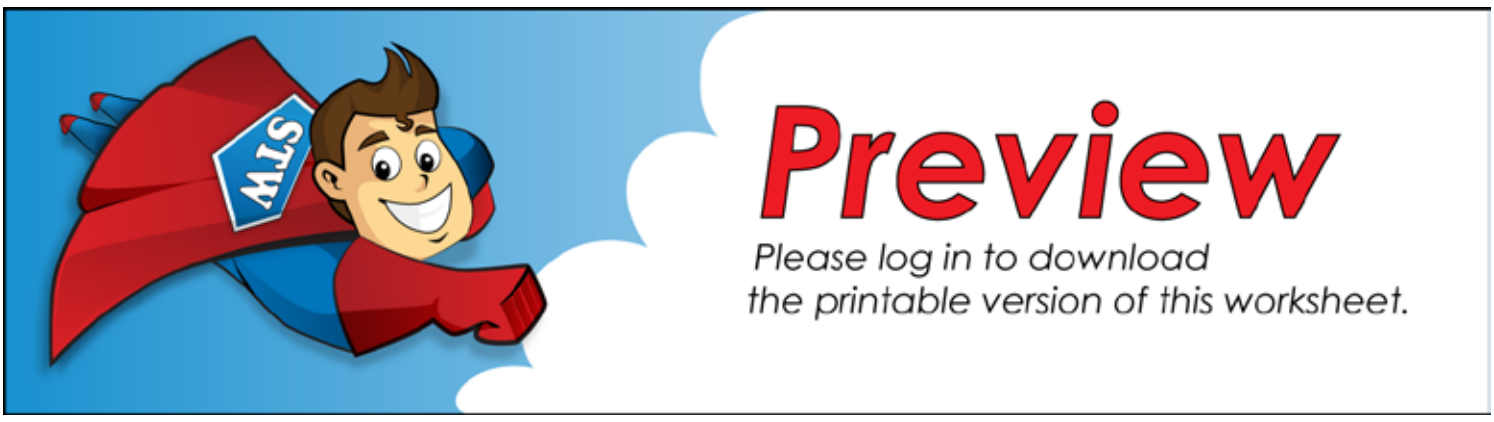

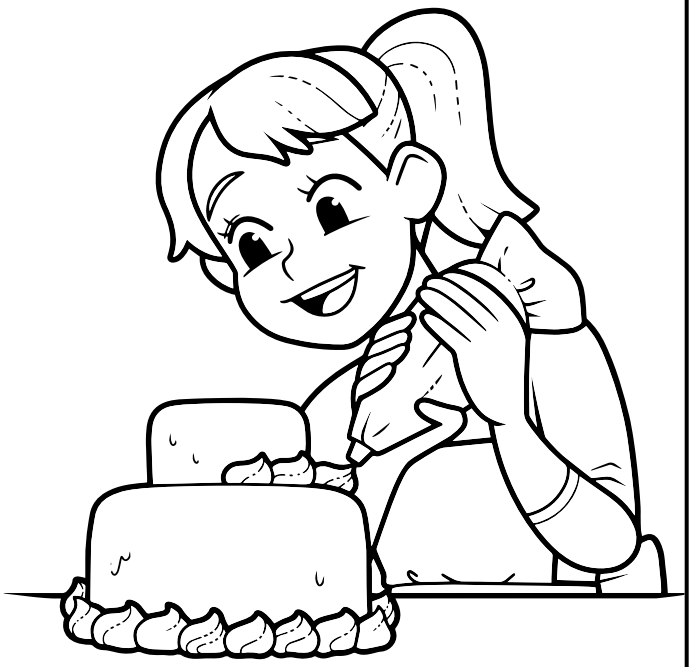

C-133 Elapsed Time

Daily Word Problem

Mariana is baking a cake.
The cake needs to bake in the oven for 30 minutes.
If she puts the cake in the oven at 5:43 p.m., what time will she need to take it out of the oven?

Show your work.

answer: _____

Name: _____

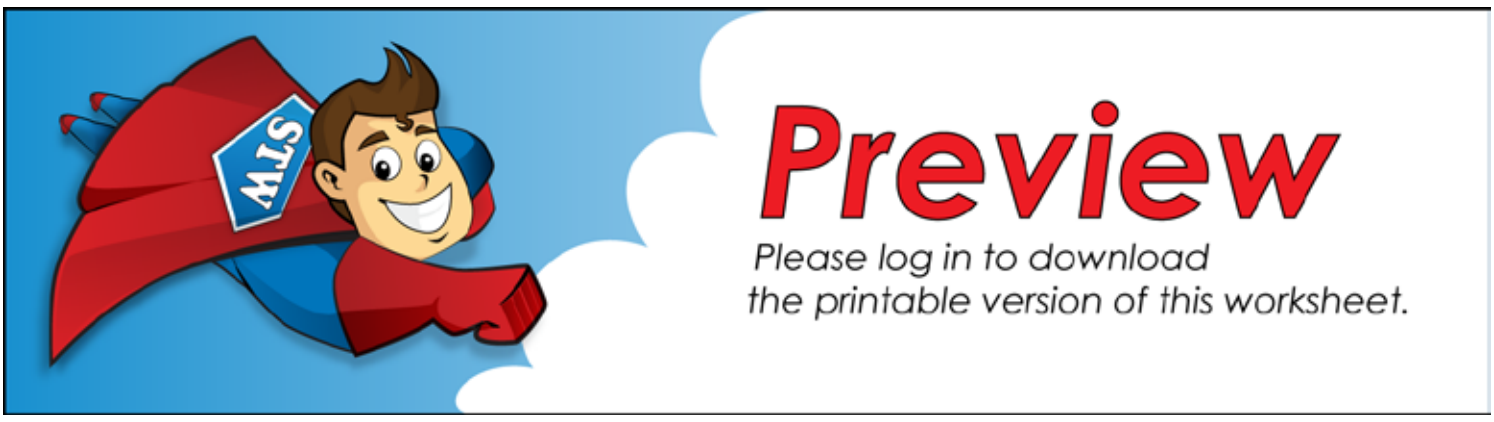

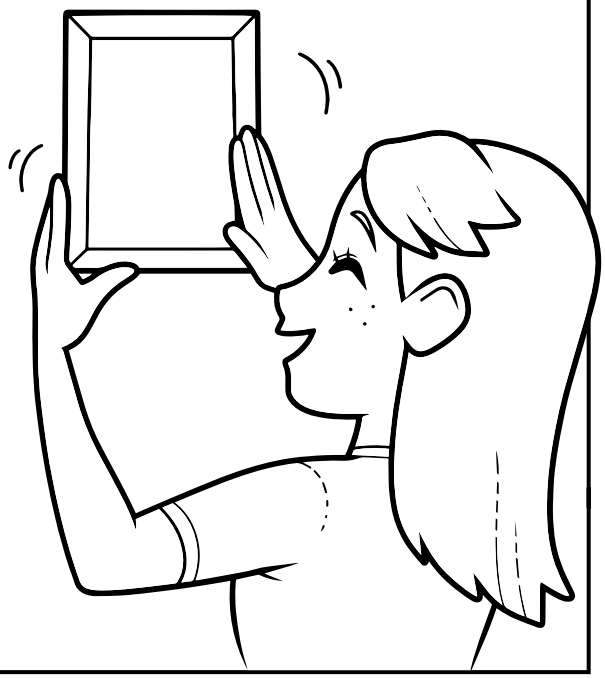

C-134 Area; Operations **Multi-Step**

Daily Word Problem

Ella bought a photo frame that measured 3 inches by 5 inches. Then she went to the photo store and printed a photo that measured 4 inches by 6 inches.

What is the area of the frame? _____

What is the area of the photo? _____

Name: _____

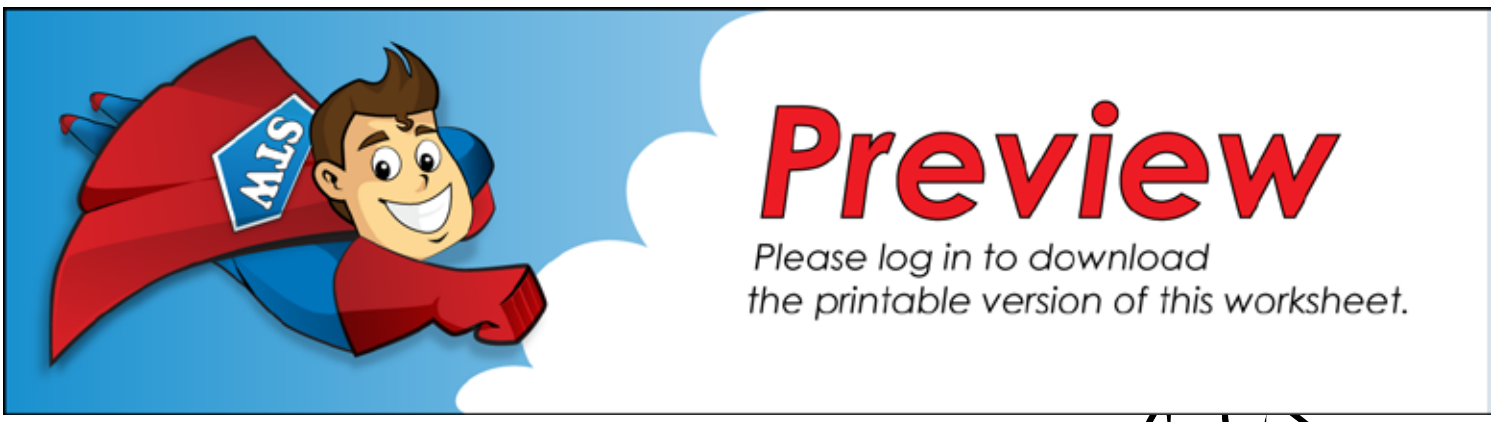

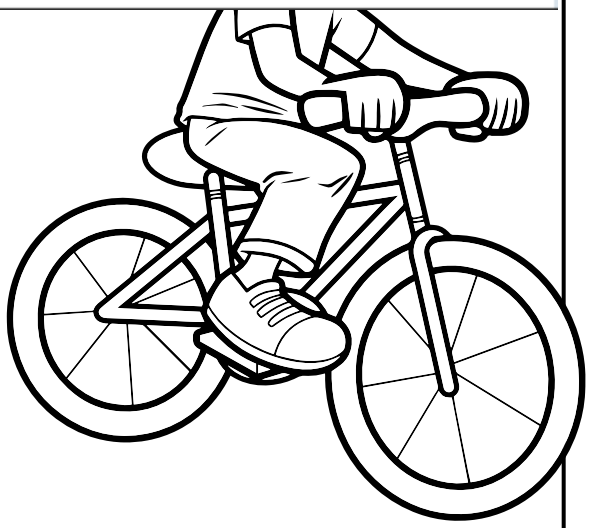

C-135 Comparing Fractions

Daily Word Problem

Elijah and Amelia both ride their bikes to school.
The distance of Elijah's bike ride is $\frac{5}{8}$ of a mile.
The distance of Amelia's bike ride is $\frac{5}{6}$ of a mile.
Elijah says that he bikes farther than Amelia because 8 is greater than 6. Is he correct? Why or why not?

Show your work. Draw a picture.

answer: _____

_____

C-131 through C-135 ANSWERS

Daily Word Problem

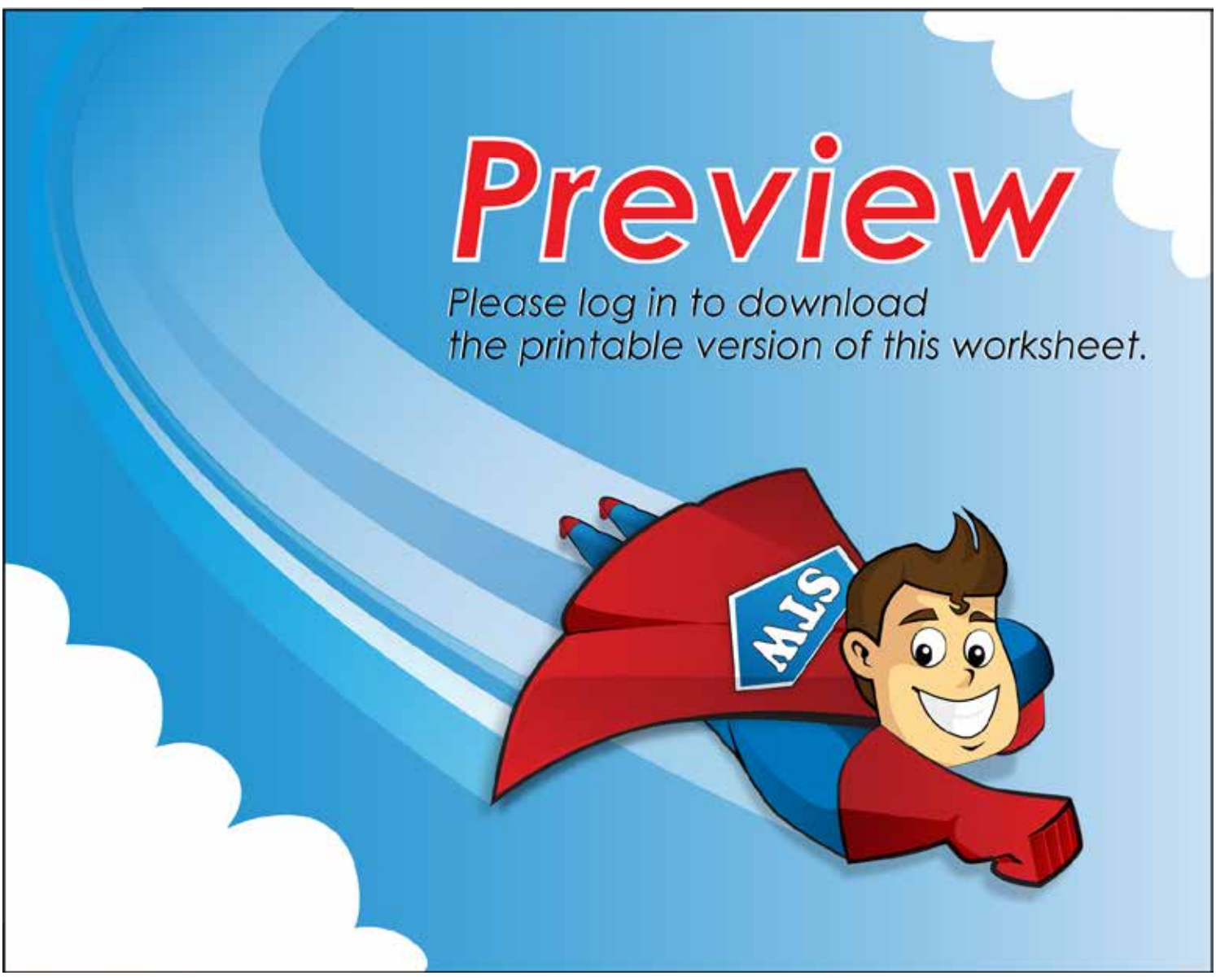

Super Teacher Worksheets - *www.superteacherworksheets.com*