Name: _____

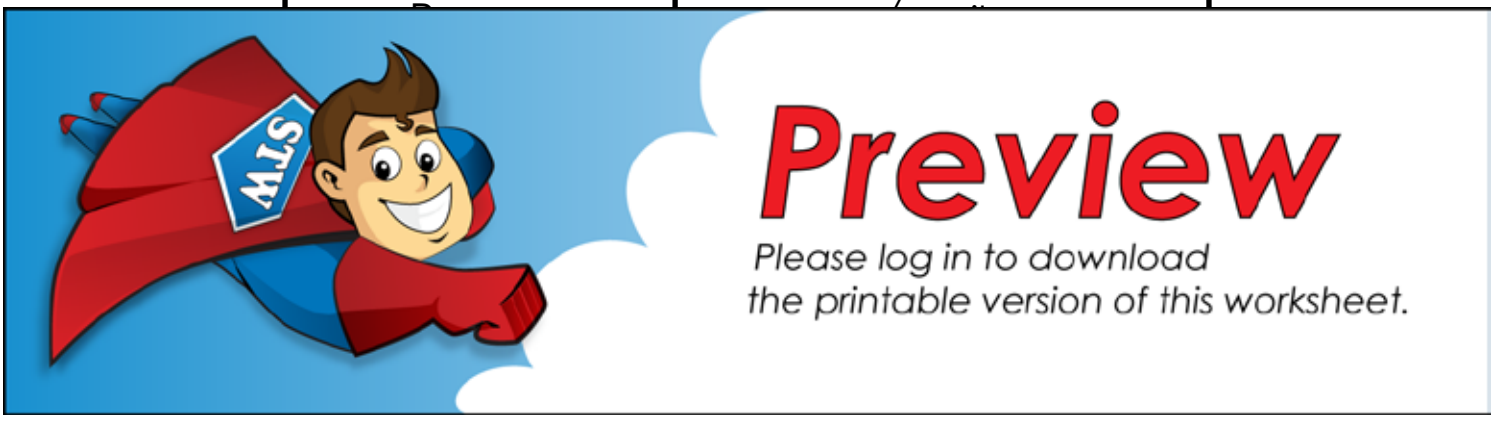

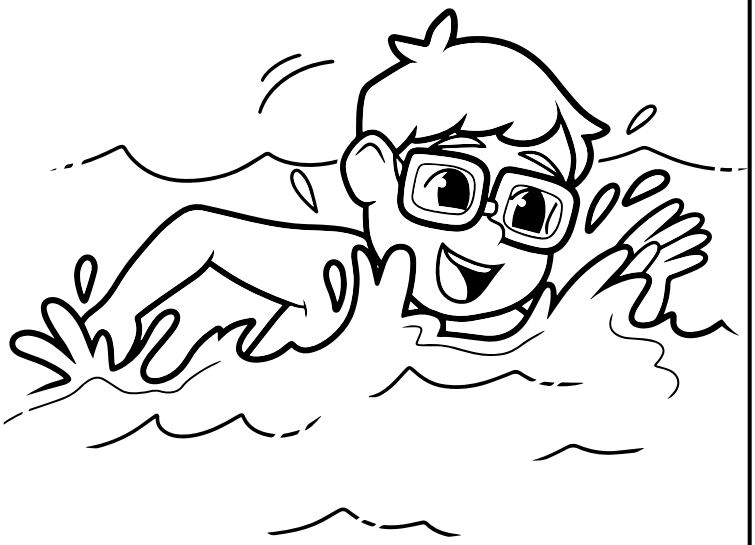

C-126 Comparing Fractions

Daily Word Problem

Kenji, Rowan, and Otto wanted to see how far they could swim in fifteen minutes. They recorded their results in the chart below.

Name	Distance They Swam
Kenji	$\frac{5}{8}$ mile
[illegible]	7 [illegible]

answer: _____

Name: _____

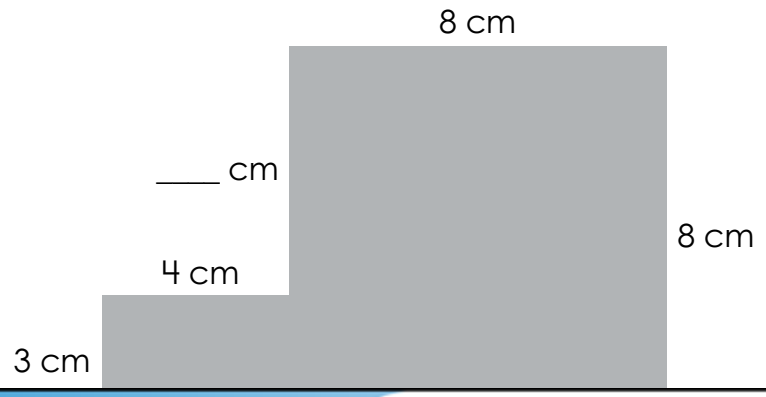

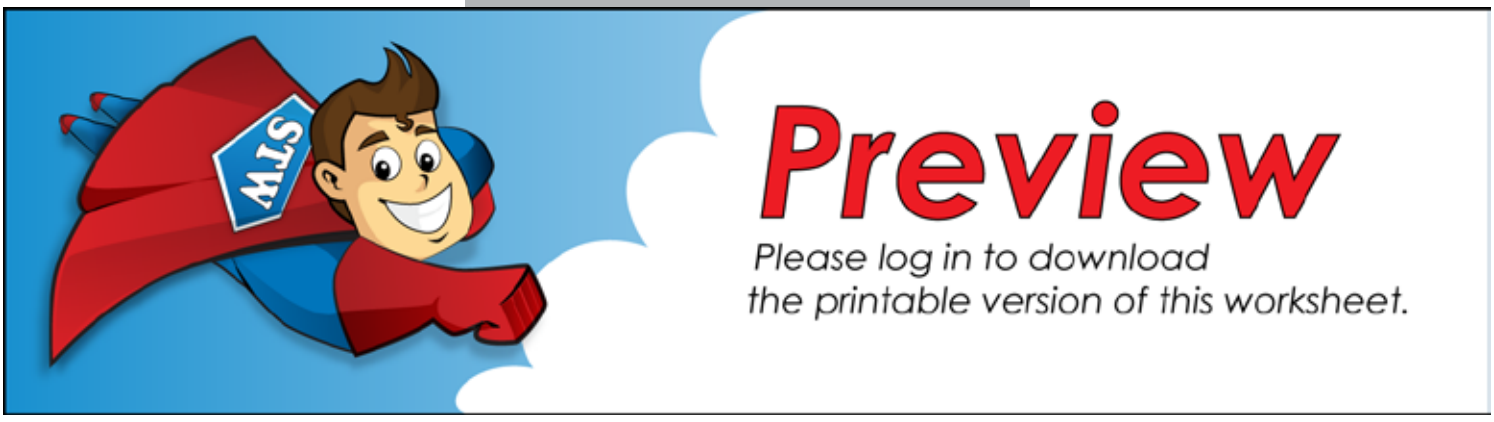

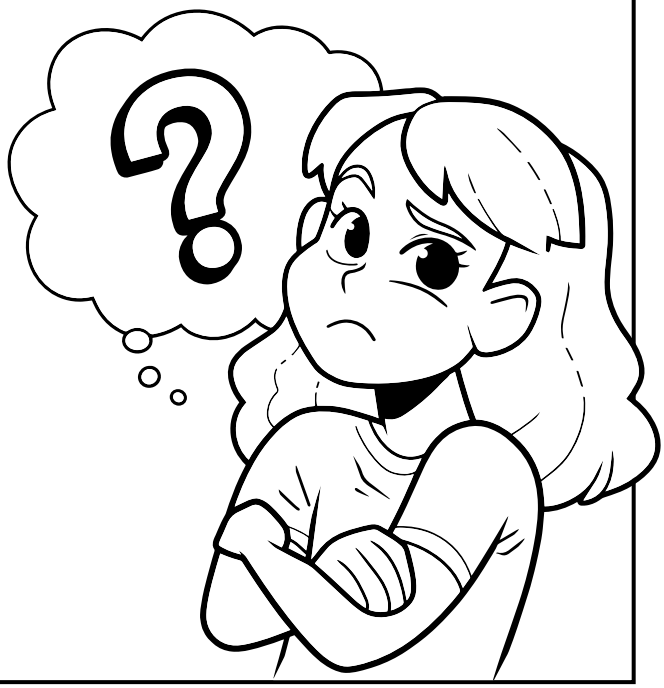

C-127 Perimeter **Multi-Step**

Daily Word Problem

Find the missing side lengths of the shape below.

answer: _____

Name: _____

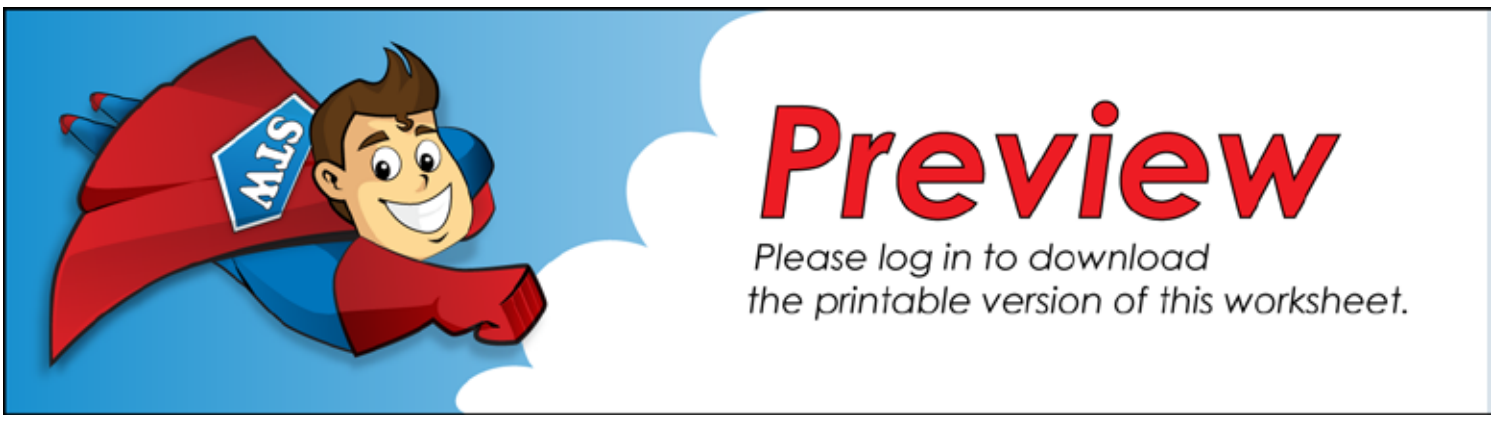

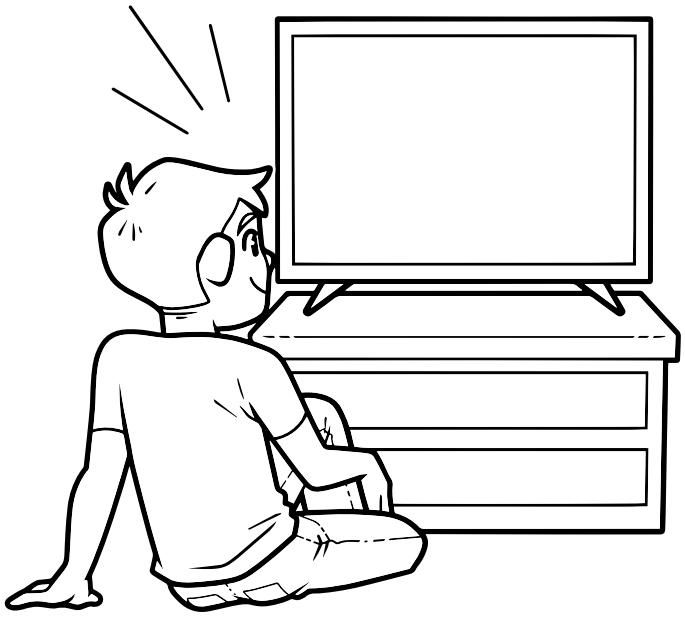

C-128 Elapsed Time

Daily Word Problem

Raynash started watching a show at 7:17 p.m.

The show ended at 7:52 p.m.

How long was the show?

Show your work.

answer: _____

Name: _____

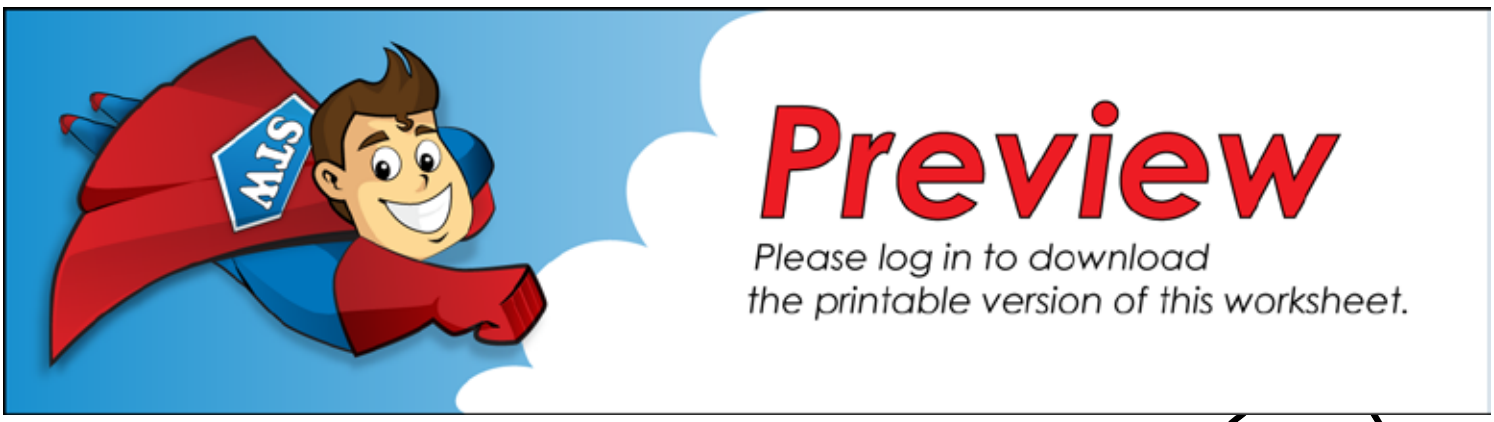

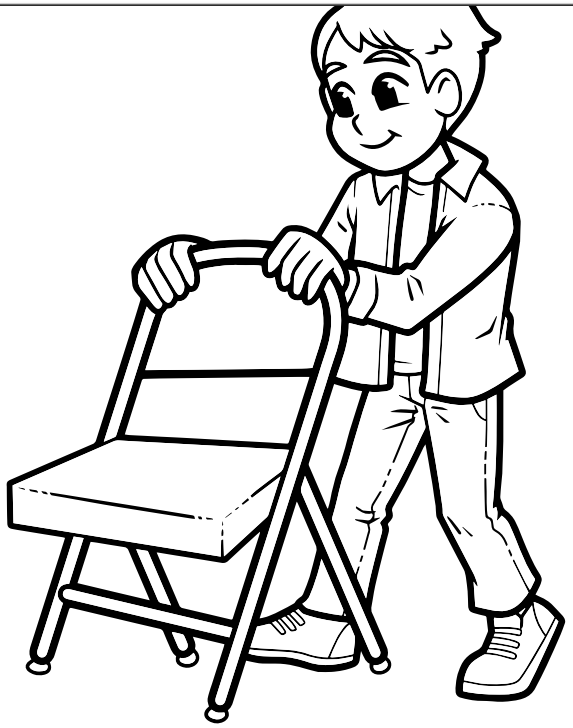

C-129 Operations Single-Step

Daily Word Problem

Mr. Malik is setting up chairs in the gym for a school performance.
They are expecting to have 72 audience members.
If Mr. Malik wants 8 chairs in each row, how many rows of chairs will there be?

Show your work.

answer: _____

Name: _____

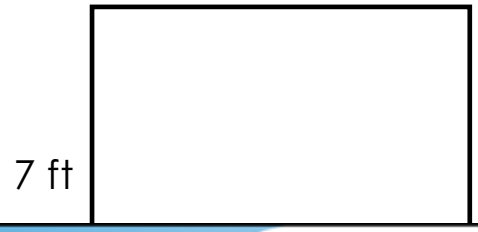

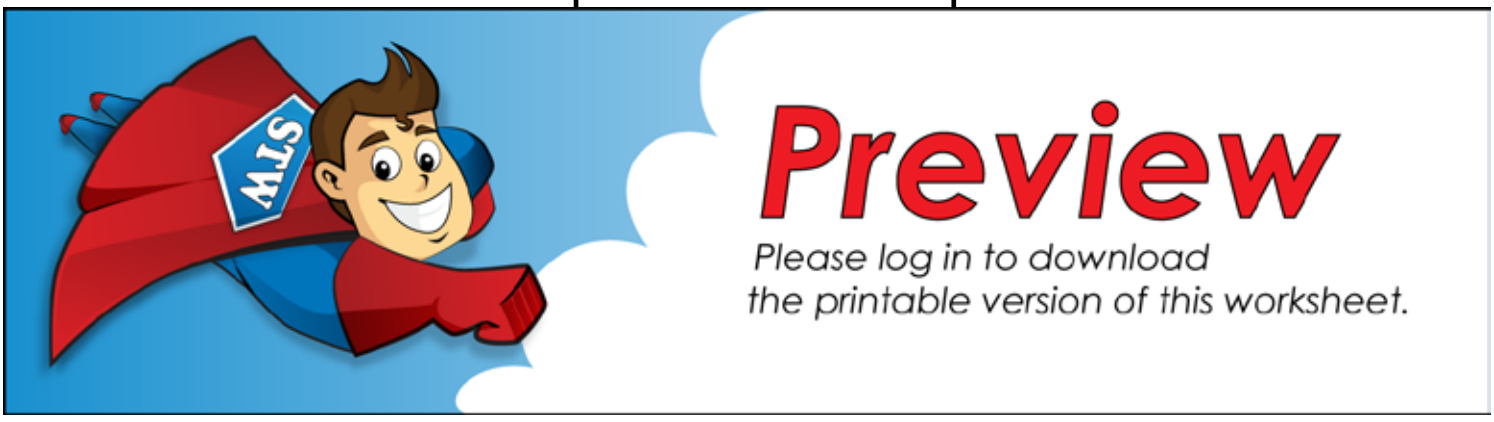

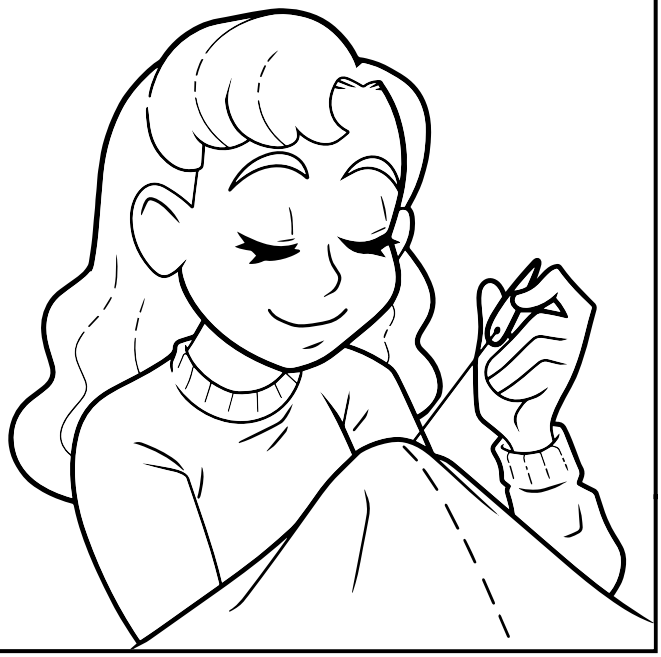

C-130 Area; Operations **Multi-Step**

Daily Word Problem

Addison is making a large quilt.

She needs two pieces of fabric that are the same size.

One of the pieces of fabric is shown below.

answer: _____

C-126 through C-130 ANSWERS

Daily Word Problem

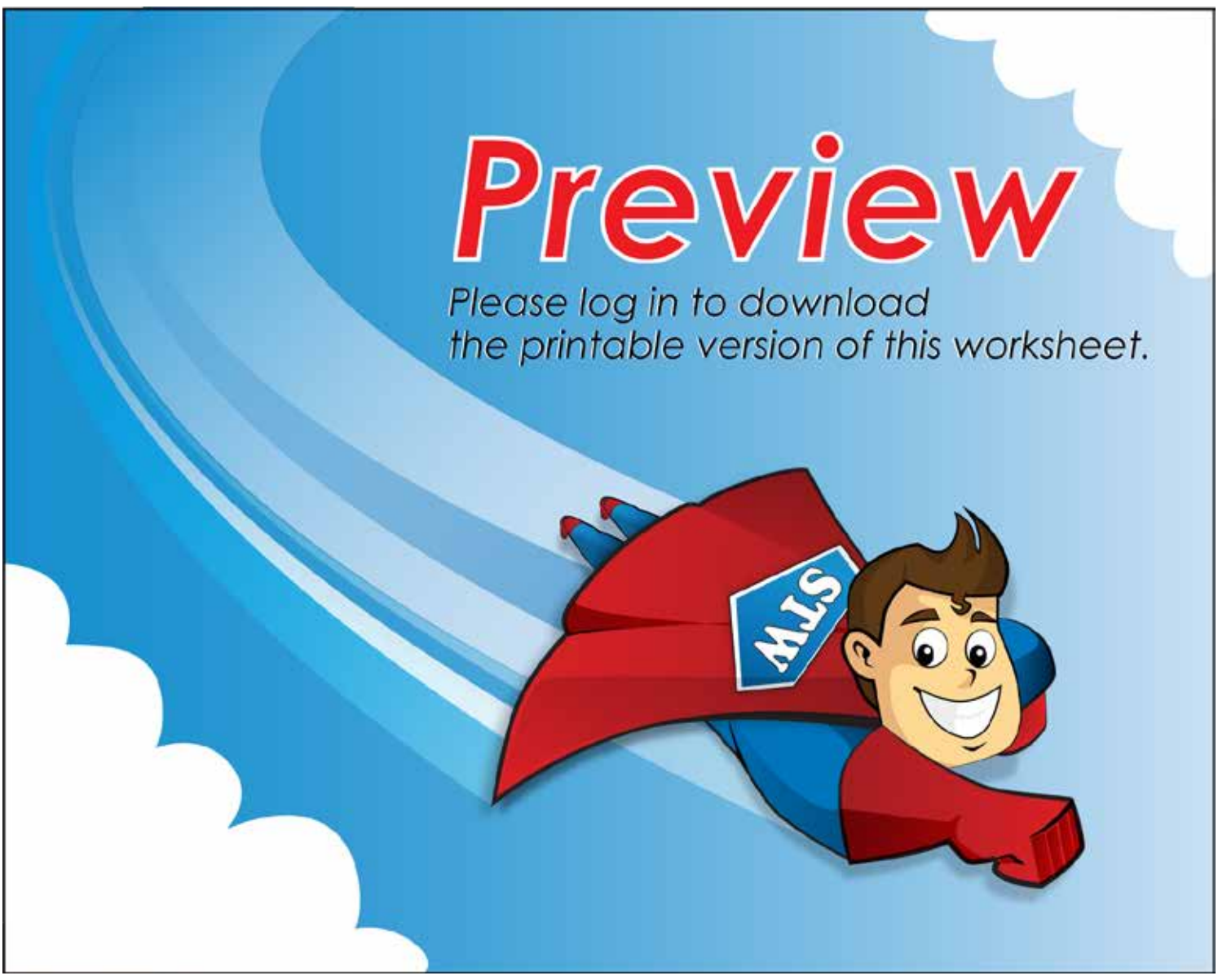

200159