Name: _____

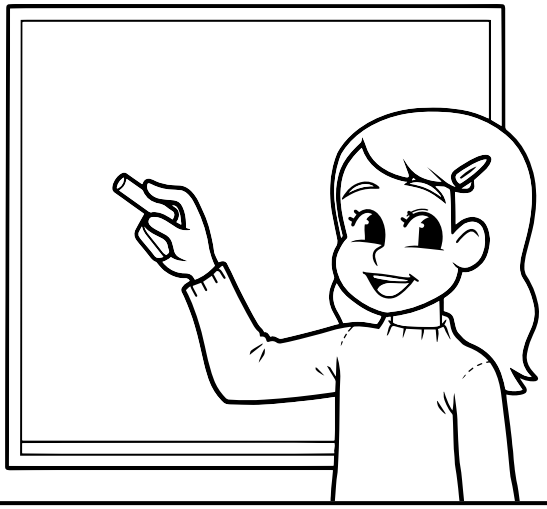

A-91

Daily Word Problem

Mrs. Green's class voted on their favorite colors. Their votes are in the tally chart.

Red	Blue	Yellow
IIII	~~IIII~~ II	~~IIII~~

Preview
Please log in to download the printable version of this worksheet.

How many students like yellow? _____

How many students voted in all? _____

Name: _____

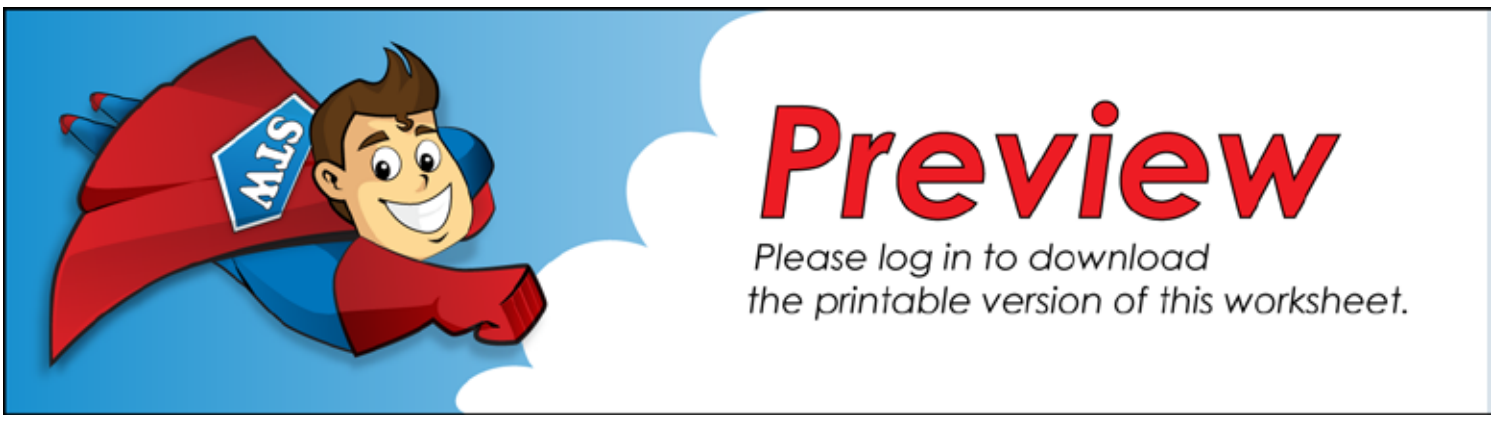

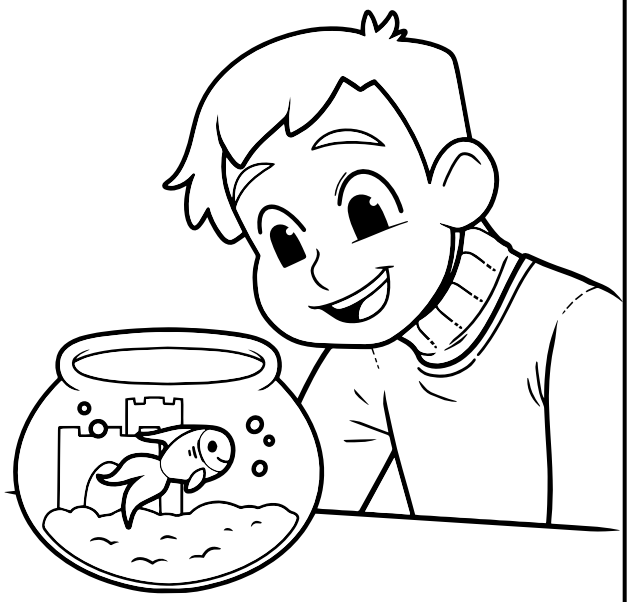

A-92

Daily Word Problem

Matt has 7 pet fish.

Nick has 6 more pet fish than Matt.

How many pet fish does Nick have?

answer: _____

Name: _____

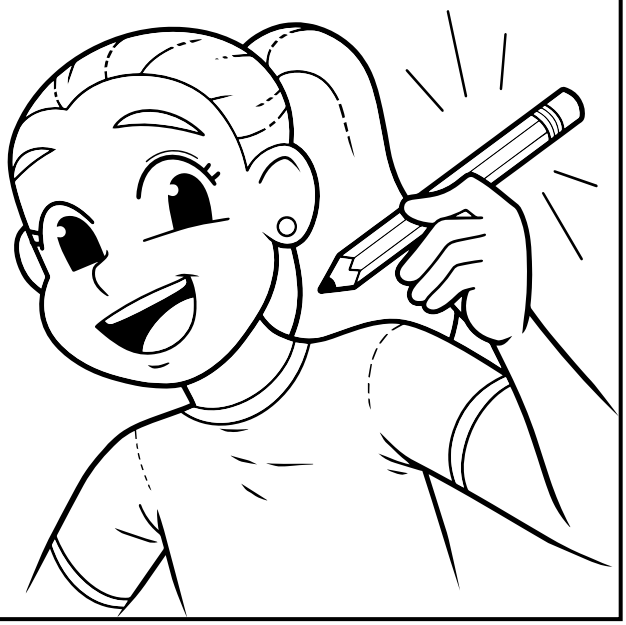

A-93

Daily Word Problem

Maya has 8 pencils.

Her mom gives her some more pencils.

Preview
Please log in to download the printable version of this worksheet.

Show your work.

answer: _____

Name: _____

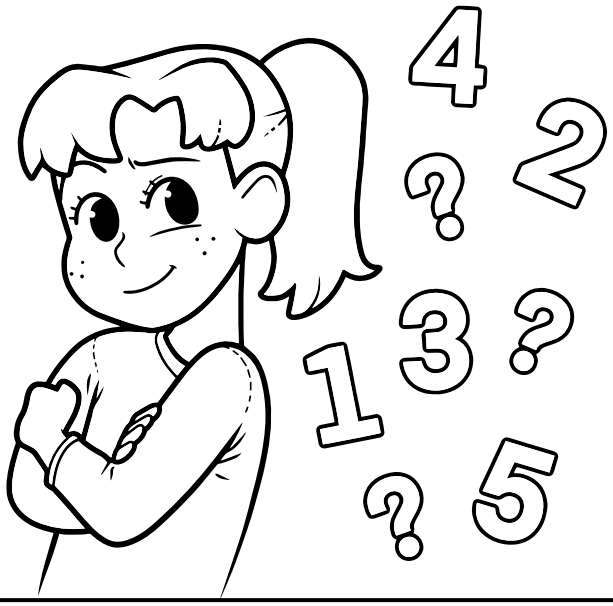

A-94

Daily Word Problem

Shay is counting by ones.

She starts at 104. She ends at 115.

Fill in the numbers to show how she counted.

Preview
Please log in to download
the printable version of this worksheet.

_____, 115

Name: _____

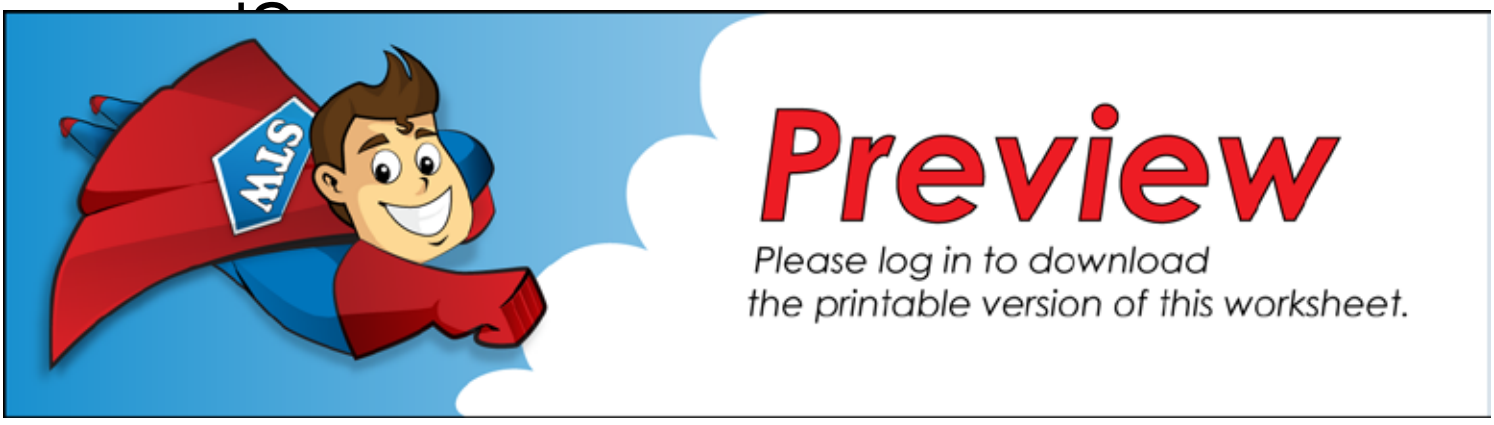

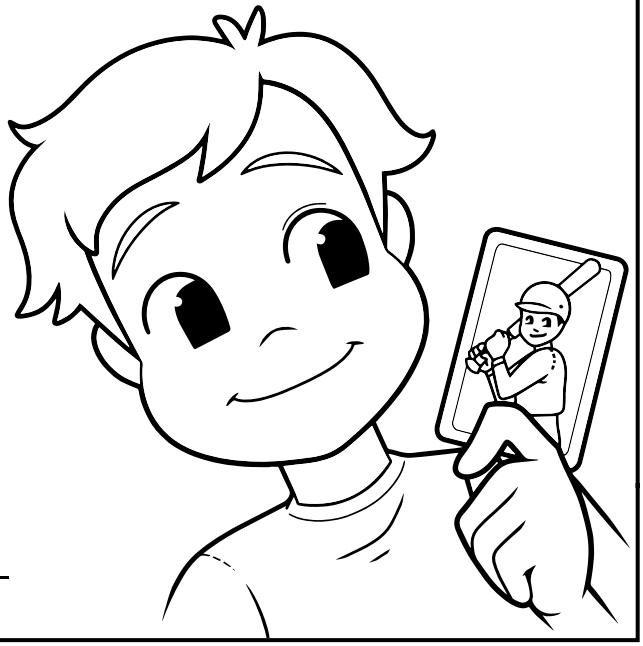

A-95

Daily Word Problem

Trae has 14 baseball cards.

He wants 20 baseball cards total.

How many more cards does he

answer: _____

A-91 through A-95 ANSWERS

Daily Word Problem

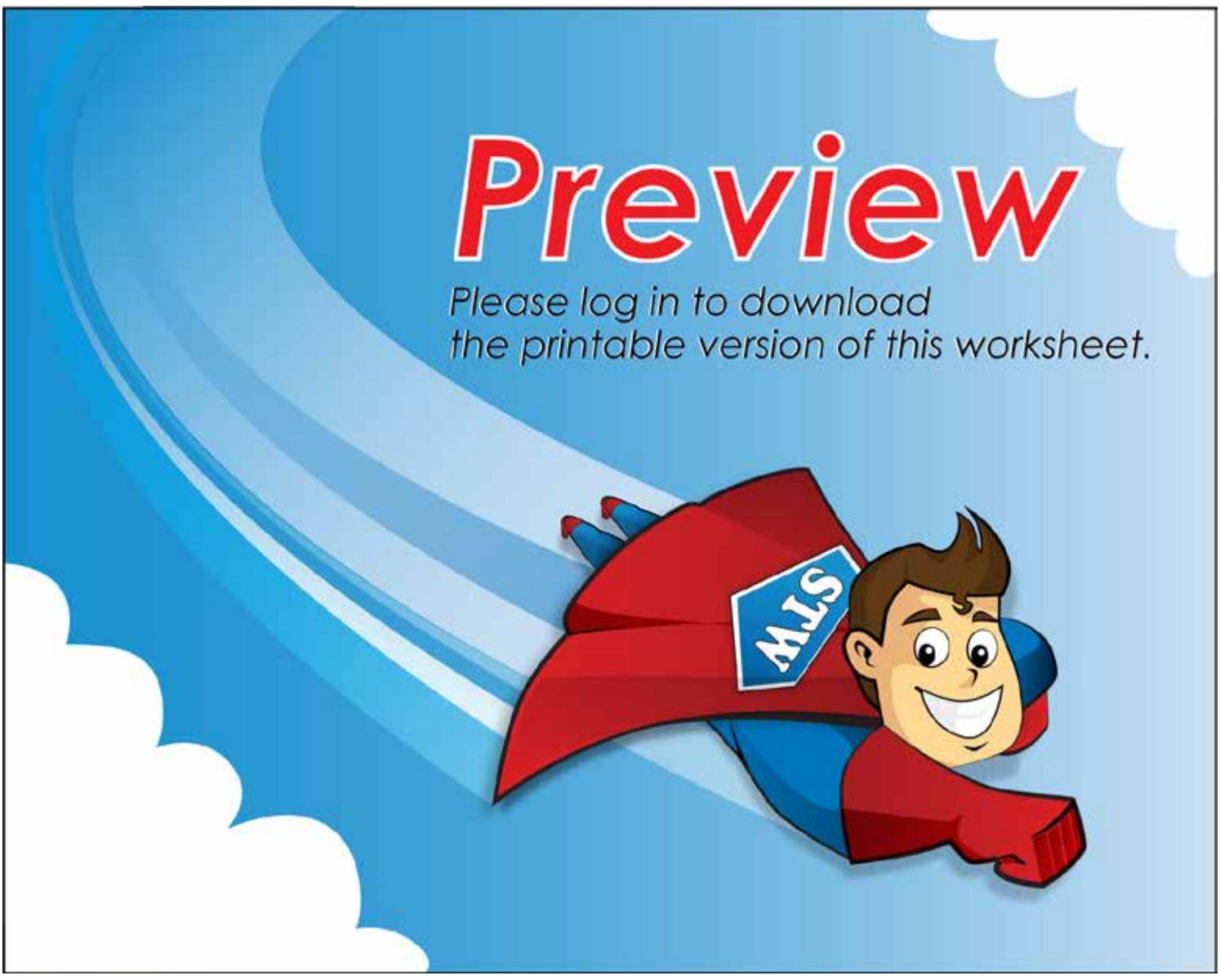

200385