Name: _____

Daily Math Practice

E

081

Math Buzz

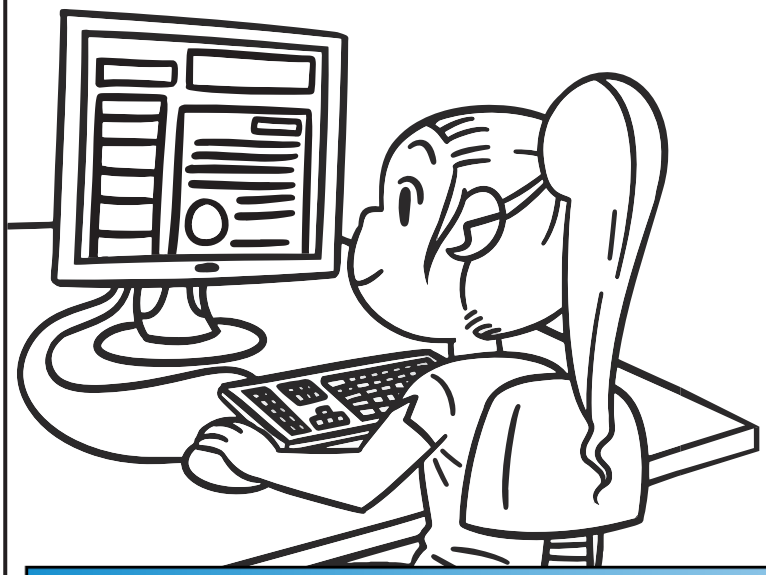

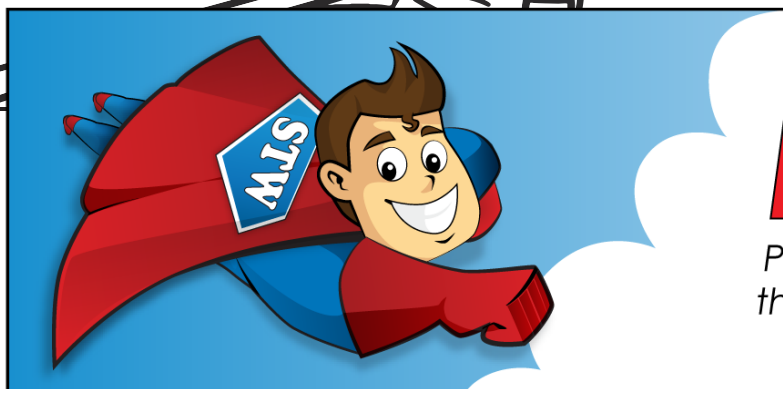

The Brighton Public Library received a grant to purchase eighteen new computers. If each computer cost $1,299, what was the total amount spent?

Show your work.

Preview

Please log in to download the printable version of this worksheet.

The greatest common factor (GCF) is _____.

Which expanded form represents the number shown.

48.93

a. $(8 \times 10) + (4 \times 1) + (9 \times \frac{1}{10}) + (3 \times \frac{1}{100})$

b. $(4 \times 10) + (8 \times 1) + (9 \times \frac{1}{10}) + (3 \times \frac{1}{100})$

c. $(4 \times 10) + (8 \times 1) + (3 \times \frac{1}{10}) + (9 \times \frac{1}{100})$

d. $(8 \times 10) + (4 \times 1) + (3 \times \frac{1}{10}) + (9 \times \frac{1}{100})$

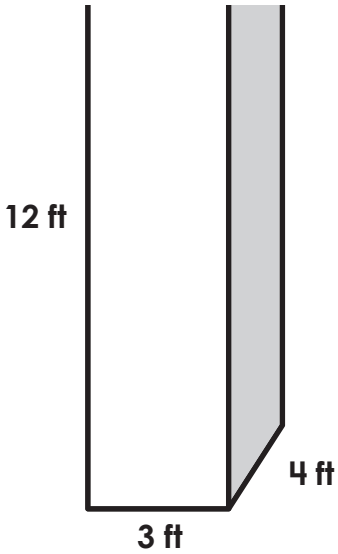

Volume = _____ cubic ft

Name: _____

Daily Math Practice

E

082

Math Buzz

Find the rule.

Input	511	237	645	189	403
Output	503	229	637	181	395

Rule: _____

Use the rule to find the output if the input is 392.

_____

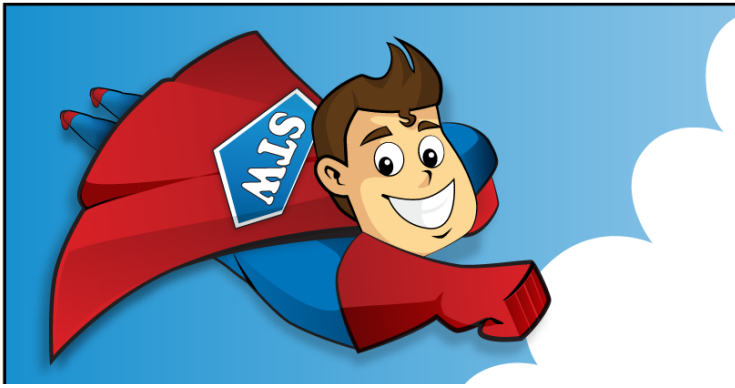

Divide.

Preview

Please log in to download the printable version of this worksheet.

_____ = 290,000 ÷ 10^4

Add.

_____ = 71.3 + 25.9

$$\begin{array}{r} 53.8 \\ +\ \ 4.6 \\ \hline \end{array}$$

Find the sum of 3.5 and 8.2.

_____

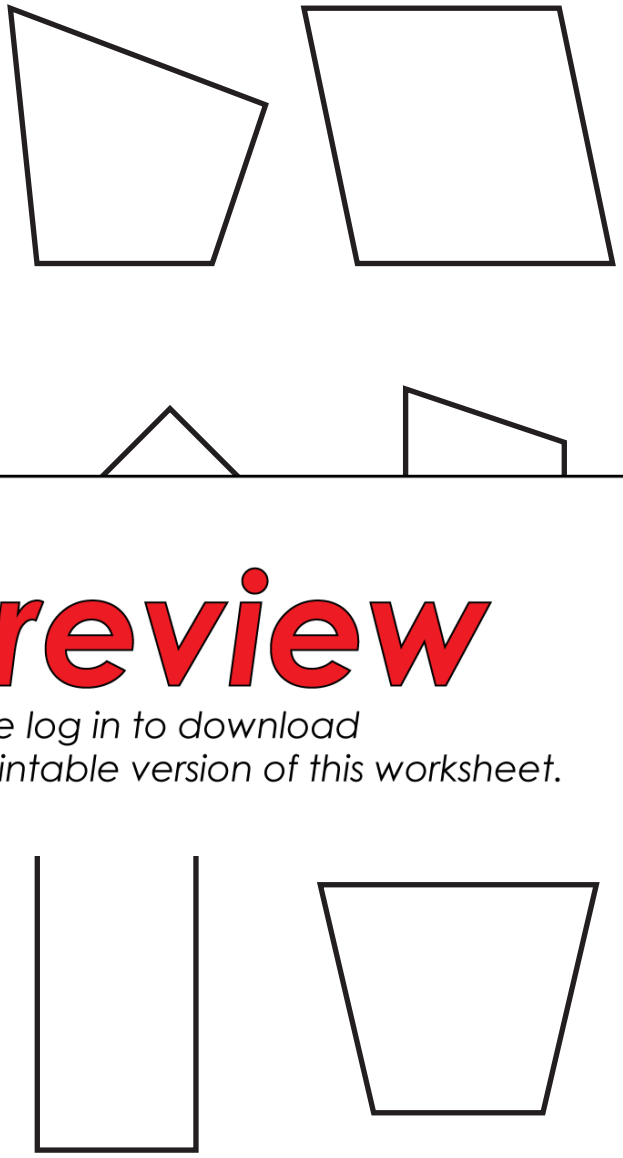

Color the rectangles.

Which statement is true?

All parallelograms are rectangles.

All rectangles are parallelograms.

Name: _____

Daily Math Practice

E

083

Math Buzz

Freeport Central School District ordered student ID holders with lanyards. The lanyards are sold in packages of eight. If there are 5,629 students enrolled in the district, how many packages of lanyards had to be ordered for each student to receive a lanyard?

Show your work.

What number is equivalent to the expanded form shown?

$$(7 \times 10) + (6 \times 1) + (2 \times \frac{1}{10}) + (5 \times \frac{1}{100})$$

a. 67.25 **b.** 76.52 **c.** 67.52 **d.** 76.25

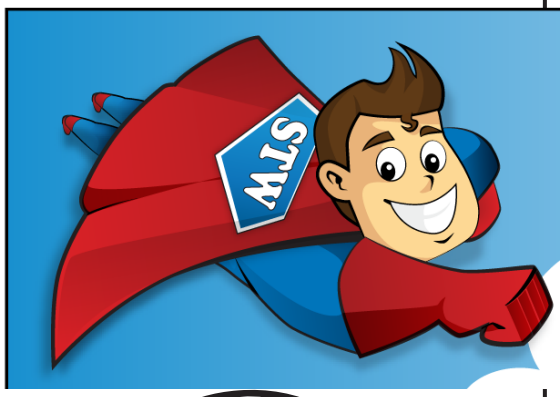

Evaluate each expression. Then compare using **>**, **<**, or **=**.

$$\frac{2}{6} + (3 \times \frac{4}{6}) \quad \bigcirc \quad (\frac{5}{6} - \frac{1}{6}) \times 4$$

Preview

Please log in to download the printable version of this worksheet.

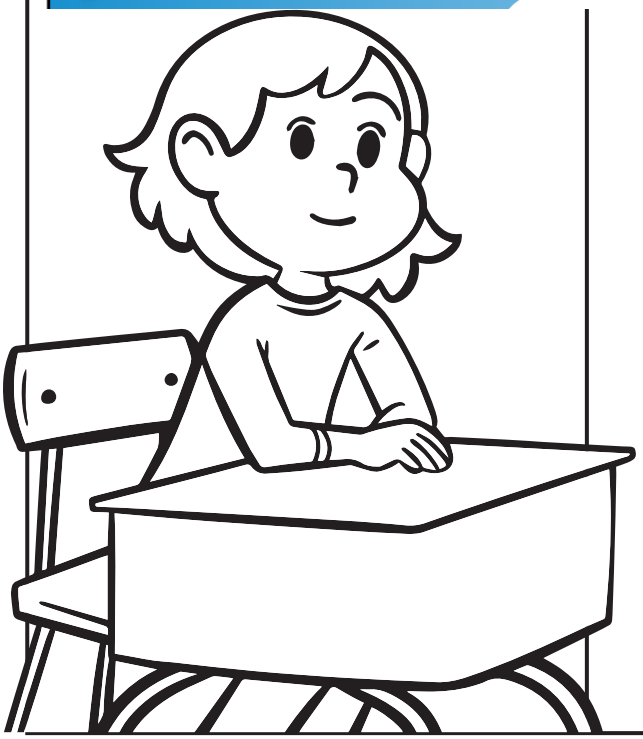

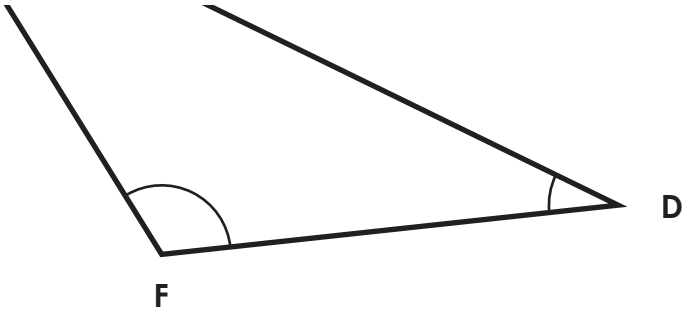

acute	**equilateral**
right	**isosceles**
obtuse	**scalene**

Name: _____

Daily Math Practice

E

084

Math Buzz

Find the rule.

Input	Output
15	105
12	84
20	140
14	98
18	126

Multiply. Simplify if possible.

$\frac{1}{2} \times \frac{7}{10} = \frac{1 \times 7}{2 \times 10} =$ _____

$\frac{5}{8} \times \frac{3}{5} = \frac{5 \times 3}{8 \times 5} =$ _____

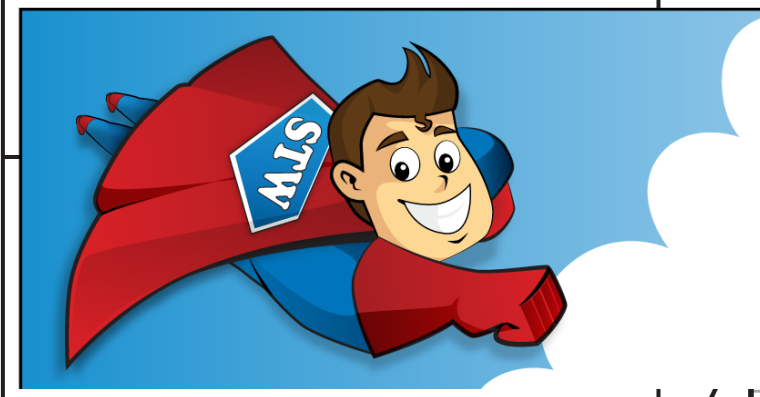

Write the point that is located at each ordered pair.

Preview

Please log in to download the printable version of this worksheet.

$$\begin{array}{r} 65.1 \\ -\ \ 9.8 \\ \hline \end{array}$$

Find the difference between 46.3 and 13.5.

_____

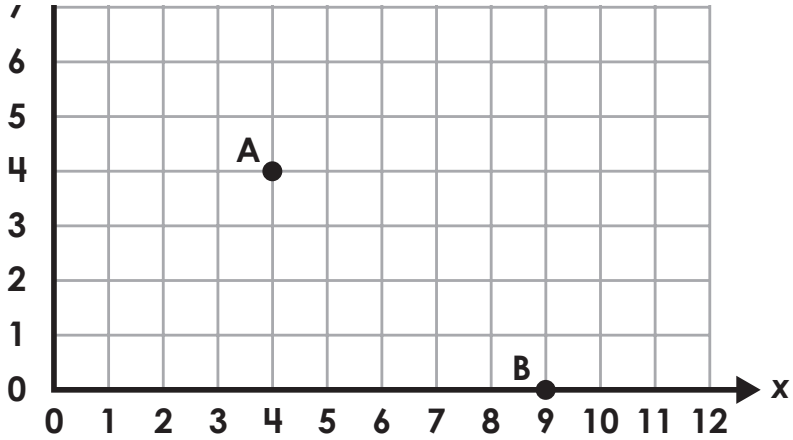

(4, 4) _____ (9, 0) _____

(7, 10) _____ (2, 11) _____

Name: _____

Daily Math Practice

E

085

Math Buzz

Evaluate each expression.

$(6 \times 34) \times 10^5 =$ _____

$(10^3 \times 8) \times 26 =$ _____

Which expression represents $\frac{3}{4}$?

a. 3 + 4 **b.** 3 x 4

c. 3 ÷ 4 **d.** 3 – 4

Divide.

4 4 | 9,4 2 3

7 4 | 6,2 1 6

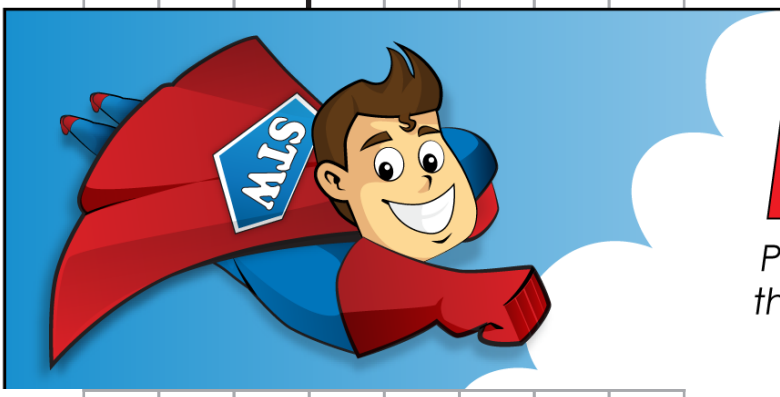

Preview

Please log in to download the printable version of this worksheet.

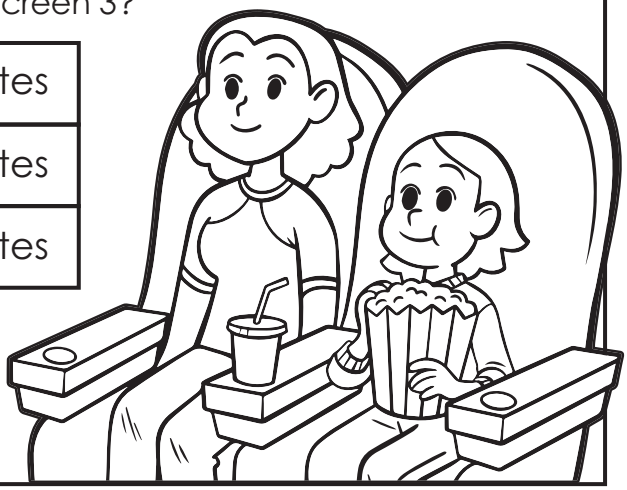

The movie theater is showing double features this weekend.
The table below shows the length of each movie being shown.
How many total minutes is the double feature playing on Screen 3?

Screen 1	2 hours 23 minutes	1 hour 33 minutes
Screen 2	1 hour 28 minutes	1 hour 30 minutes
Screen 3	2 hours 14 minutes	1 hour 47 minutes

answer: _____

Math Buzz ANSWERS

Daily Math Practice
E
081 - 085

The Brighton Public Library received a grant to purchase eighteen new computers. If each computer cost $1,299, what was the total amount spent?

Show your work.

1,299 x 18 = 23,382

answer: $23,382

Factors of 16: 1, 2, 4, 8, 16

Factors of 24: 1, 2, 3, 4, 6, 8, 12, 24

List the common factors :

1, 2, 4, 8

The greatest common factor (GCF) is

8.

Which expanded form represents the number shown.

48.93

a. $(8 \times 10) + (4 \times 1) + (9 \times \frac{1}{10}) + (3 \times \frac{1}{100})$

b. $(4 \times 10) + (8 \times 1) + (9 \times \frac{1}{10}) + (3 \times \frac{1}{100})$

c. $(4 \times 10) + (8 \times 1) + (3 \times \frac{1}{10}) + (9 \times \frac{1}{100})$

d. $(8 \times 10) + (4 \times 1) + (3 \times \frac{1}{10}) + (9 \times \frac{1}{100})$

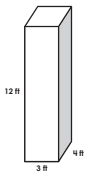

Find the volume of the rectangular prism.

12 x 3 x 4 = 144

Volume = 144 cubic ft

Find the rule.

Input	511	237	645	189	403
Output	503	229	637	181	395

Rule: Subtract 8

Use the rule to find the output if the input is 392.

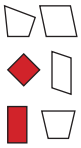

Color the rectangles.

Which statement is true?

All parallelograms are rectangles

Divide.

51,000,000 ÷ 10^6 = 51

750 = 75,000 ÷ 10^2

300,000,000 ÷ 10^8 = 3

Add.

97.2 = 71.3 + 25.9

$$\begin{array}{r} {}^{1} \\ 53.8 \\ +\ \ 4.6 \\ \hline 58.4 \end{array}$$

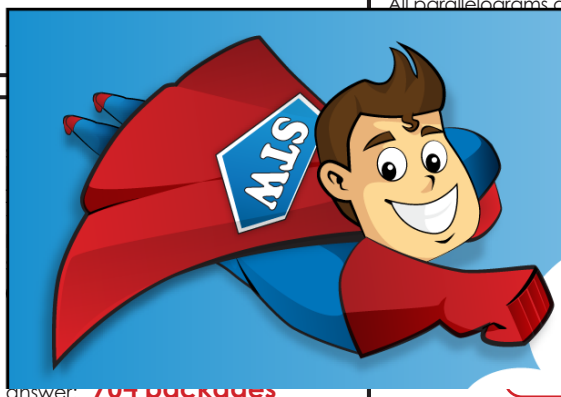

Find the sum of 3.5 and 8.2.

Preview

Please log in to download the printable version of this worksheet.

answer: 704 packages

obtuse scalene

Find the rule.

Input	Output
15	105
12	84
20	140
14	98
18	126

Rule: Multiply by 7

Multiply. Simplify if possible.

$\frac{1}{2} \times \frac{7}{10} = \frac{1 \times 7}{2 \times 10} = \frac{7}{20}$

$\frac{5}{8} \times \frac{3}{5} = \frac{5 \times 3}{8 \times 5} = \frac{15}{40} = \frac{3}{8}$

Subtract.

4.5 = 7.4 − 2.9

$$\begin{array}{r} {}^{5}{}^{14}{}^{11} \\ \cancel{6}\cancel{5}.\cancel{1} \\ -\ \ 9.8 \\ \hline 55.3 \end{array}$$

Find the difference between 46.3 and 13.5.

32.8

Write the point that is located at each ordered pair.

(4, 4) A

(7, 10) C

(9, 0) B

(2, 11) D

Evaluate each expression.

(6 x 34) x 10^5 = 20,400,000

(10^3 x 8) x 26 = 208,000

Which expression represents $\frac{3}{4}$?

a. 3 + 4

b. 3 x 4

c. 3 ÷ 4

d. 3 − 4

Divide.

			2	1	4	r 7
4	4	9,	4	2	3	
	−	8	8			
			6	2		
		−	4	4		
			1	8	3	
		−	1	7	6	
					7	

			8	4	
7	4	6,	2	1	6
	−	5	9	2	
			2	9	6
		−	2	9	6
					0

The movie theater is showing double features this weekend. The table below shows the length of each movie being shown. How many total minutes is the double feature playing on Screen 3?

134 + 107 = 241

answer: 241 minutes