Name: _____

Daily Math Practice C 101

Math Buzz

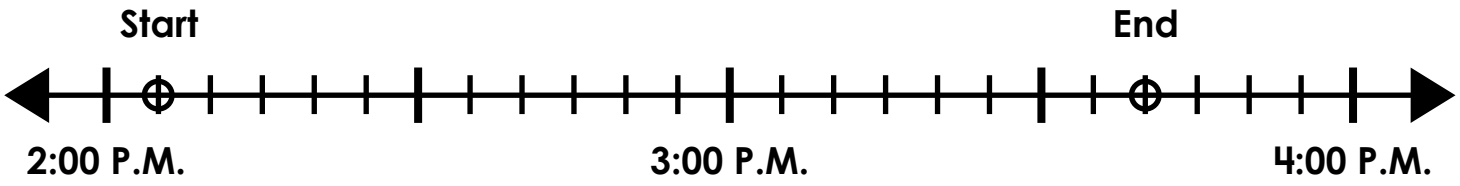

The movie Brayden and his friends went to see started at 2:05 P.M. and ended at 3:40 P.M. Use the number line to find how long the movie was.

Elapsed Time: _____

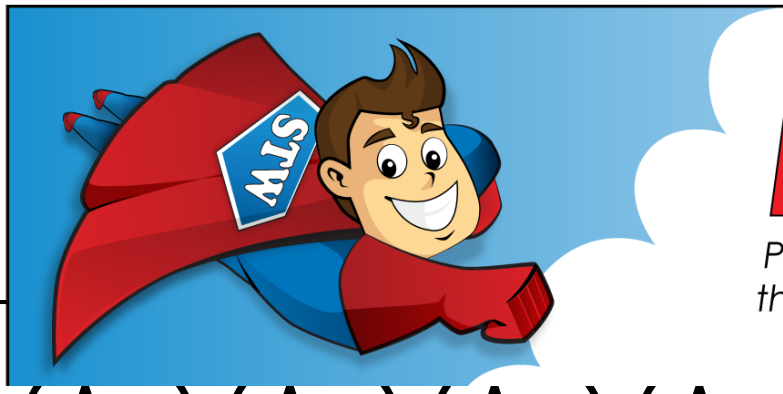

Multiply.

Preview

Please log in to download the printable version of this worksheet.

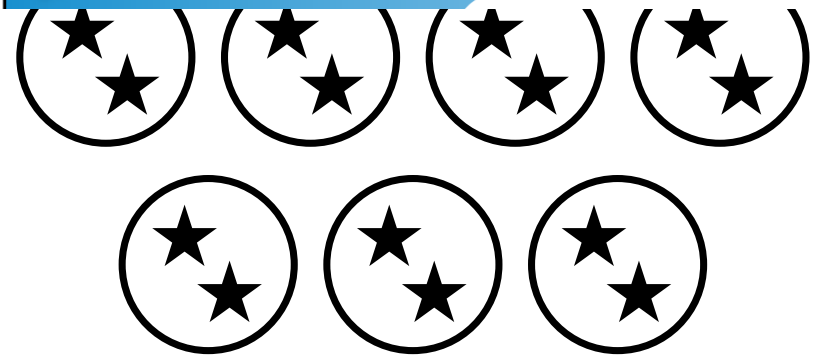

14 stars in 7 equal groups.

_____ stars in each group.

14 ÷ 7 = _____

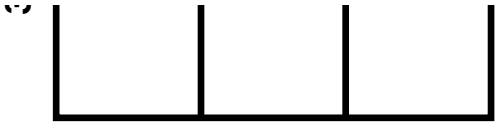

Find the area of the square.

Area: _____ **square units**

Fill in the missing number.

☐ **= 697 + 5,324**

4,716 – ☐ **= 3,891**

Name: _____

Daily Math Practice

C

102

Math Buzz

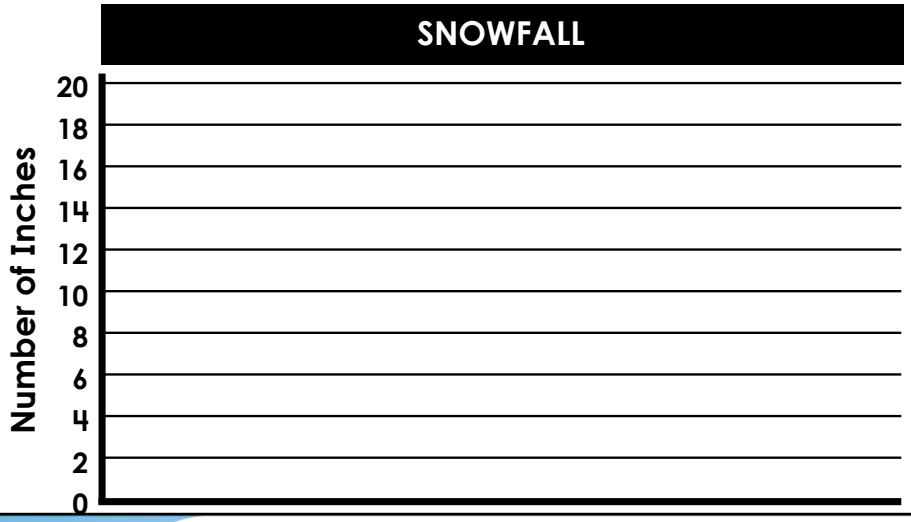

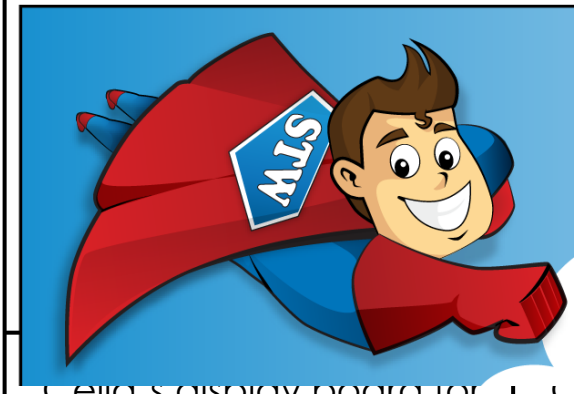

Use the data to complete the bar graph and answer the following questions.

Month	Snowfall (inches)
November	13
December	16
January	11
February	10
March	9

Preview

Please log in to download the printable version of this worksheet.

Celia's display board for her Science Fair project has a length of 2 feet and a width of 3 feet. What is the perimeter of Celia's display board?

Perimeter = _____ **feet**

Circle the numbers that do **not** round to 70.

62 **78** **65**

72 **75** **68**

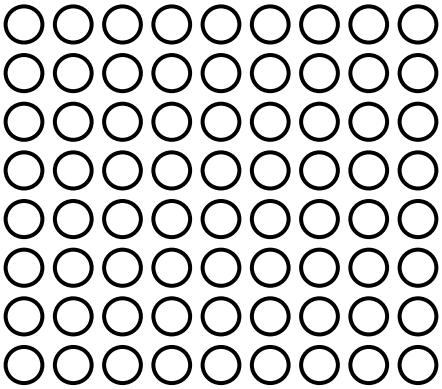

Use the array to write two multiplication sentences.

_____ x _____ = _____

_____ x _____ = _____

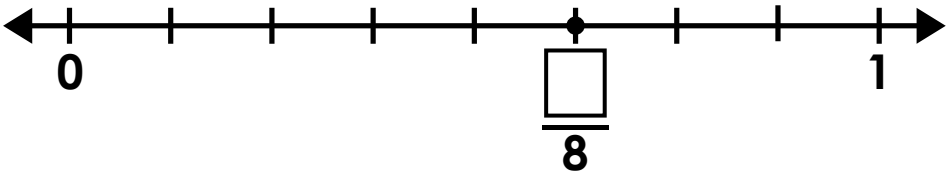

Name the point on the number line.

Name: _____

Daily Math Practice

C

103

Math Buzz

Multiply.

8 x 3 = _____

_____ = 5 x 6

1 x 10 = _____

Nasir played his video game for $\frac{4}{6}$ of an hour after he finished his homework. What point on the number line shows how long Nasir played his game for?

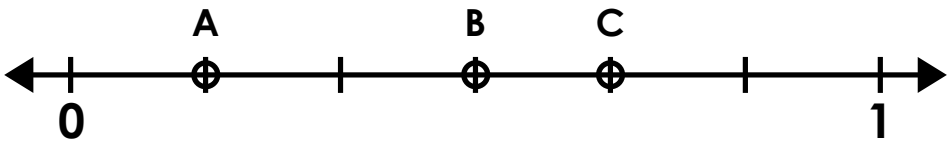

answer: _____

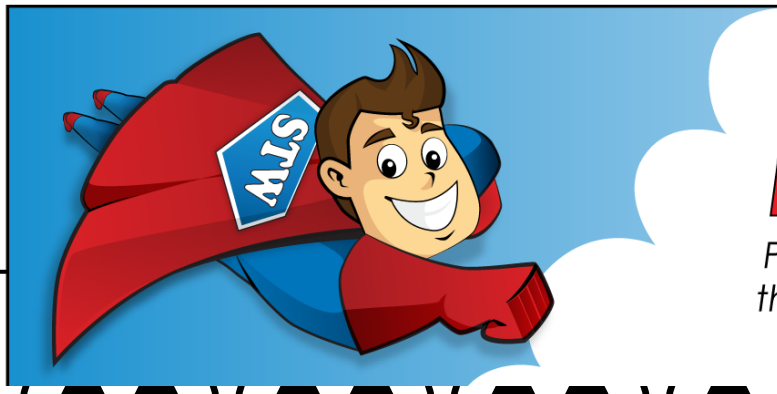

Preview

Please log in to download the printable version of this worksheet.

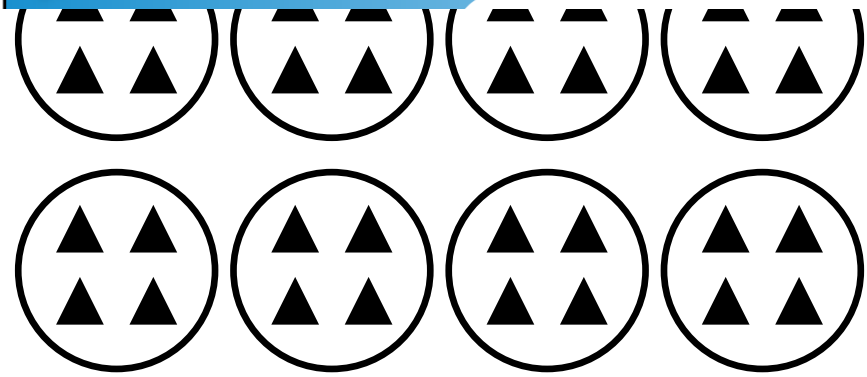

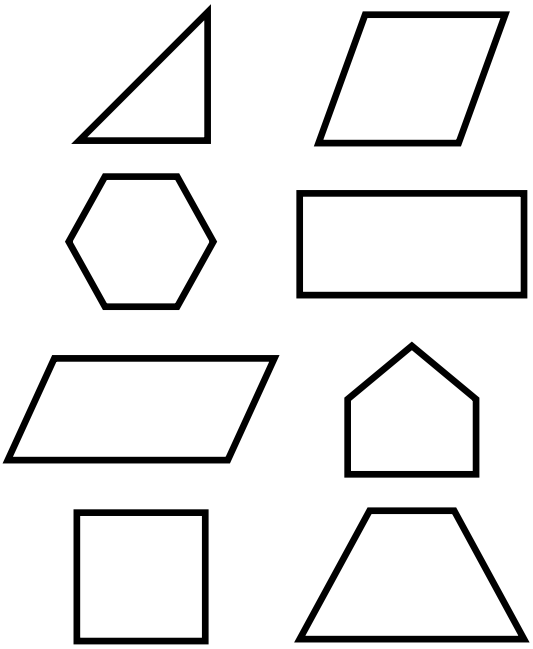

32 triangles in 8 equal groups.

_____ triangles in each group.

32 ÷ 8 = _____

Name: _____

Daily Math Practice C 104

Math Buzz

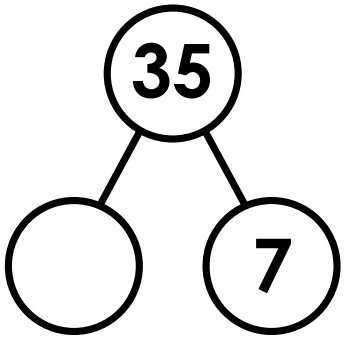

Fill in the missing factors.

_____ x 7 = 35

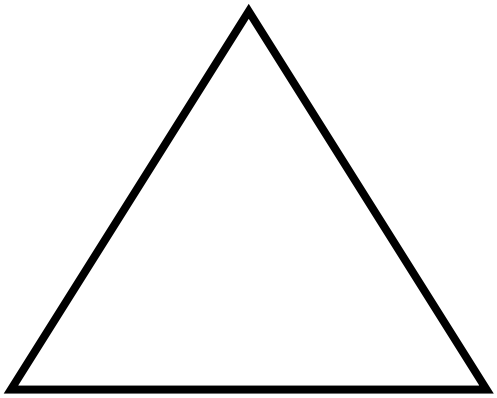

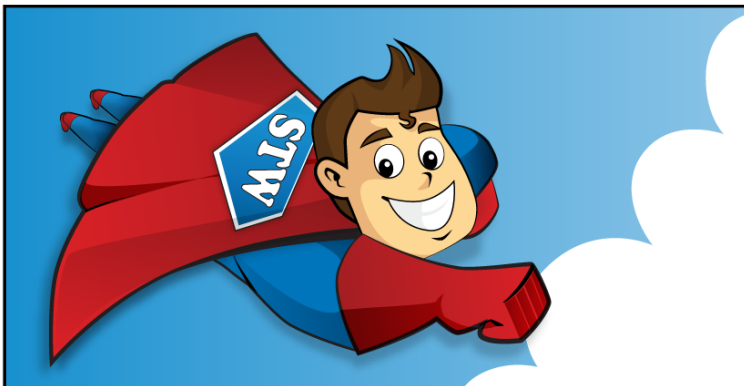

Draw a line to divide the triangle into 2 equal, smaller triangles.

Preview

Please log in to download the printable version of this worksheet.

9 x _____ = 90

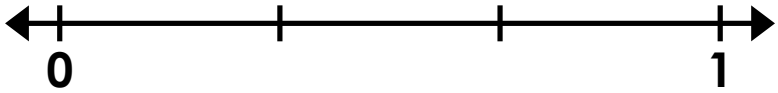

Label $\frac{2}{3}$ on the number line.

1	2
2	4
3	6
4	

answer: _____

Solve each side. Compare using the words "is greater than", "is less than", or "is equal to."

194 + 255 _____ 817 – 368

Name: _____

Daily Math Practice

C

105

Math Buzz

Multiply.

9 x 1 = _____

_____ = 2 x 7

10 x 8 = _____

Silas had 30 multiplication problems and 15 division problems for homework. If he finished 21 of the problems at school, how many problems did Silas have to finish at home?

(a.) **30 + 15 + 21**

(b.) **30 − 15 − 21**

(c.) **30 + 15 − 21**

(d.) **30 − 15 + 21**

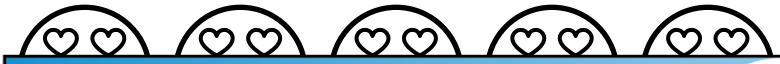

_____ hearts in each group.

45 ÷ 9 = _____

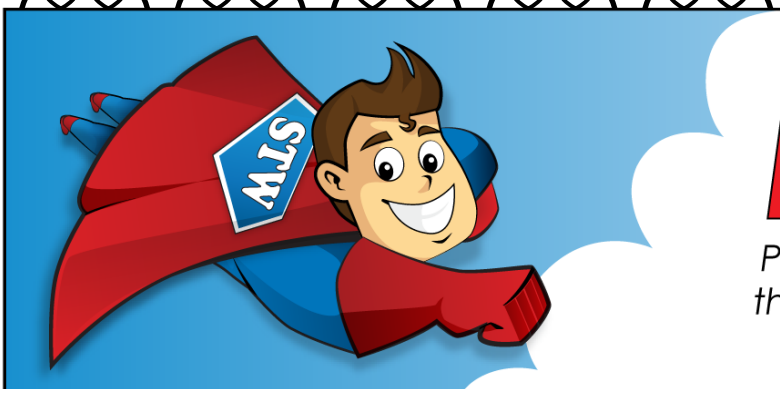

Color the shapes that have two pairs of parallel lines.

Preview

Please log in to download the printable version of this worksheet.

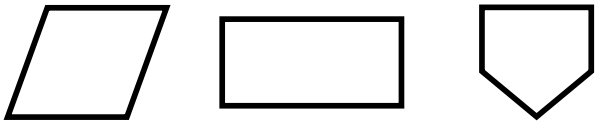

Round to the **nearest thousand** using the number line.

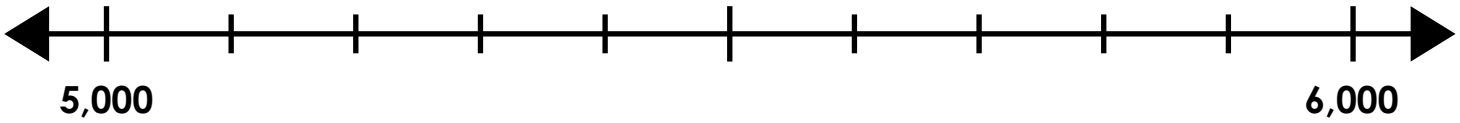

Label **5,400** on the number line.

Which is closer to 5,400? **5,000** or **6,000**

5,400 rounded to the nearest thousand is _____.

Math Buzz ANSWERS

Daily Math Practice C 101 - 105

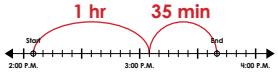

The movie Brayden and his friends went to see started at 2:05 P.M. and ended at 3:40 P.M. Use the number line to find how long the movie was.

Elapsed Time: 1hr. 35 min.

Multiply.

5 x 4 = 20

8 x 2 = 16

70 = 10 x 7

54 = 6 x 9

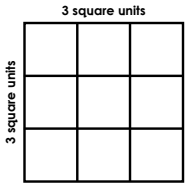

Find the area of the square.

3 x 3 = 9

Area: 9 square units

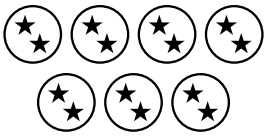

14 stars in 7 equal groups.

2 stars in each group.

14 ÷ 7 = 2

Fill in the missing number.

6,021 = 697 + 5,324

4,716 – 819 = 3,897

4,716 – 3,897 = 819

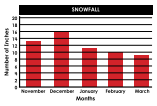

Which month had the greatest snowfall? December

Which month had the least snowfall? March

How much more snow fell in December than March?

Celia's display board for her Science Fair project has a length of 2 feet and a width of 3 feet. What is the perimeter of Celia's display board?

2 + 3 + 2 + 3 = 10

Circle the numbers that do **not** round to 70.

62 78 65

72 75 68

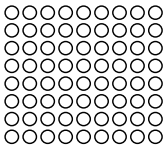

Use the array to write two multiplication sentences.

8 x 9 = 72

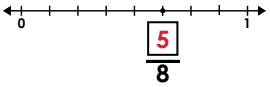

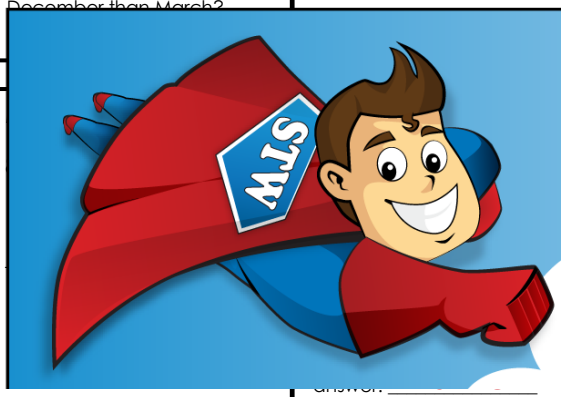

Name the point on the number line.

Preview

Please log in to download the printable version of this worksheet.

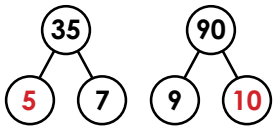

Fill in the missing factors.

5 x 7 = 35 9 x 10 = 90

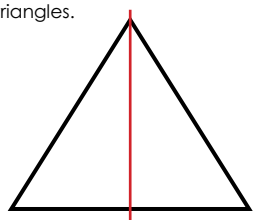

Draw a line to divide the triangle into 2 equal, smaller triangles.

Answers may vary.

Imani got a set of new earrings for her birthday. If the set had 4 pairs of earrings, how many earrings did Imani receive in all?

Number of Pairs	Number of Earrings
1	2
2	4
3	6
4	8

answer: 8

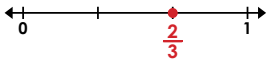

Label $\frac{2}{3}$ on the number line.

Solve each side. Compare using the words "is greater than", "is less than", or "is equal to."

449

194 + 255

is equal to

817 – 368

449

Multiply.

9 x 1 = 9

14 = 2 x 7

10 x 8 = 80

Silas had 30 multiplication problems and 15 division problems for homework. If he finished 21 of the problems at school, how many problems did Silas have to finish at home?

a. 30 + 15 + 21 b. 30 – 15 – 21

c. 30 + 15 – 21 d. 30 – 15 + 21

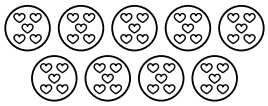

45 hearts in 9 equal groups.

5 hearts in each group.

45 ÷ 9 = 5

Color the shapes that have two pairs of parallel lines.

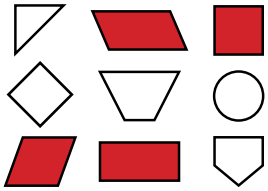

Round to the **nearest thousand** using the number line.

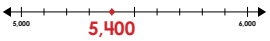

Label **5,400** on the number line.

Which is closer to 5,400?

5,000 or 6,000

5,400 rounded to the nearest thousand is 5,000.