Name: _____

Daily Math Practice

A

066

Math Buzz

Add.

$$\begin{array}{r} 8 \\ +\ 10 \\ \hline \end{array} \qquad \begin{array}{r} 13 \\ +\ \ 4 \\ \hline \end{array}$$

Circle groups of ten.
Write how many tens and ones.

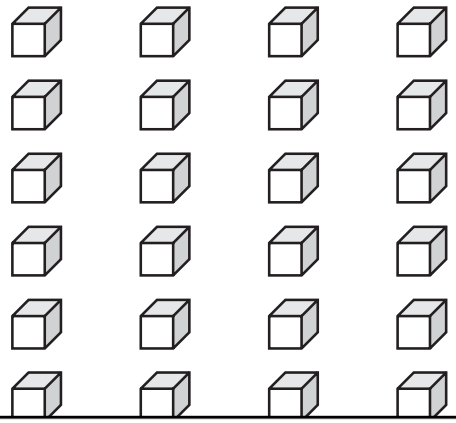

Felix has 12 crayons. Mae has 4 crayons. How many more crayons does Felix

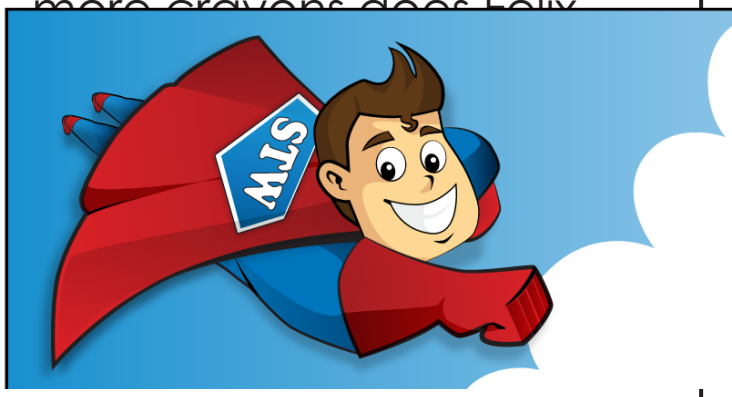

Preview

Please log in to download the printable version of this worksheet.

answer: _____ **crayons**

40 ones = _____ **tens** _____ **ones**

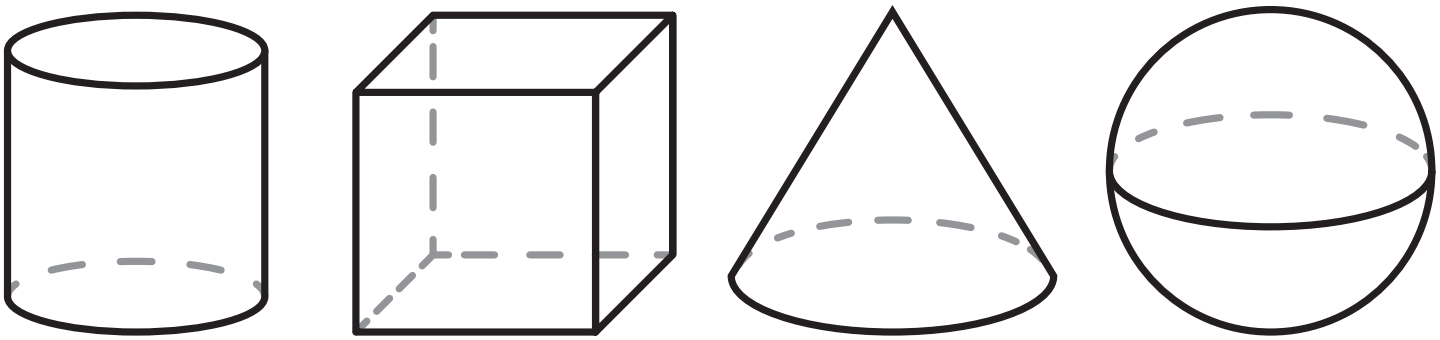

Color the **cone**.

Name: _____

Daily Math Practice

A

067

Math Buzz

Fill in the missing numbers.

1 less	
	73
	45
	91
	23

Compare.

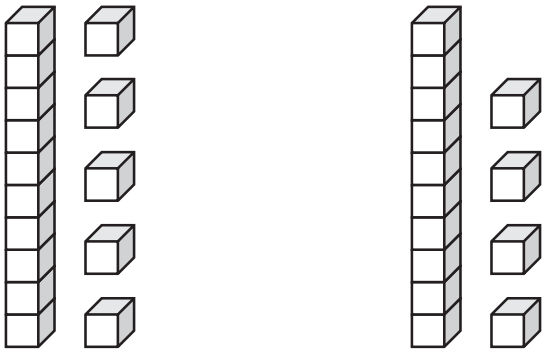

_____ is greater than _____

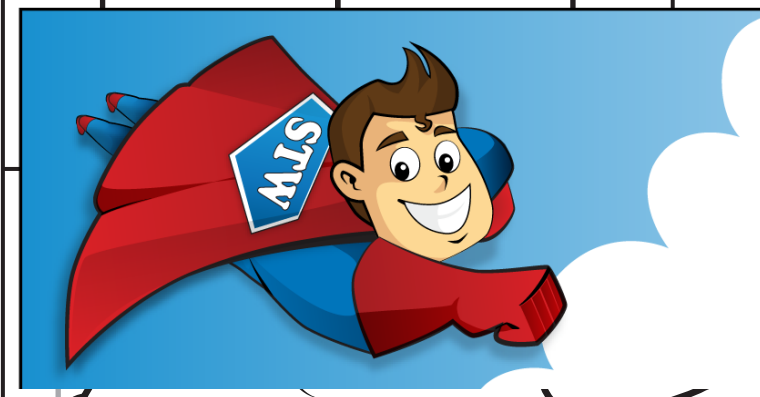

Preview

Please log in to download the printable version of this worksheet.

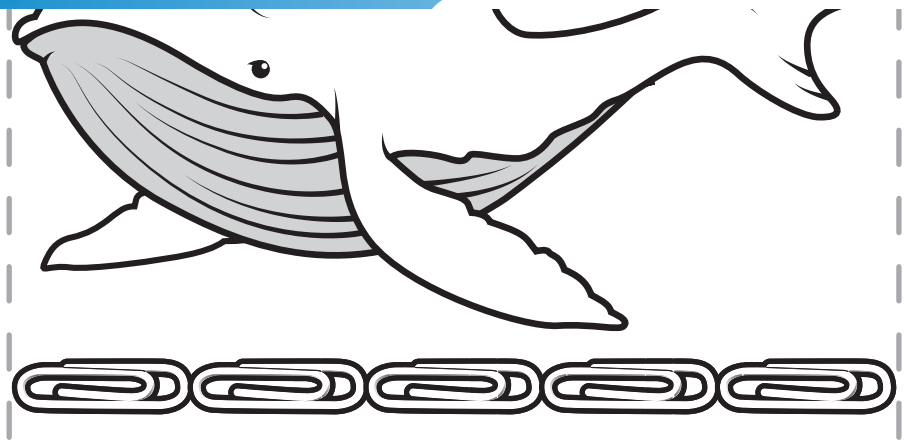

The whale is _____ paperclips long.

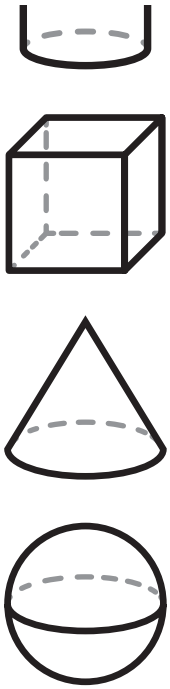

Name: _____

Daily Math Practice

A

068

Math Buzz

Subtract

$$\begin{array}{r} 16 \\ -\ \ 4 \\ \hline \end{array} \qquad \begin{array}{r} 20 \\ -\ \ 5 \\ \hline \end{array}$$

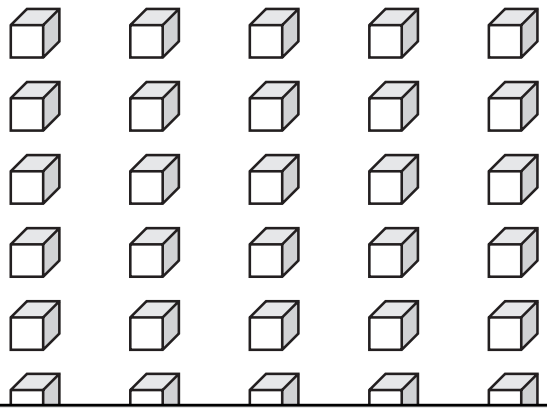

Circle groups of ten.
Write how many tens and ones.

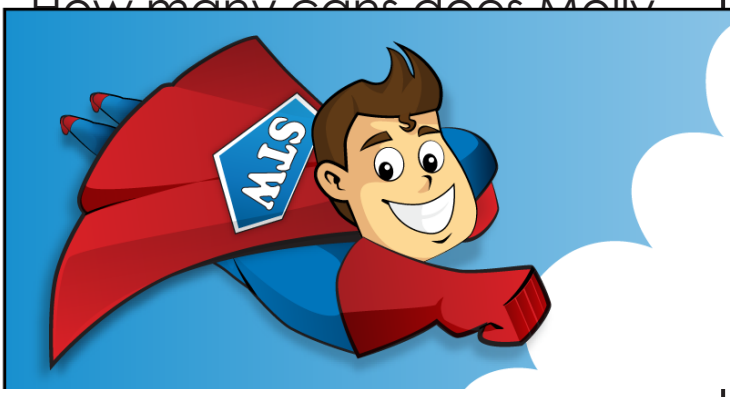

Molly had 15 cans to recycle.
She found 3 more.
How many cans does Molly

Preview

Please log in to download the printable version of this worksheet.

answer: _____ **cans**

50 ones = _____ **tens** _____ **ones**

Color the circle to show whether the two sides are equal or not equal.

16 (=) (≠) **seventeen**

Name: _____

Daily Math Practice

A

069

Math Buzz

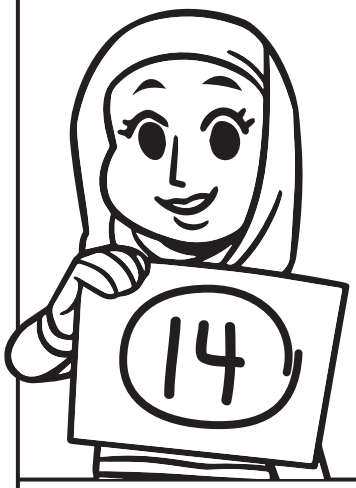

Color the circle to show whether the two sides are equal or not equal.

fourteen = ≠ **14**

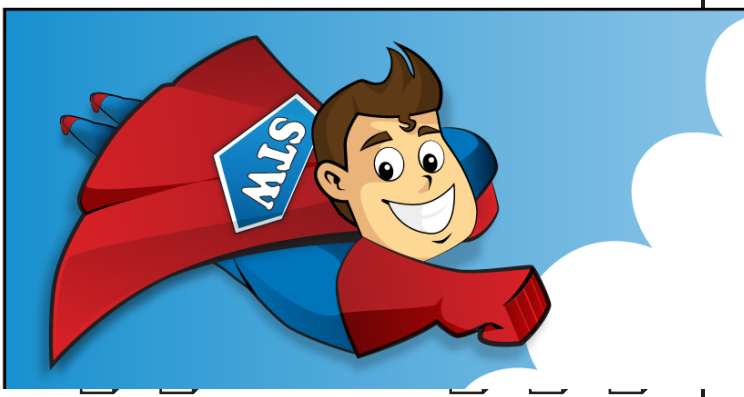

Compare.

Preview

Please log in to download the printable version of this worksheet.

_____ is less than _____

_____ < _____

Match each shape to its

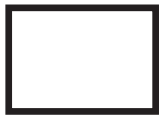

0 corners

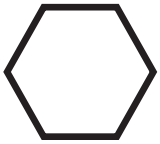

3 corners

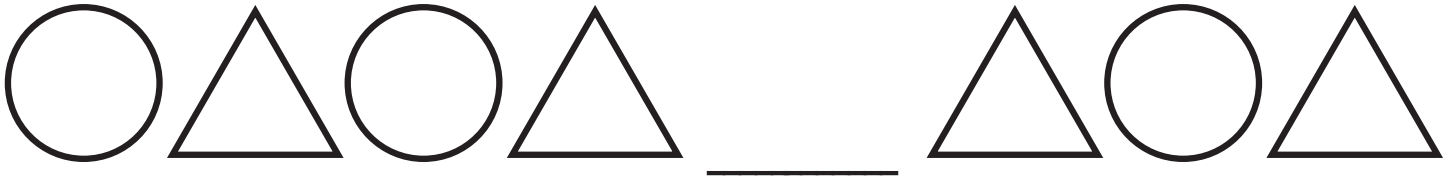

Fill in the missing shape.

Name: _____

Daily Math Practice

A

070

Math Buzz

Start at 9. Count by tens.

9, 19, 29, 39,

_____ , _____ , _____ ,

_____ , _____ , _____ ,

Circle the shape that has equal parts.

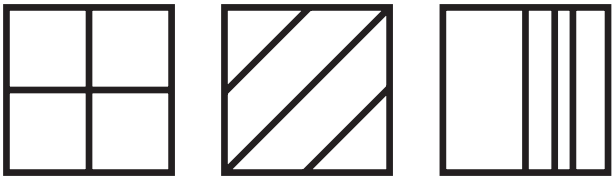

Fill in the total amount of books each kid read.

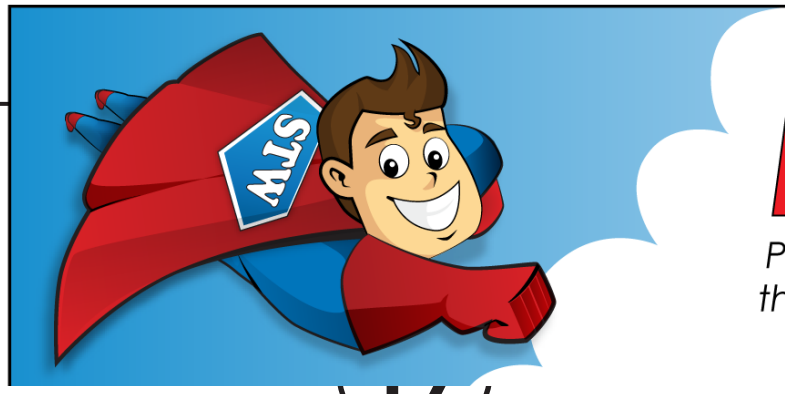

Preview

Please log in to download the printable version of this worksheet.

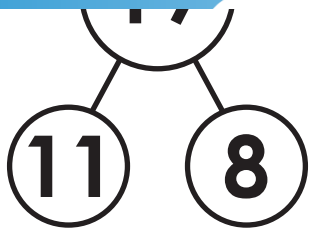

☐ + ☐ = ☐

☐ + ☐ = ☐

Who read the least amount of books?

_____

How many books did Max, Jordan, and Alex read total?

_____

Math Buzz ANSWERS

Daily Math Practice
A
066-070

Add.

8	13
+ 10	+ 4
18	17

Circle groups of ten.

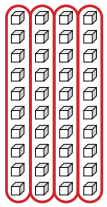

Write how many tens and ones.

40 ones = 4 tens 0 ones

Felix has 12 crayons. Mae has 4 crayons. How many more crayons does Felix have than Mae?

12	?
	4

12 – 4 = 8

answer: 8 crayons

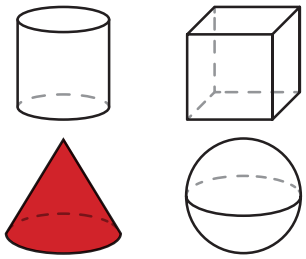

Color the **cone**.

Fill in the missing numbers.

1 less	
72	73
44	45
90	91
22	23

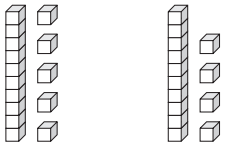

Compare.

15 is greater than 14

How many paperclips long is the whale?

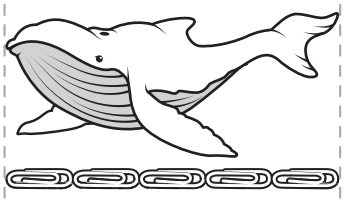

Color the **cylinder**.

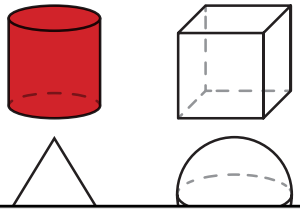

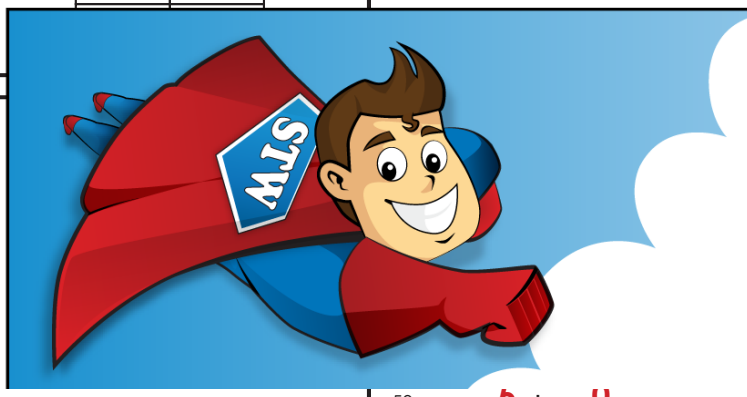

Preview

Please log in to download the printable version of this worksheet.

50 ones = 5 tens 0 ones

answer: 18 cans

Color the circle to show whether the two sides are equal or not equal.

fourteen = ≠ 14

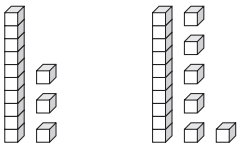

Compare.

13 is less than 16

13 < 16

Match each shape to its number of corners.

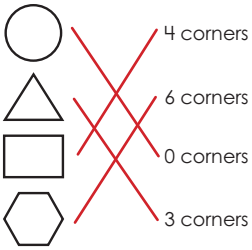

Fill in the missing shape.

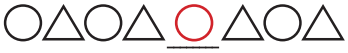

Start at 9. Count by tens.

9, 19, 29, 39, 49, 59, 69,

79, 89, 99, 109, 119

Circle the shape that has equal parts.

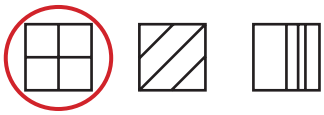

Use the number bond to complete the number sentences.

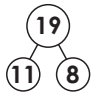

11 + 8 = 19

8 + 11 = 19

Fill in the total amount of books each kid read.

Books We've Read		
Max	𝍸	
Jordan	𝍸 III	
Alex	IIII	

Who read the least amount of books?

Alex

How many books did Max, Jordan, and Alex read total?

17