Name: _____

Daily Math Practice A 126

Math Buzz

Write the fact family for the numbers in the box.

5	11	16

_____ + _____ = _____

_____ + _____ = _____

_____ − _____ = _____

_____ − _____ = _____

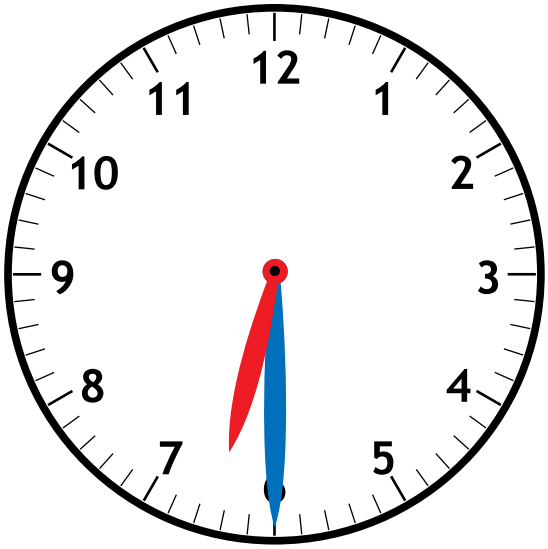

What time is shown on the clock?

6:30 12:30

Subtract.

	Tens	Ones
	6	5
−		3

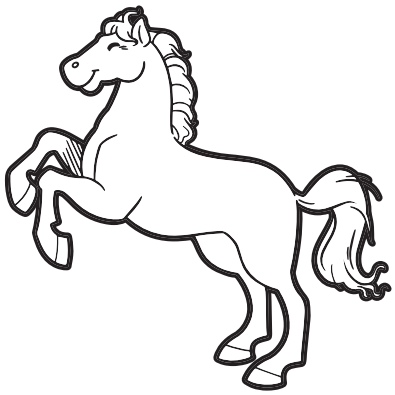

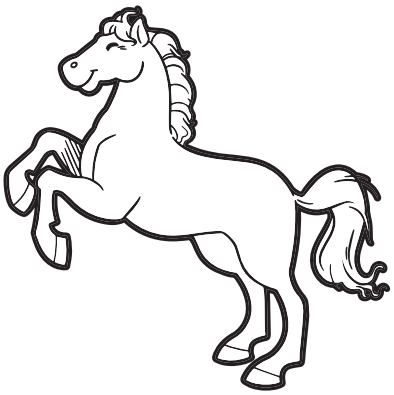

Kali has two horses on her farm.
Each horse has 4 legs.
How many legs are there in all?

answer: _____ **legs**

Name: _____

Daily Math Practice

A

127

Math Buzz

I have 6 faces.
They are all squares.
What shape am I?

sphere **cube** **cone**

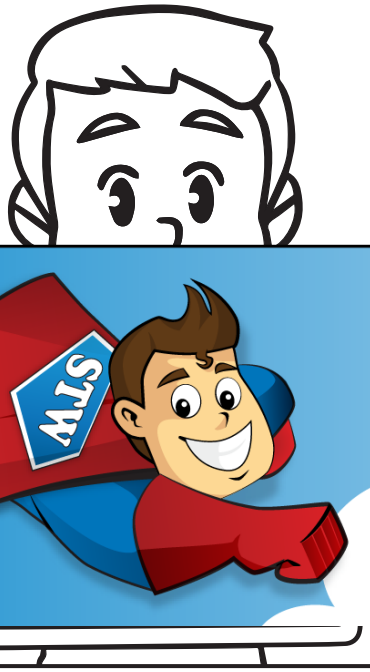

Add.

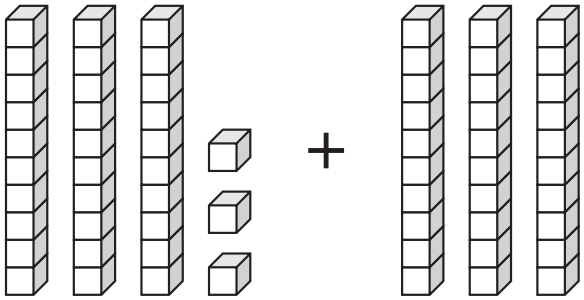

_____ + _____ = _____

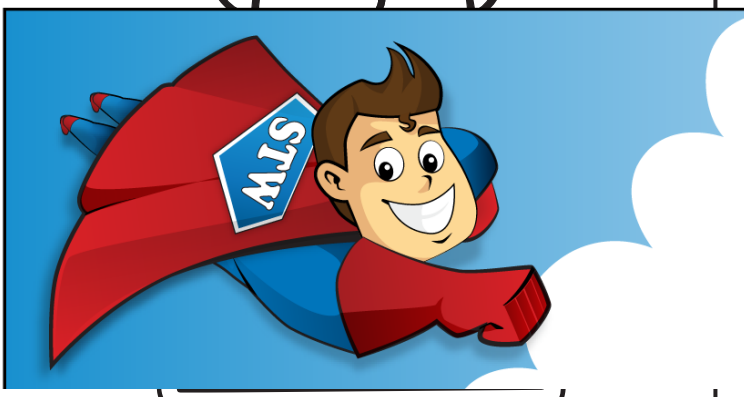

Preview

Please log in to download the printable version of this worksheet.

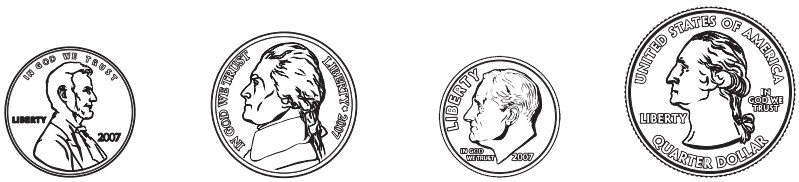

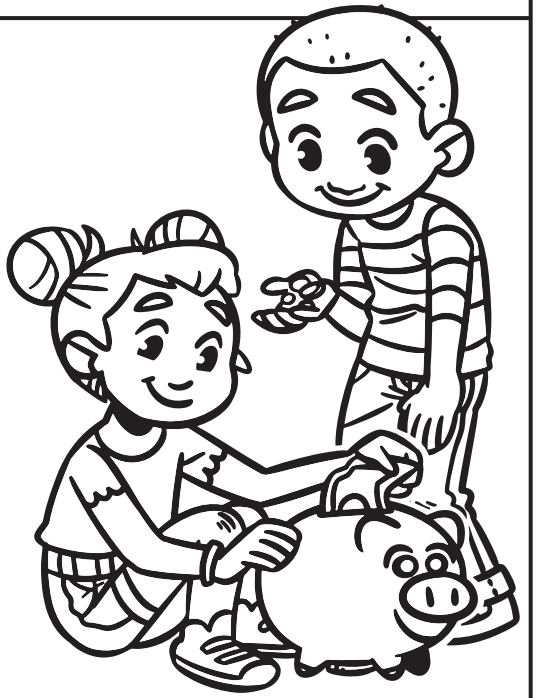

Color the **dime**.

Name: _____

Daily Math Practice

A

128

Math Buzz

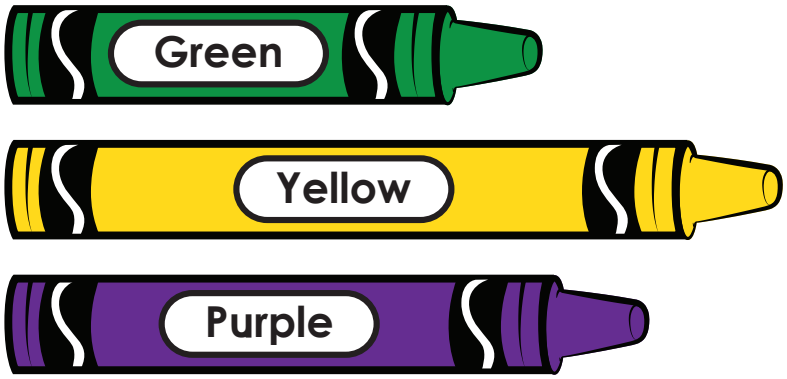

Write **shorter** or **longer** to complete the sentences.

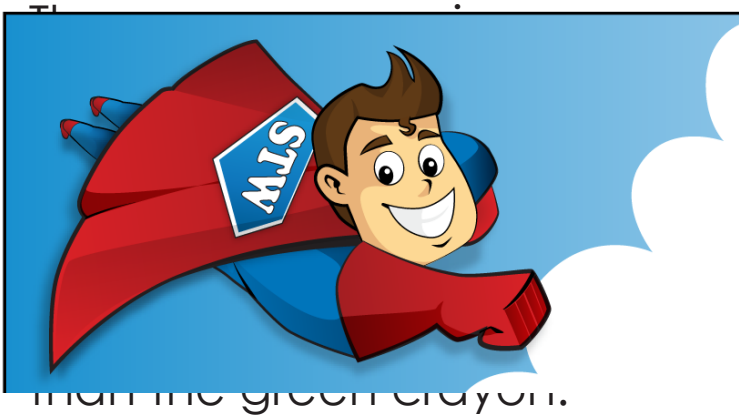

Solve.

$$\begin{array}{r} 9 \\ +\ \square \\ \hline 12 \end{array}$$

Preview

Please log in to download the printable version of this worksheet.

than the green crayon.

Add.

	Tens	Ones
	4	2
+		6

Julian went to the store with his mom. They got 8 apples, 7 oranges, and 9 bananas. How many pieces of fruit did they get in all?

answer: _____ **pieces of fruit**

Name: _____

Daily Math Practice

A

129

Math Buzz

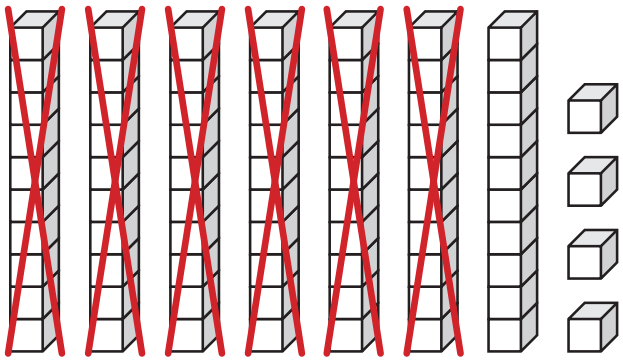

Subtract.

_____ – _____ = _____

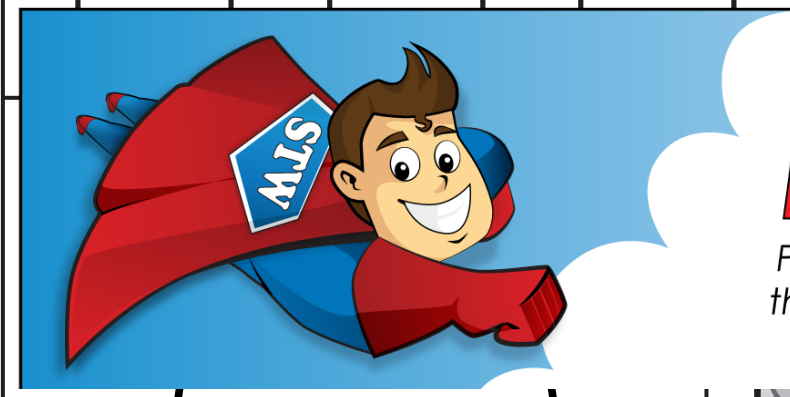

Fill in the missing numbers.

	10 less	
1 less	26	1 more
	10 more	

Preview

Please log in to download the printable version of this worksheet.

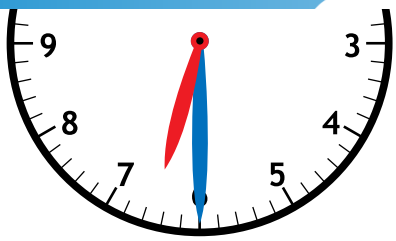

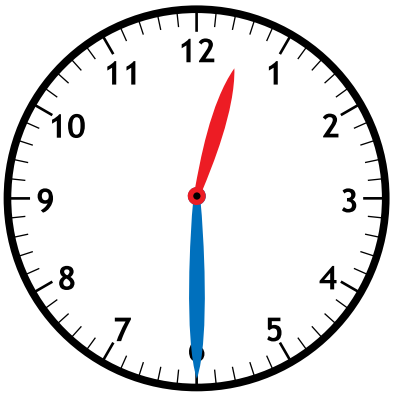

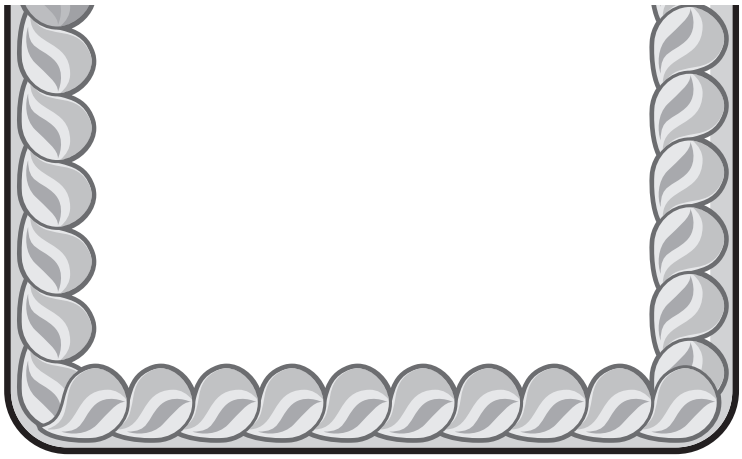

There are _____ equal parts.

Name: _____

Daily Math Practice

A

130

Math Buzz

Subtract.

	Tens	Ones
	5	8
−		4

Add.

$$\begin{array}{r} 5 \\ 7 \\ +10 \\ \hline \end{array}$$

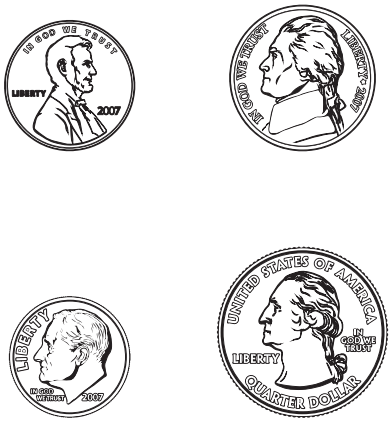

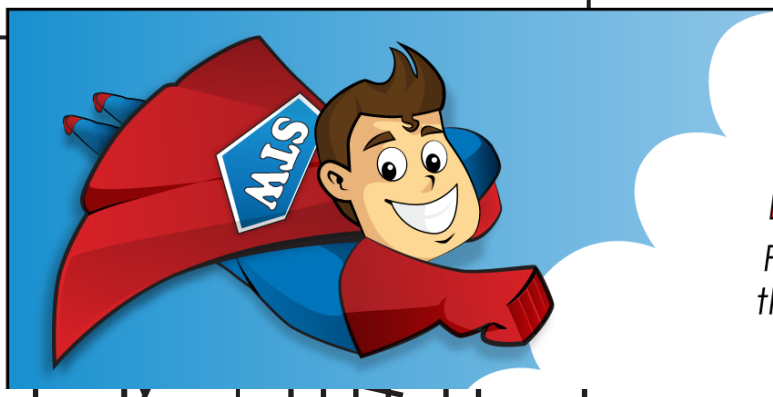

Color the **quarter**.

Preview

Please log in to download the printable version of this worksheet.

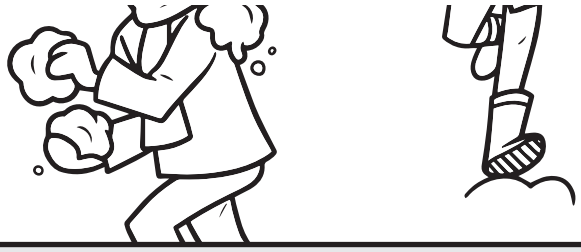

Mila	𝍸 IIII
Kayden	𝍸

Snowballs	
Ty	
Mila	
Kayden	

Each ○ = 1 snowball

Math Buzz ANSWERS

Daily Math Practice
A
126-130

Write the fact family for the numbers in the box.

5 11 16

5 + 11 = 16
11 + 5 = 16
16 − 11 = 5
16 − 5 = 11

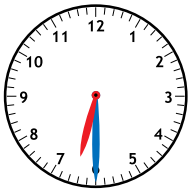

What time is shown on the clock?

6:30 12:30

Subtract.

	Tens	Ones
	6	5
−		3
	6	2

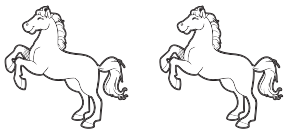

Kali has two horses on her farm.
Each horse has 4 legs.
How many legs are there in all?

4 + 4 = 8

answer: 8 legs

I have 6 faces. They are all squares.
What shape am I?

sphere cube cone

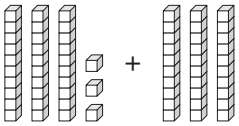

Add.

33 + 30 = 63

Compare using < or >.

68 > 62

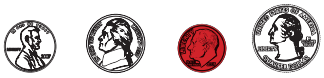

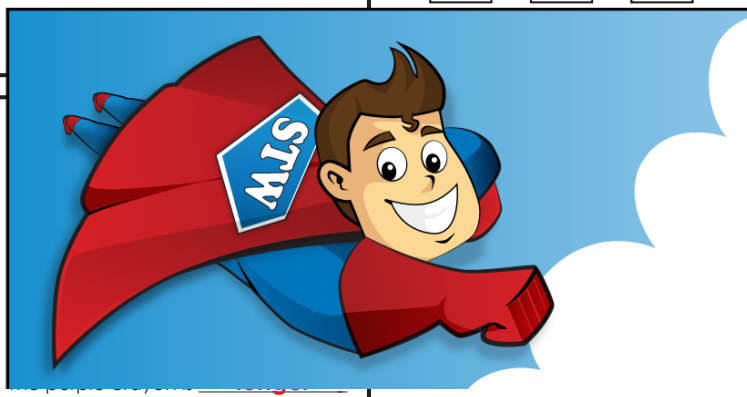

Color the **dime**.

Preview

Please log in to download the printable version of this worksheet.

The purple crayon is longer than the green crayon.

answer: 27 pieces of fruit

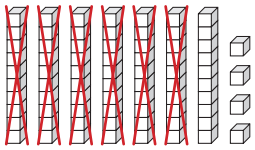

Subtract.

74 − 60 = 14

Fill in the missing numbers.

	10 less 16	
1 less 25	26	1 more 27
	10 more 36	

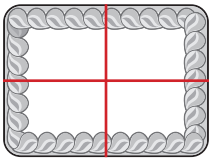

Draw lines to show how the cake can be cut into equal fourths.

There are 4 equal parts.

Answers may vary.

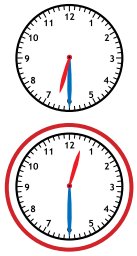

Which clock shows 12:30?

Subtract.

	Tens	Ones
	5	8
−		4
	5	4

Add.

5
7
+10
22

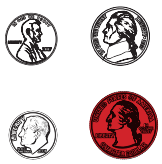

Color the **quarter**.

The tally chart shows how many snowballs Ty, Mila, and Kaden made. Use the tally chart to complete the picture graph.

Snowballs	
Ty	𝍸 II
Mila	𝍸 IIII
Kayden	𝍸

Snowballs	
Ty	○ ○ ○ ○ ○ ○ ○
Mila	○ ○ ○ ○ ○ ○ ○ ○ ○
Kaden	○ ○ ○ ○ ○

Each ○ = 1 snowball