Name:_____

Count by 5s

Count by 5s and fill in the missing numbers in each group of penguins.

a.

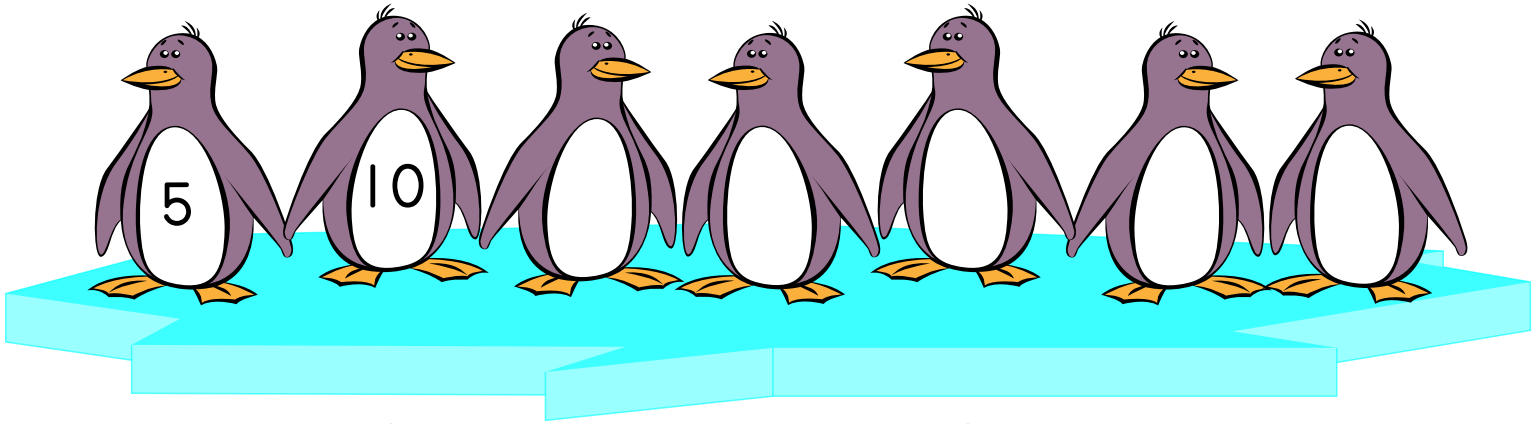

b.

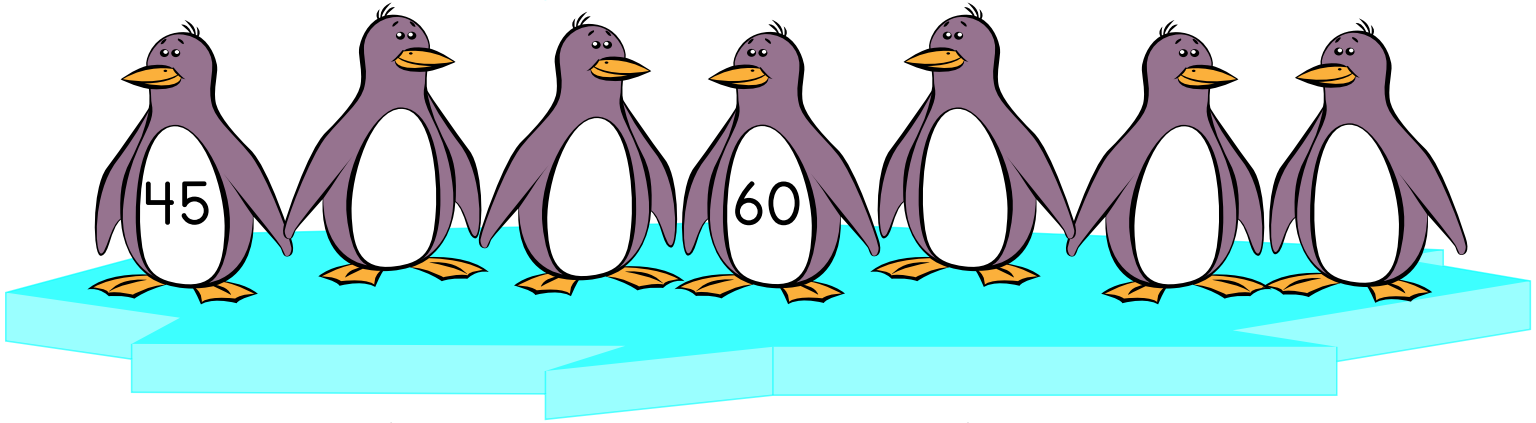

c.

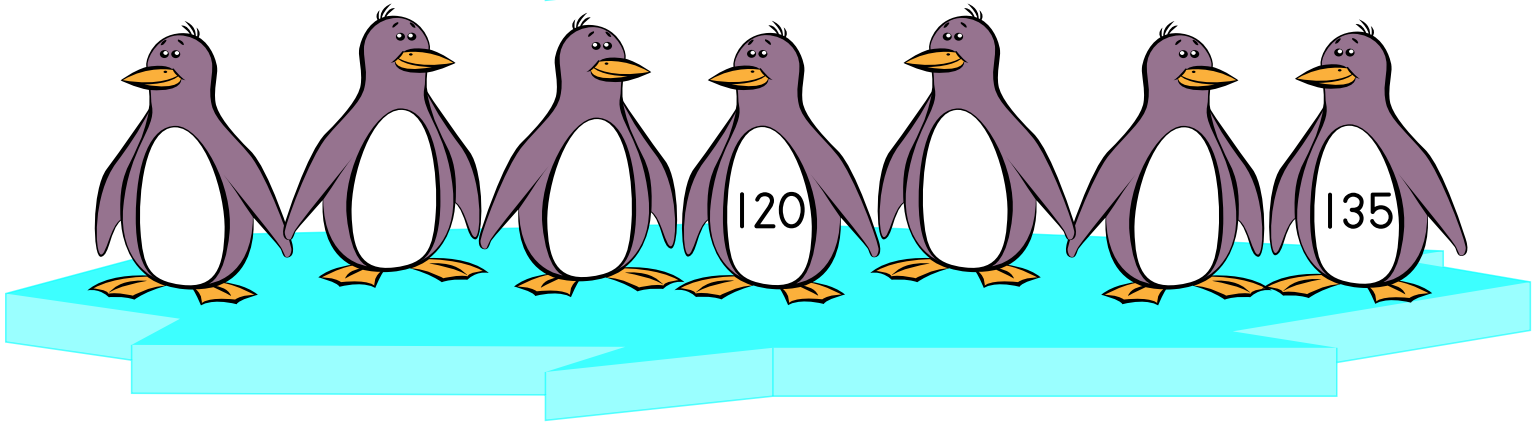

ANSWER KEY

Count by 5s

Count by 5s and fill in the missing numbers in each group of penguins.

a.

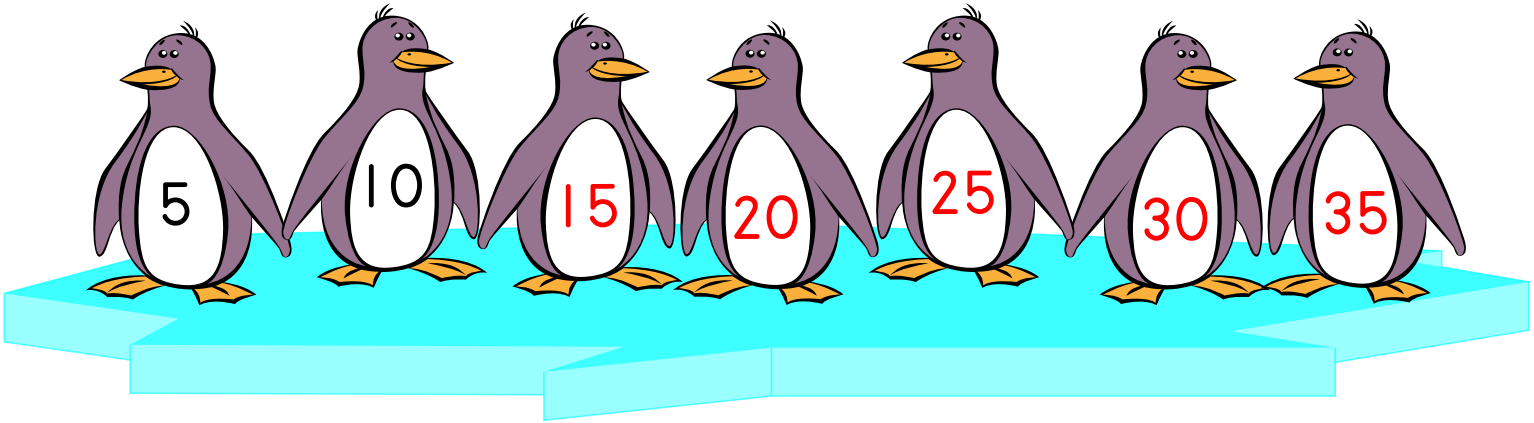

b.

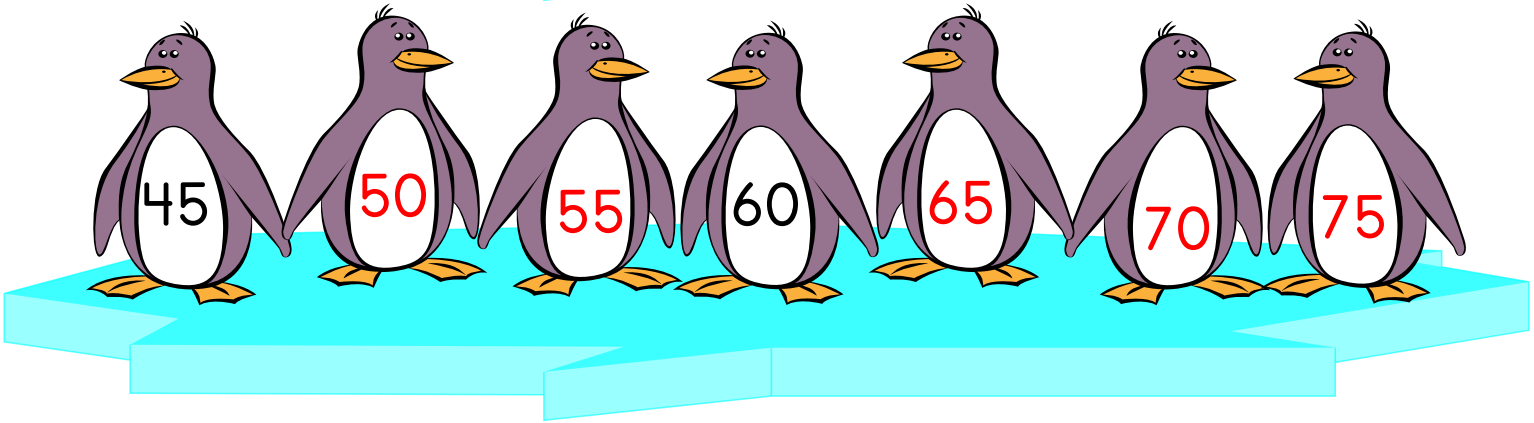

c.

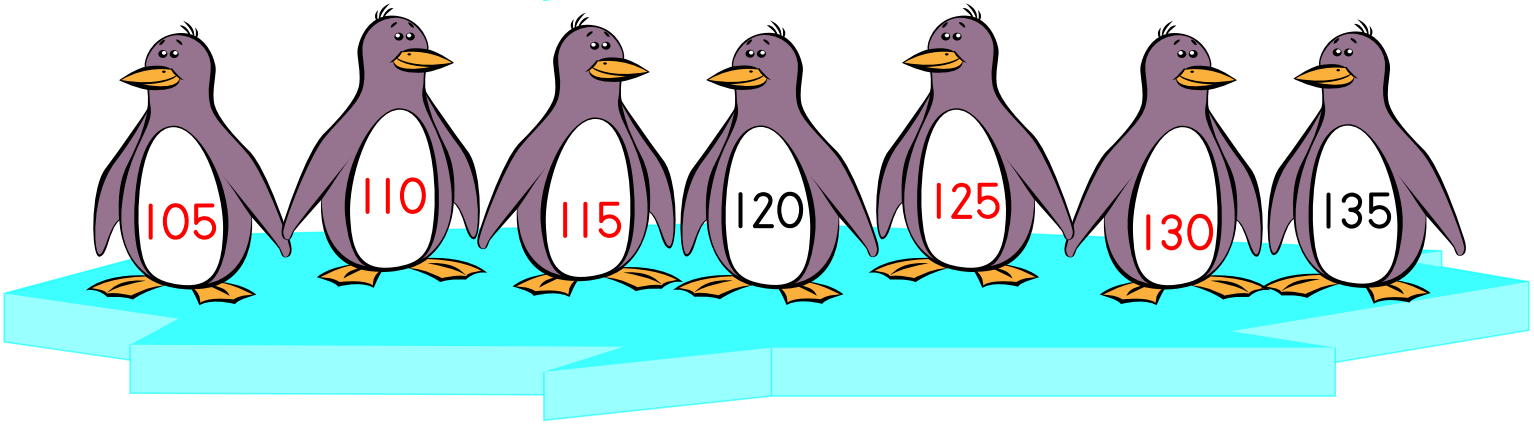