Name: _____

Elapsed Time

Complete the table by writing the time shown on the clocks and filling in the elapsed time.

Start Time	End Time	Elapsed Time
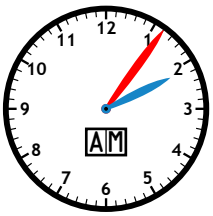 2:06 am	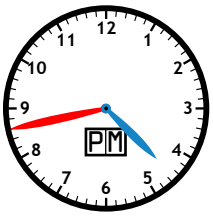 4:43 pm	14 hours and 37 minutes
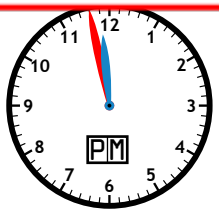 _____	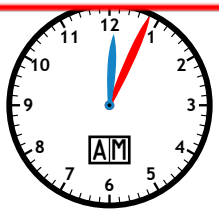 _____	_____
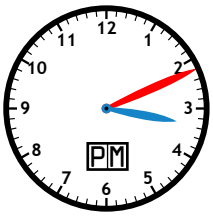 _____	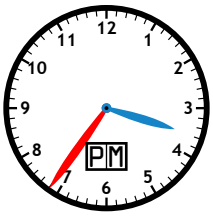 _____	_____

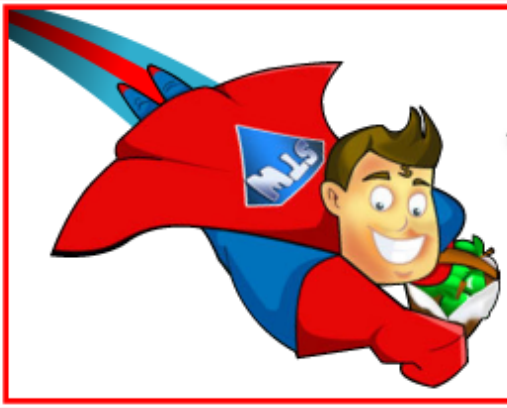

~PREVIEW~

Please log in or register to download the printable version of this worksheet.

ANSWER KEY

Elapsed Time

Complete the table by writing the time shown on the clocks and filling in the elapsed time.

Start Time	End Time	Elapsed Time
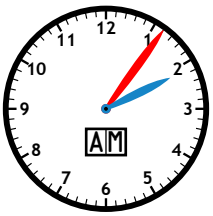	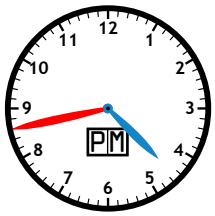	14 hours and 37 minutes

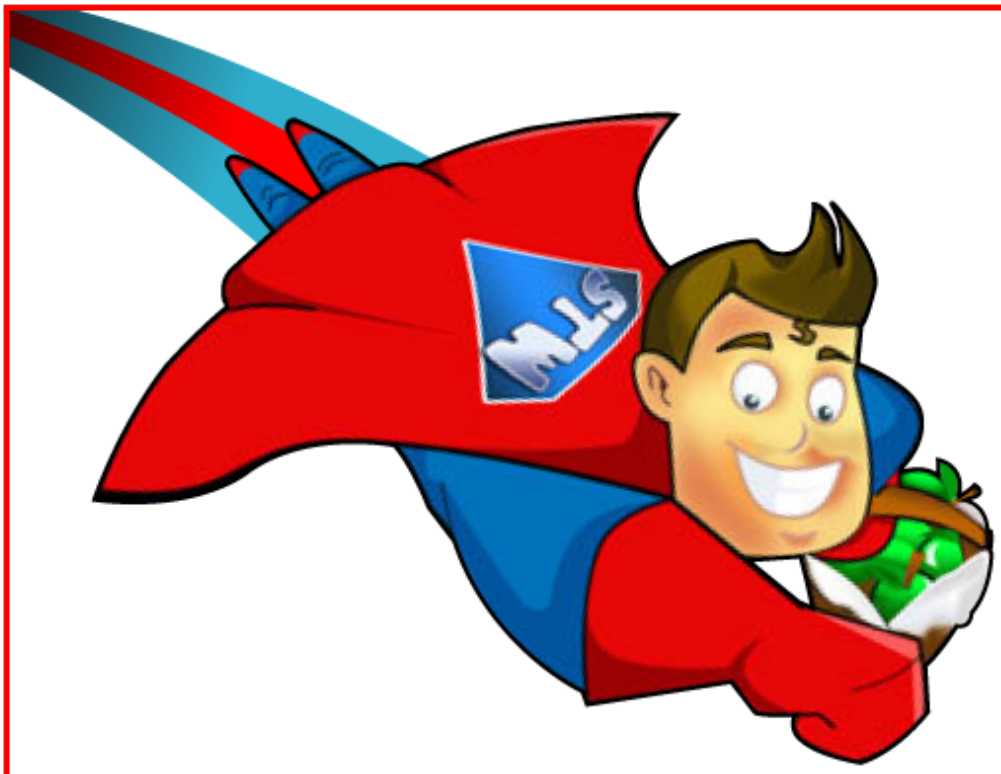

PREVIEW

Please log in or register to download the printable version of this worksheet.