Name: _____

Number Bonds

Use addition and subtraction to fill in the missing number of each number bond.

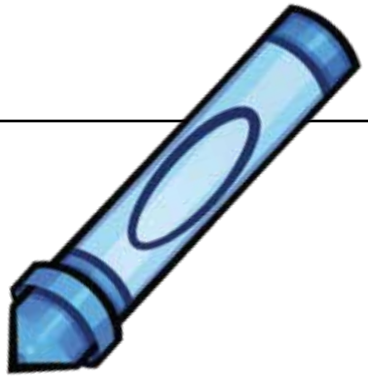

a.

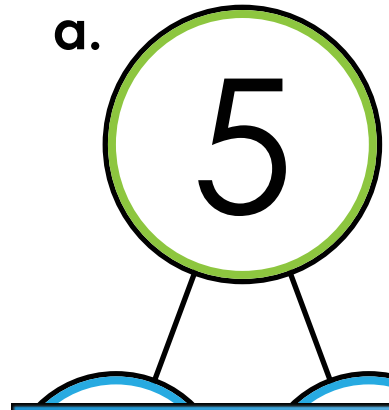

b.

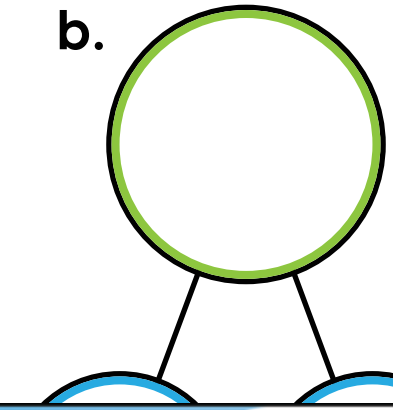

c.

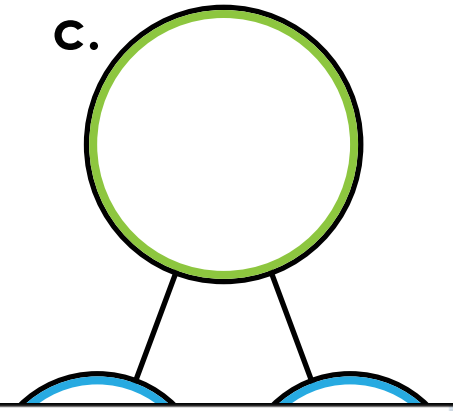

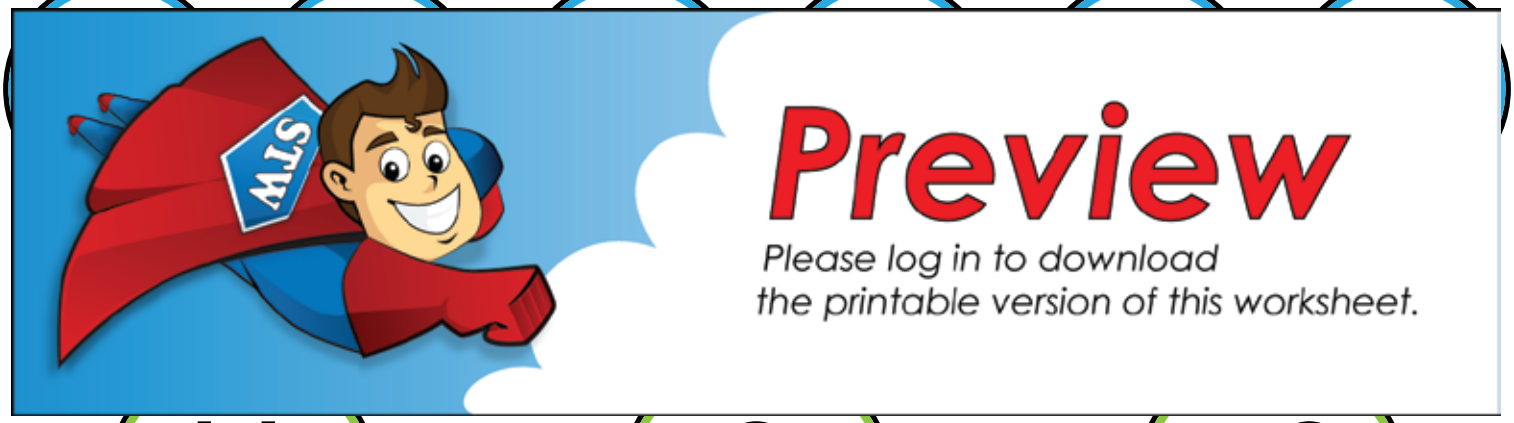

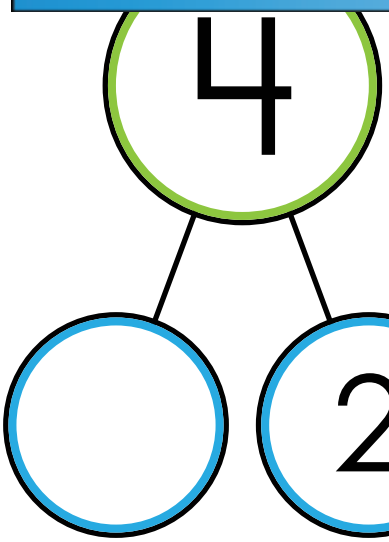

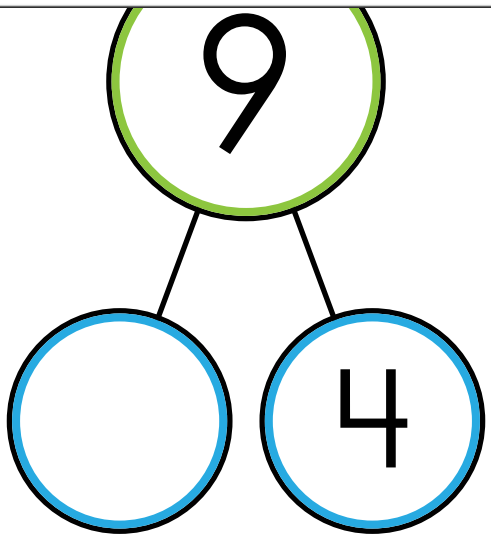

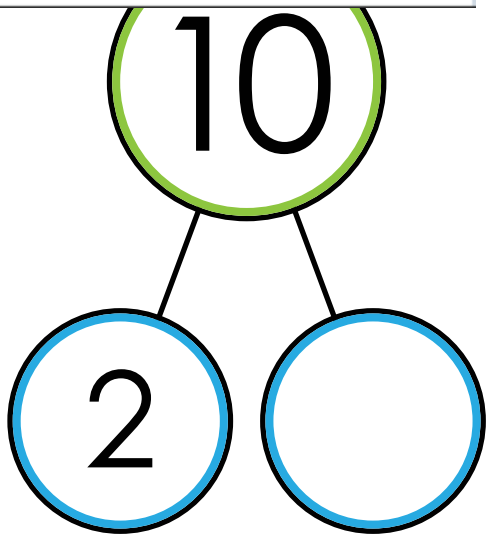

ANSWER KEY

Number Bonds

Use addition and subtraction to fill in the missing number of each number bond.

a.

b.

c.

Preview

Please log in to download the printable version of this worksheet.