Name: _____

Estimating Weight

1 pound = 16 ounces	A slice of bread weighs about an ounce.
1 ton = 2,000 pounds	A shoe weighs about a pound.
	A small car weighs about a ton.

Circle the most reasonable weight for each item pictured below.

1.

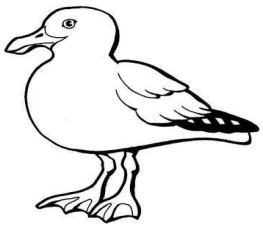

2 ounces
1 pound
10 pounds

2.

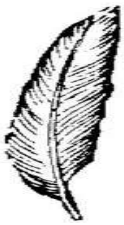

1 ounce
6 ounces
12 ounces

3.

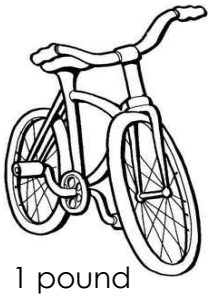

1 pound
4 pounds
20 pounds

4.

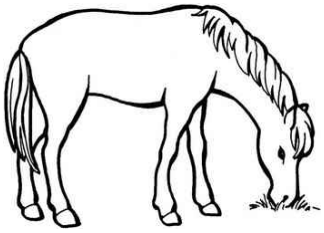

50 pounds
half a ton
12 tons

5.

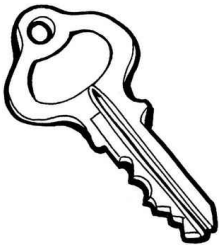

half an ounce
12 ounces
4 pounds

6.

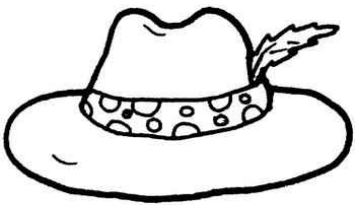

4 ounces
1 pound
10 pounds

7.

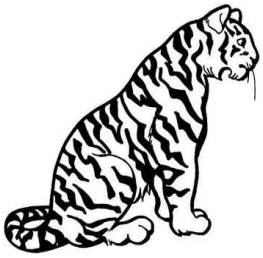

20 pounds
600 pounds
1 ton

8.

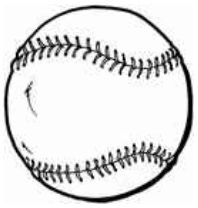

5 ounces
3 pounds
10 pounds

9.

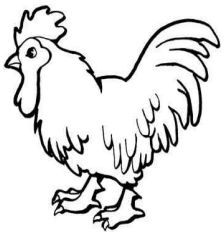

12 ounces
3 pounds
15 pounds

ANSWER KEY

Estimating Weight

1 pound = 16 ounces	A slice of bread weighs about an ounce.
1 ton = 2,000 pounds	A shoe weighs about a pound.
	A small car weighs about a ton.

Circle the most reasonable weight for each item pictured below.

1.

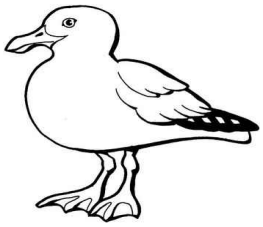

2 ounces

1 pound

10 pounds

2.

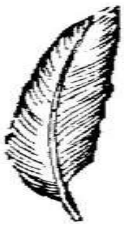

1 ounce

6 ounces

12 ounces

3.

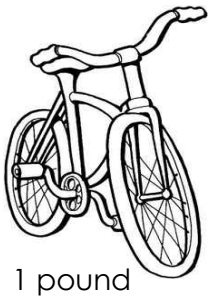

1 pound

4 pounds

20 pounds

4.

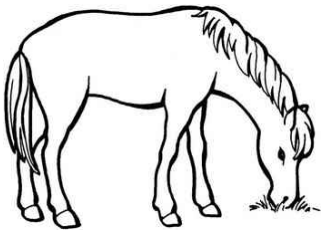

50 pounds

half a ton

12 tons

5.

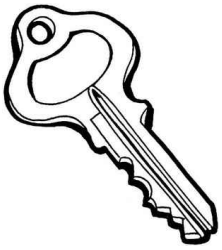

half an ounce

12 ounces

4 pounds

6.

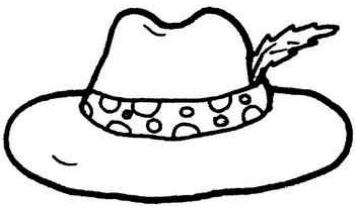

4 ounces

1 pound

10 pounds

7.

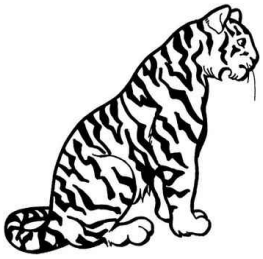

20 pounds

600 pounds

1 ton

8.

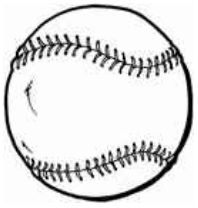

5 ounces

3 pounds

10 pounds

9.

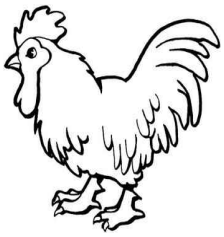

12 ounces

3 pounds

15 pounds