Name: _____

Juneteenth Bar Graph

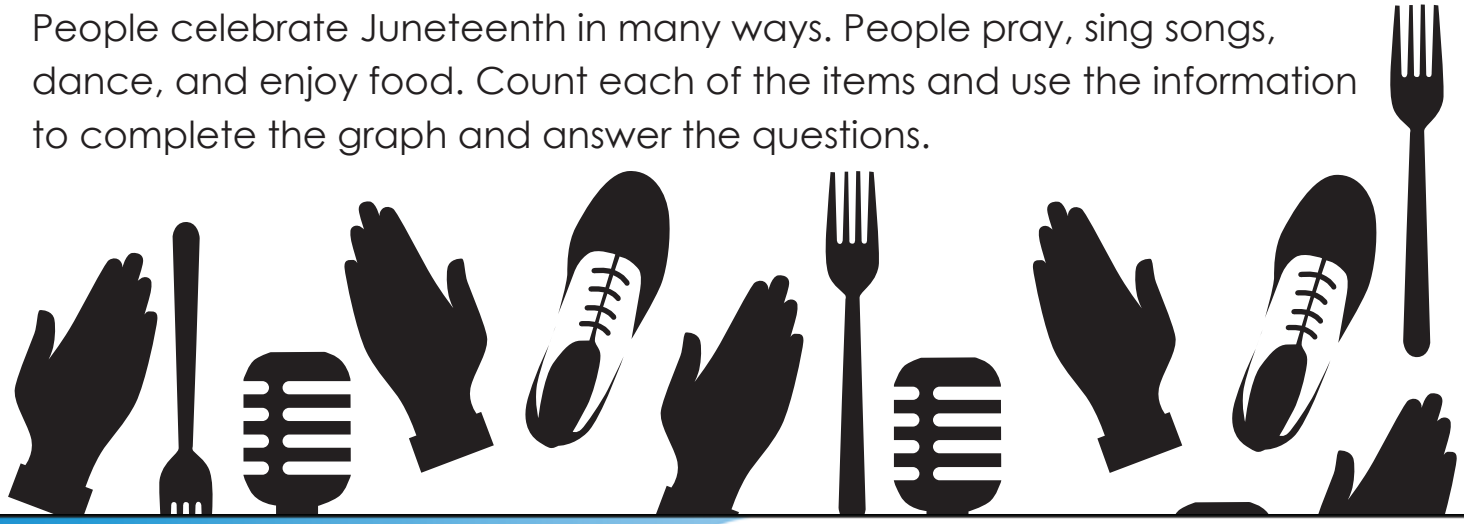

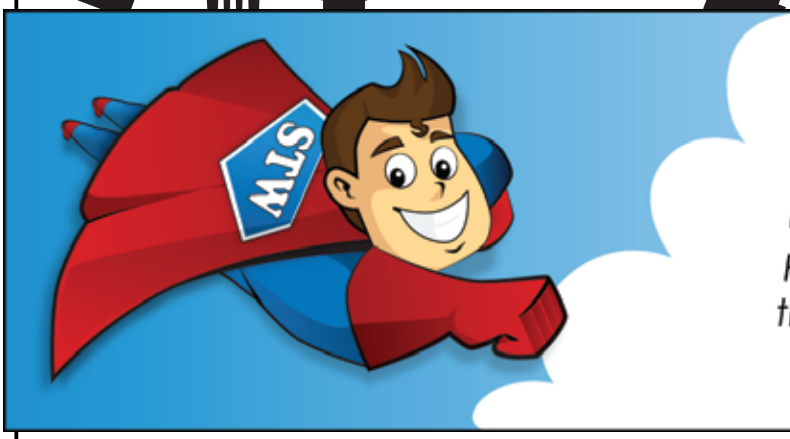

People celebrate Juneteenth in many ways. People pray, sing songs, dance, and enjoy food. Count each of the items and use the information to complete the graph and answer the questions.

Preview

Please log in to download the printable version of this worksheet.

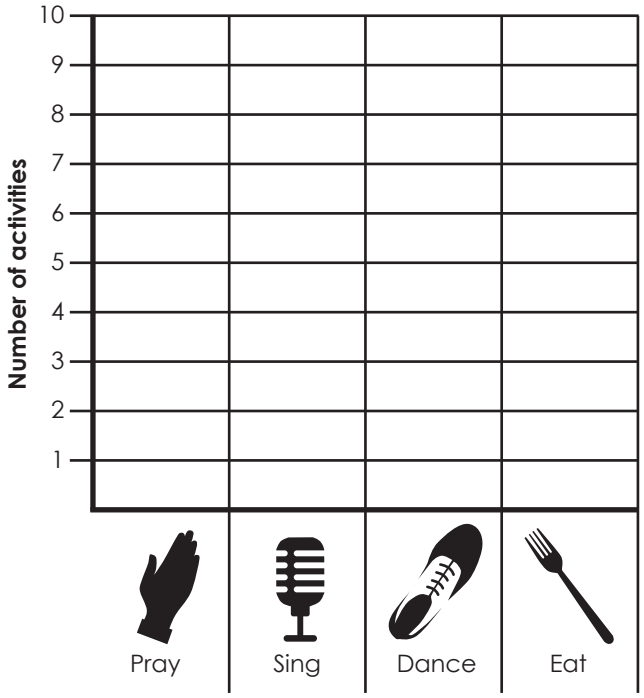

1. Which activity appears the most?

_____

2. Which activity appears the least?

_____

3. How many more prayers are needed to make 10? _____

4. How many more eaters are there than singers? _____

5. What is the total number of singers and dancers? _____

ANSWER KEY

Juneteenth Bar Graph

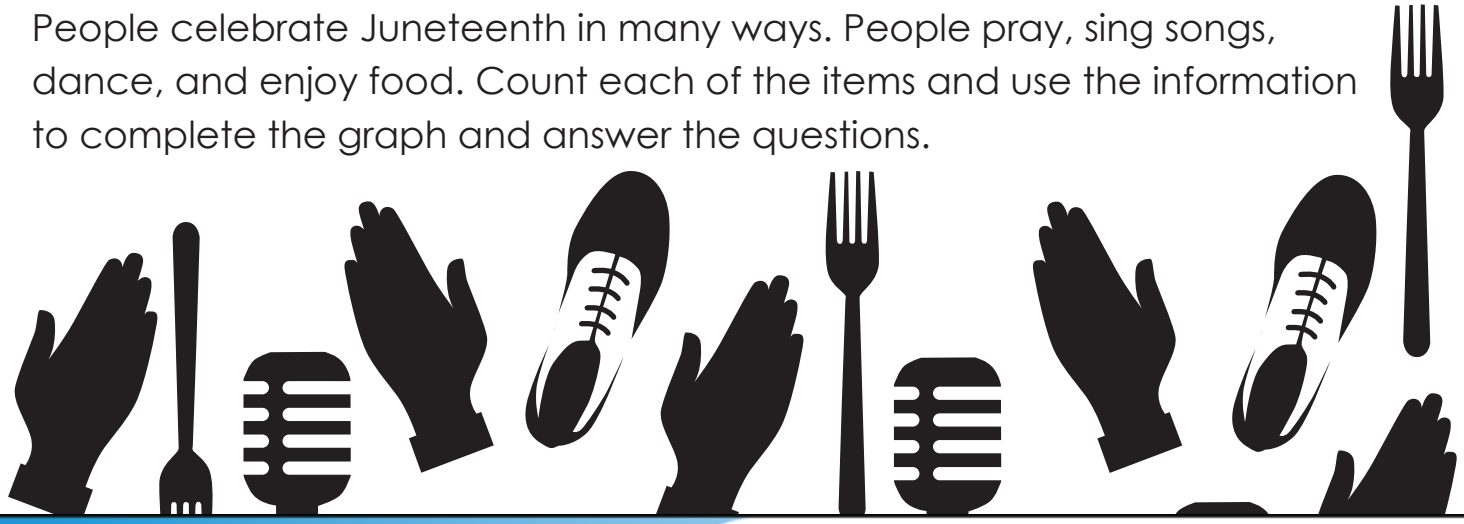

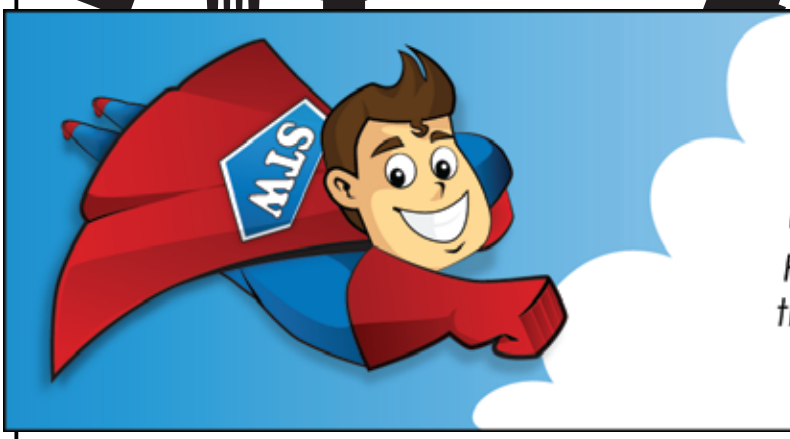

People celebrate Juneteenth in many ways. People pray, sing songs, dance, and enjoy food. Count each of the items and use the information to complete the graph and answer the questions.

Preview

Please log in to download the printable version of this worksheet.

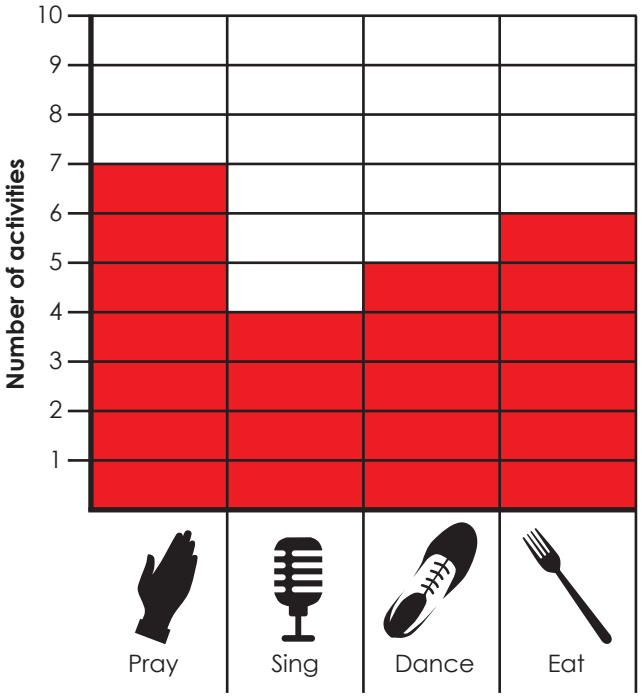

1. Which activity appears the most?

Pray

2. Which activity appears the least?

Sing

3. How many more prayers are needed to make 10? **3**

4. How many more eaters are there than singers? **2**

5. What is the total number of singers and dancers? **9**