Name: _____

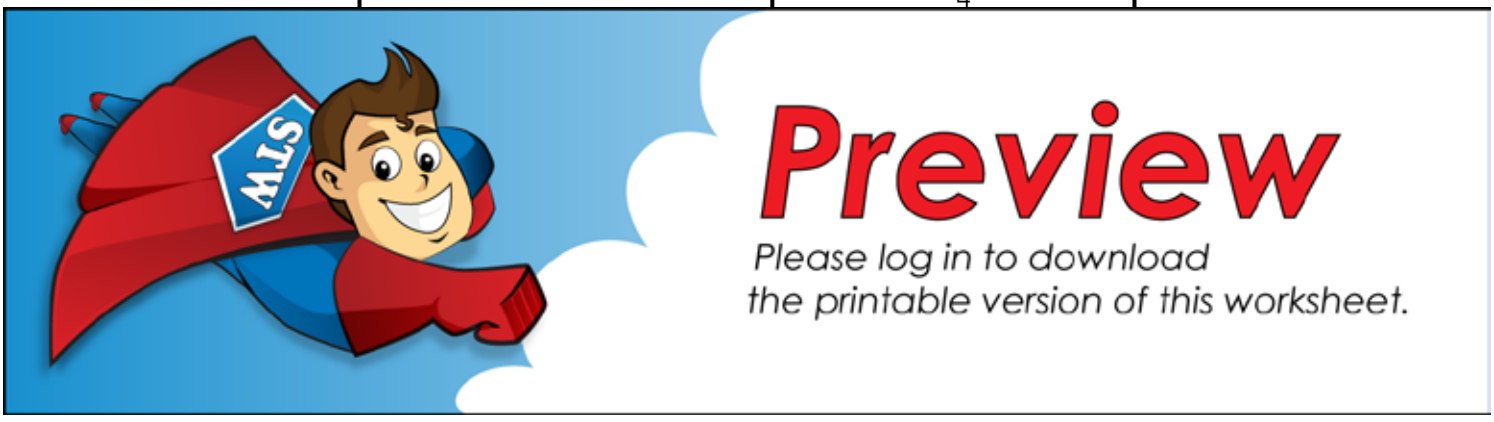

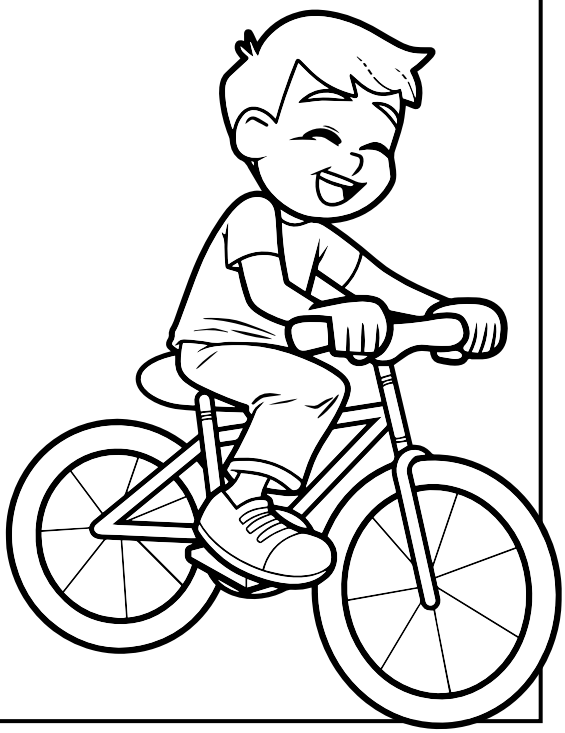

D-81 Fractions **Single-Step**

Daily Word Problem

The chart below shows how many miles Peyton, Devon, and Jordan rode their bikes.

Name	Miles
Peyton	$2\frac{1}{4}$
Devon	$4\frac{1}{4}$
Jordan	$3\frac{3}{4}$

answer: _____

Name: _____

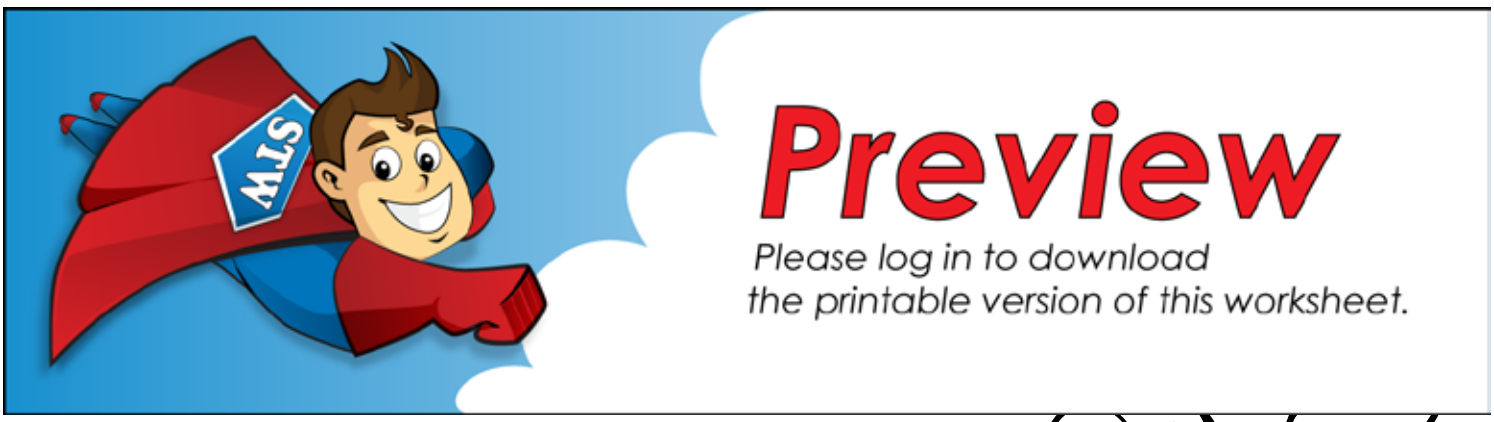

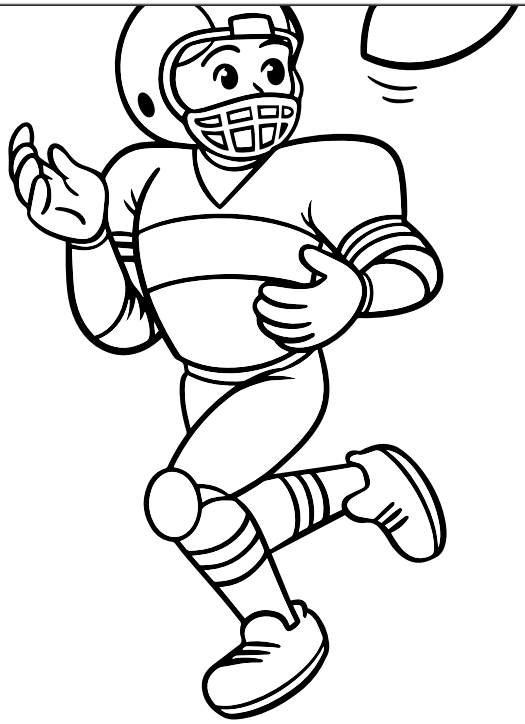

D-82 Operations **Multi-Step**

Daily Word Problem

There are 266 people watching a high school football game.

There are 10 rows with 20 people in each row.
There are 5 rows with 8 students in each row.

How many people are sitting in each of the last 2 rows of the stadium if each row has an equal amount of people?

answer: _____

Name: _____

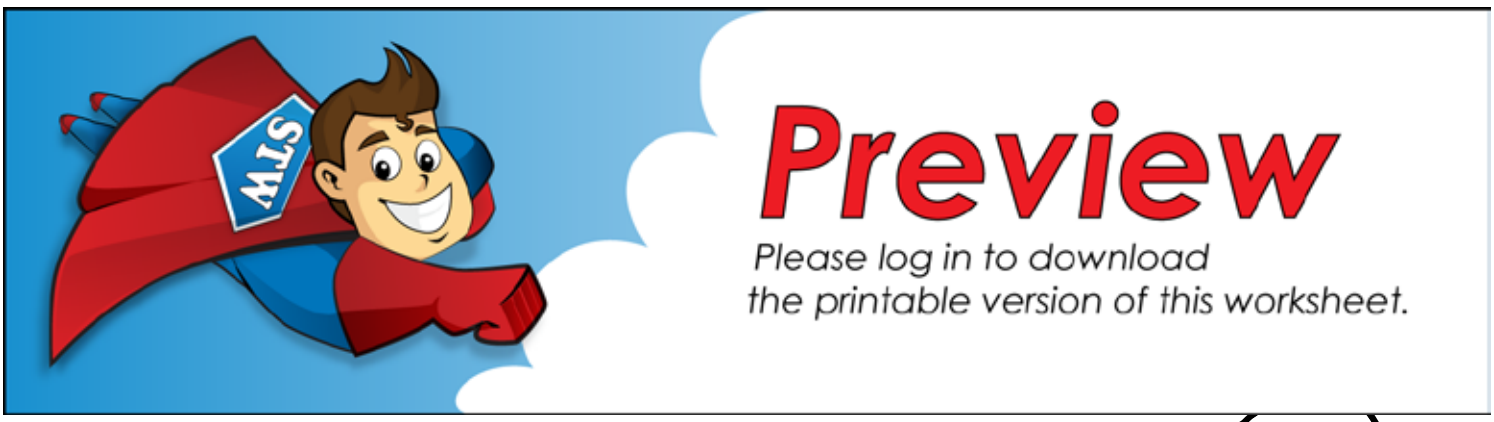

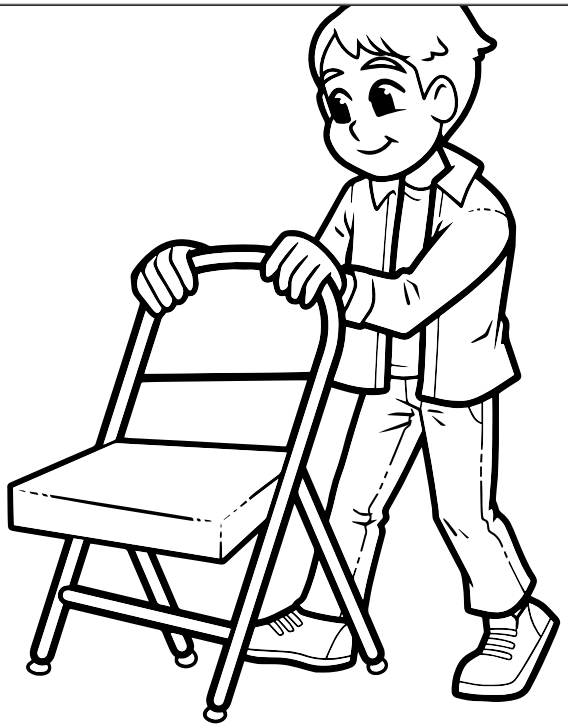

D-83 Operations Single-Step

Daily Word Problem

Wildwood Middle School bought 56 new chairs for students for $38 each.

How much money did the school spend on chairs?

Show your work.

answer: _____

Name: _____

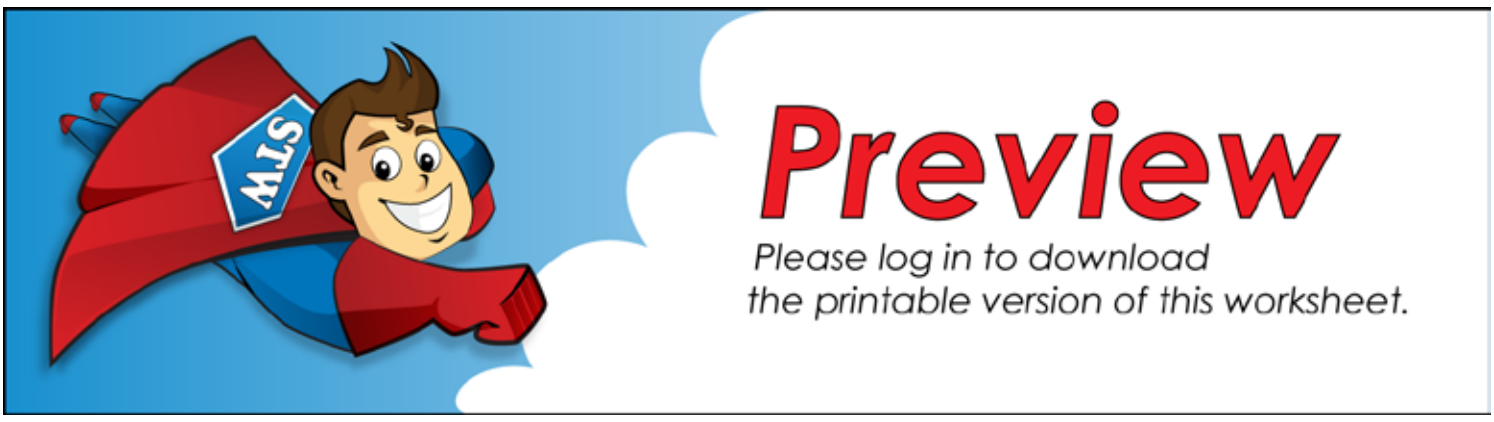

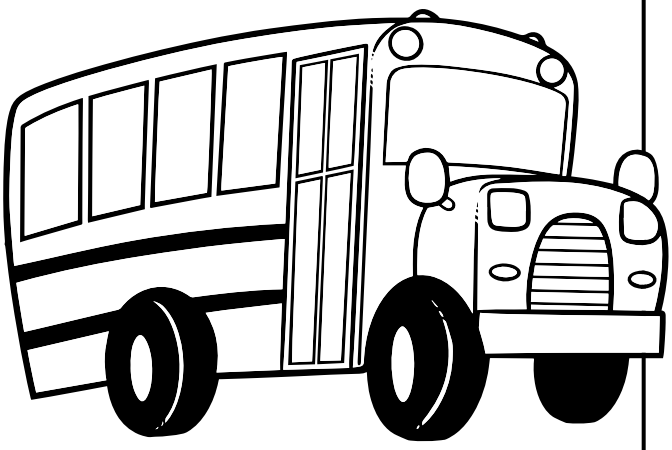

D-84 Operations **Multi-Step**

Daily Word Problem

A school bus can hold 52 students if they sit 4 to a row. How many students will fit on the school bus if they sit 6 to a row?

Hint: How many rows are there on the bus?

Show your work.

answer: _____

Name: _____

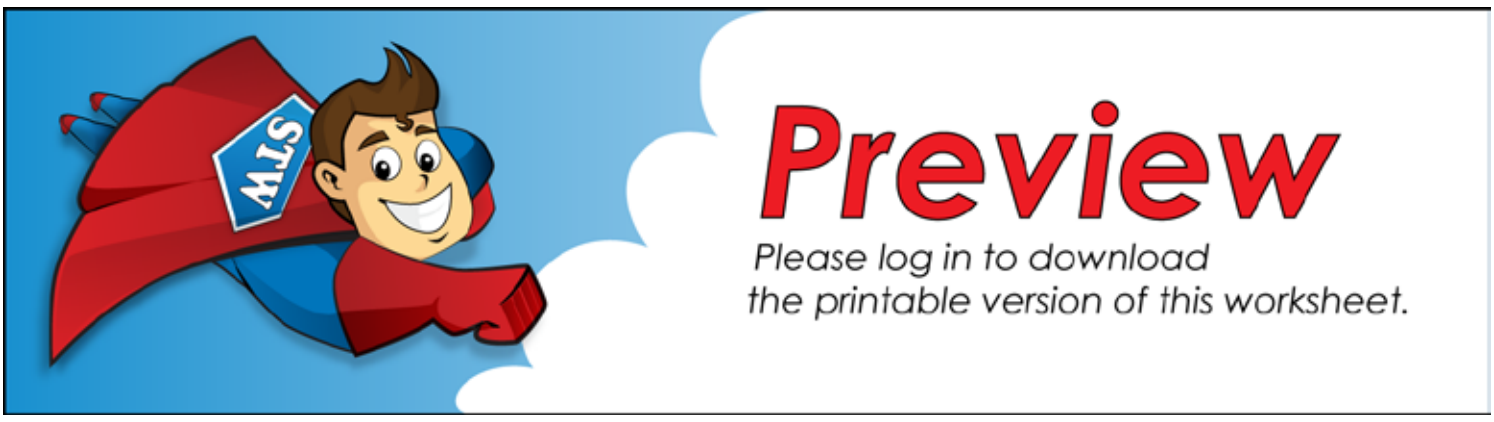

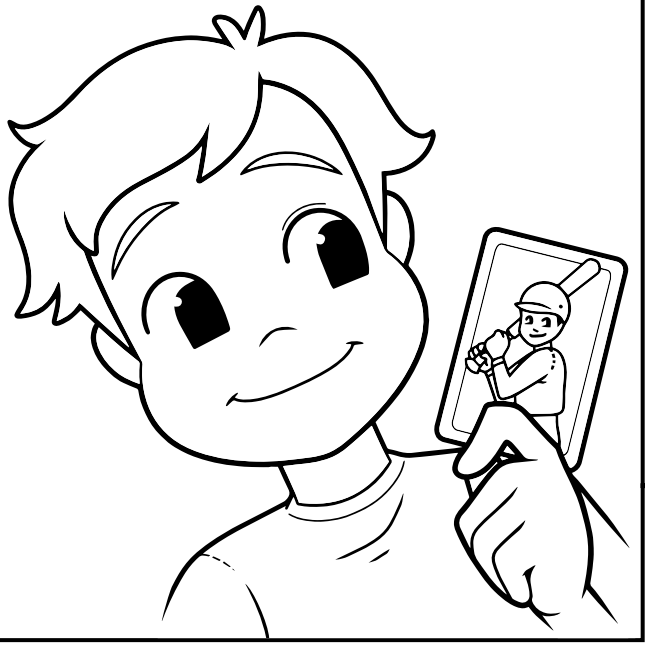

D-85 Comparing Fractions

Daily Word Problem

Leon has 9 baseball cards and 3 football cards.
He says $\frac{9}{12}$ of his cards are baseball cards.
His brother says that $\frac{3}{4}$ of Leon's cards are baseball cards.
Who is correct? Explain your answer.

_____

_____

D-81 through D-85 ANSWERS

Daily Word Problem

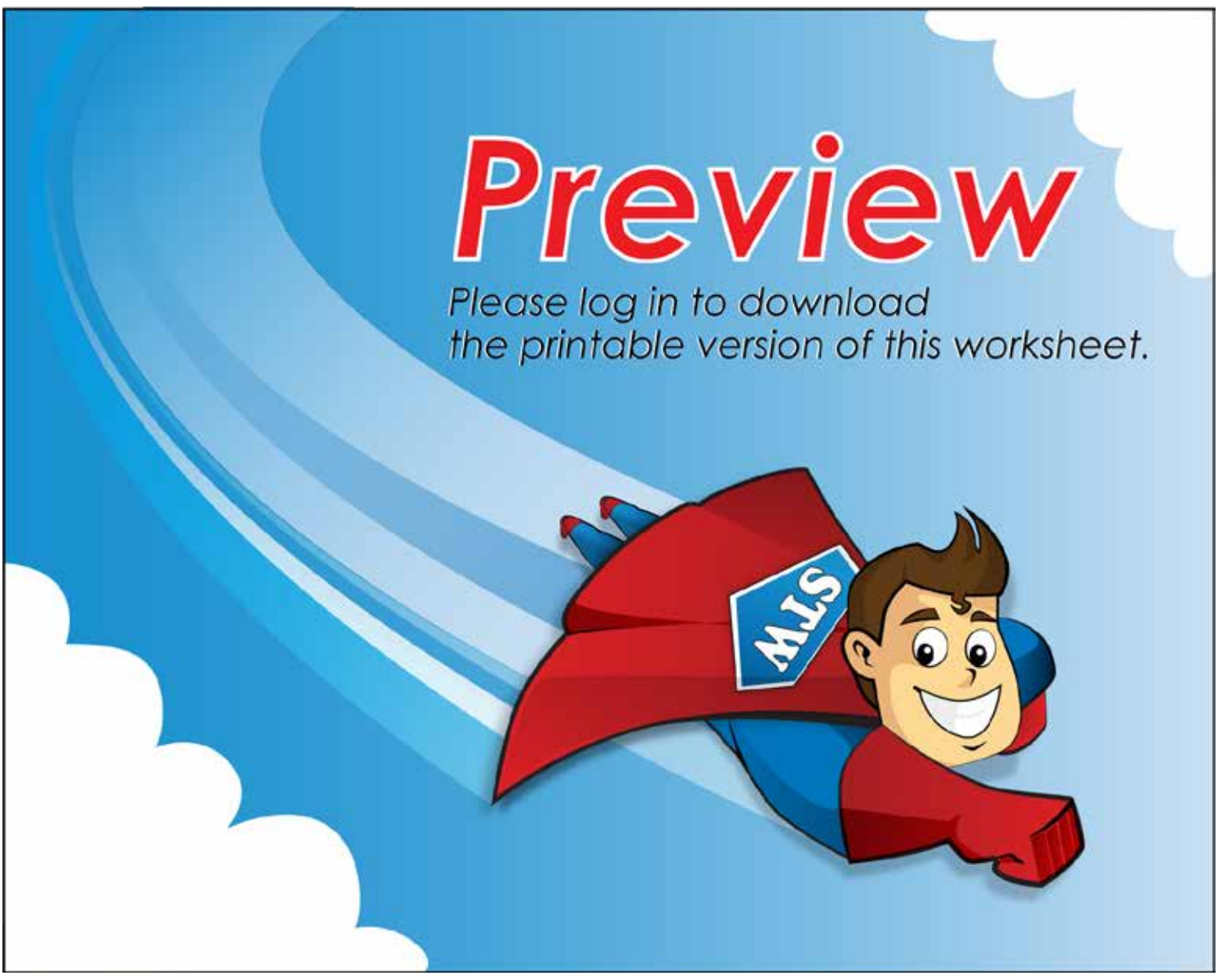

Super Teacher Worksheets - *www.superteacherworksheets.com*