Name: _____

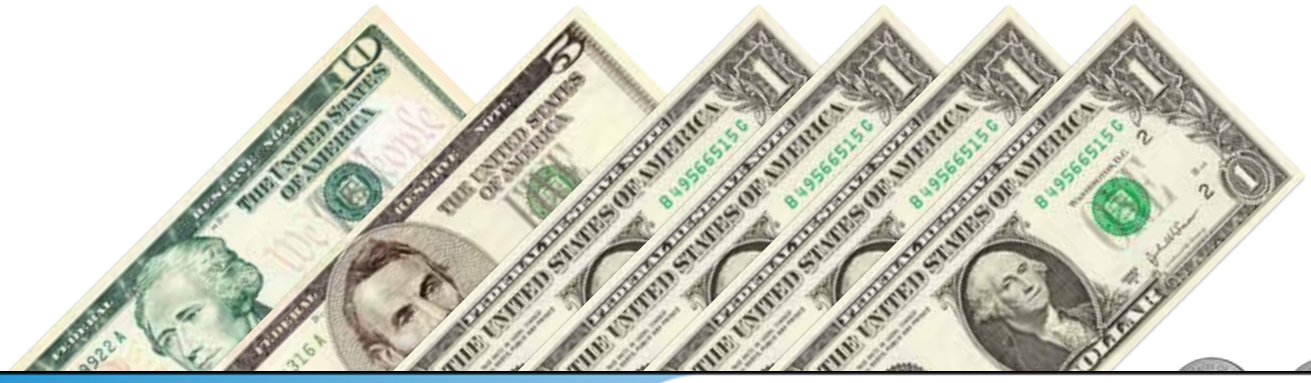

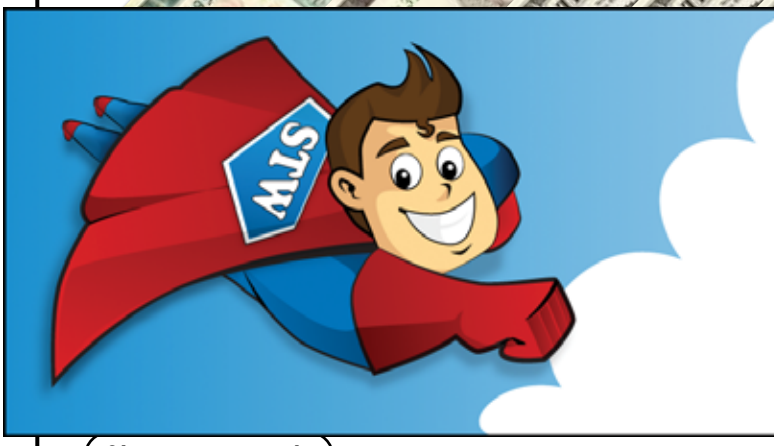

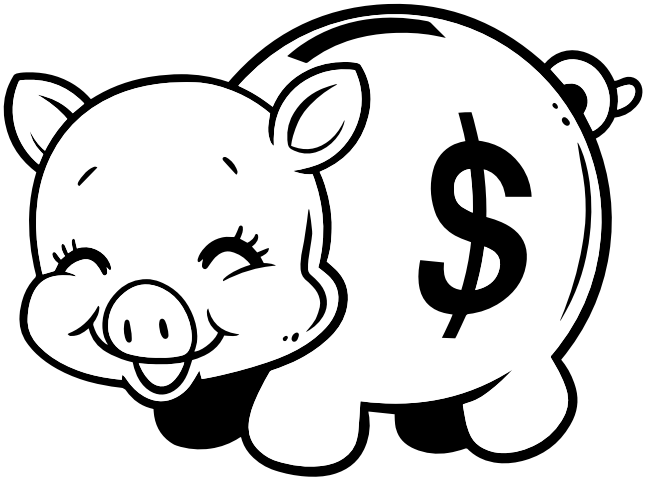

D-41 Counting Money; Operations with Money **Multi-Step**

Daily Word Problem

Astrid has the following dollar bills and coins:

Preview

Please log in to download the printable version of this worksheet.

Show your work.

answer: _____

Name: _____

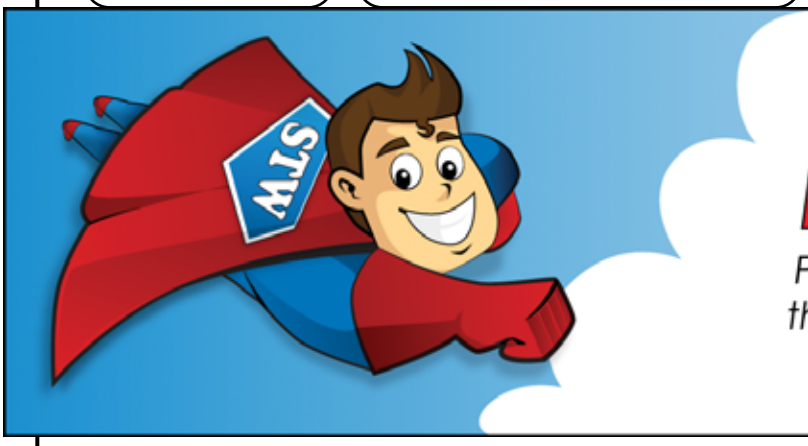

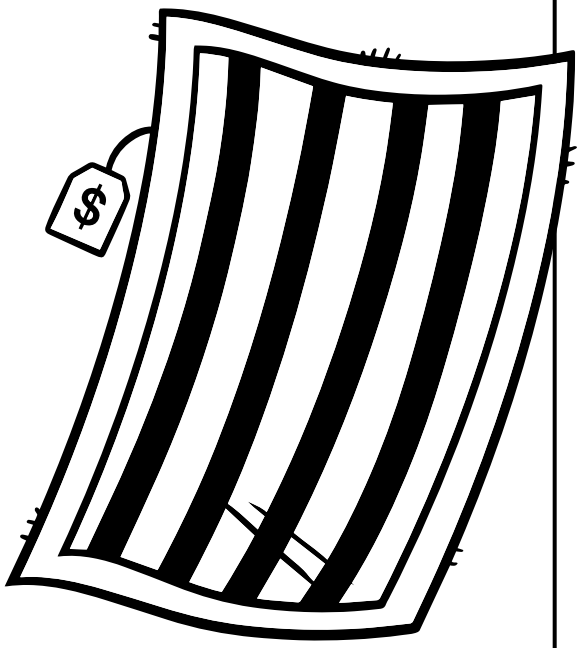

D-42 Operations with Fractions **Multi-Step**

Daily Word Problem

There are several racks of beach towels for sale at a store.

$\frac{1}{10}$ of the towels have stripes. $\frac{3}{10}$ have polka dots. $\frac{3}{10}$ have pictures of palm trees. The rest of the towels are plain blue.

What fraction of the towels are plain blue?

Show your work. ***Write your answer as a fraction.***

Preview

Please log in to download the printable version of this worksheet.

answer: _____

Name: _____

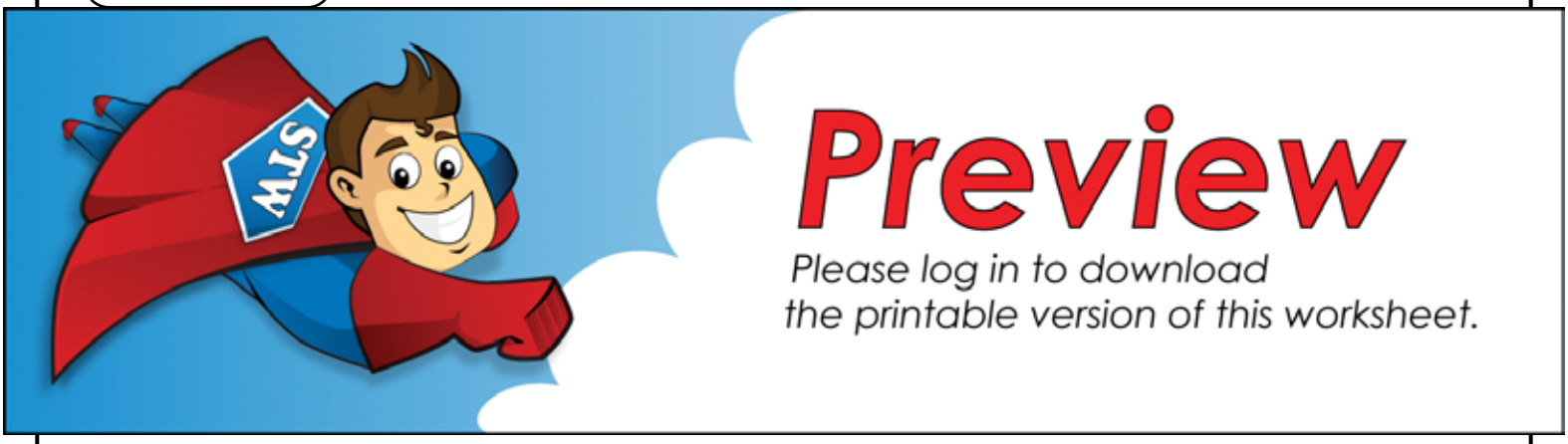

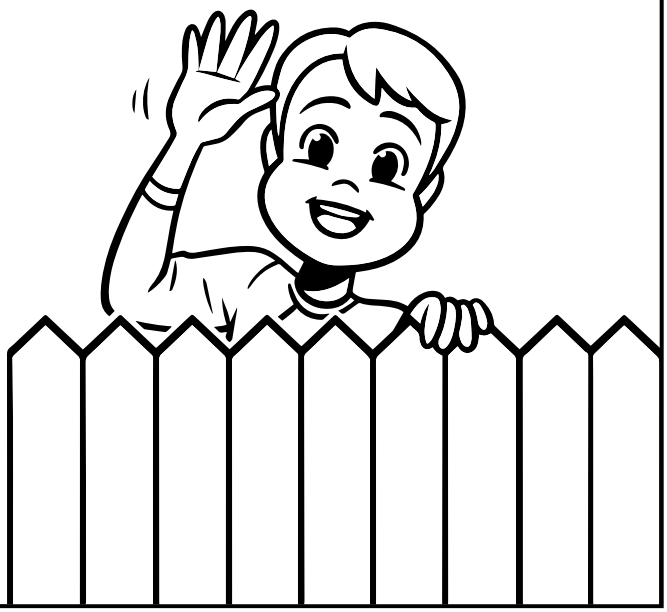

D-43 Perimeter **Single-Step**

Daily Word Problem

Mr. Hedgerow wants to put a fence around his rectangular-shaped yard.

The width of the yard is 75 feet. The length is 125 feet.

How many feet of fencing does Mr. Hedgerow need?

Show your work.

answer: _____

Name: _____

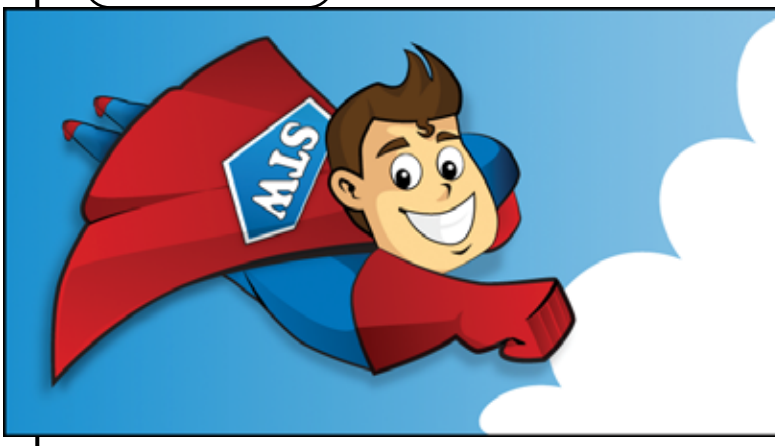

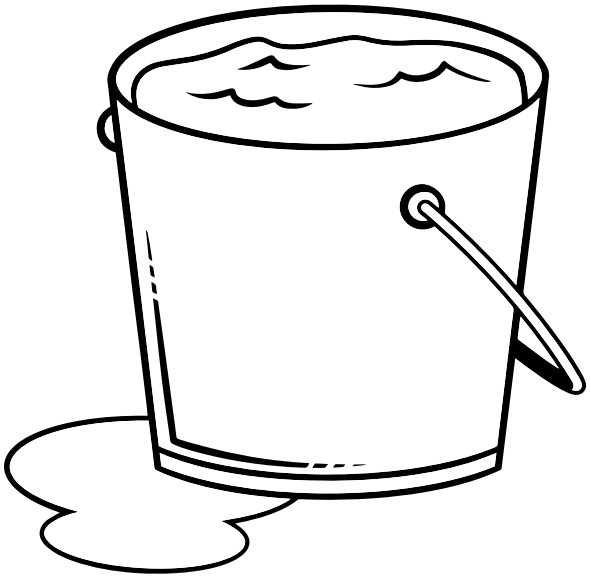

D-44 Operations Single-Step

Daily Word Problem

Benito has a bucket that weighs 453 grams.

He filled the bucket with water. Then he placed the bucket on the scale and it weighed 4,989 grams.

How much did the water weigh without the bucket?

Show your work.

Preview

Please log in to download the printable version of this worksheet.

answer: _____

Name: _____

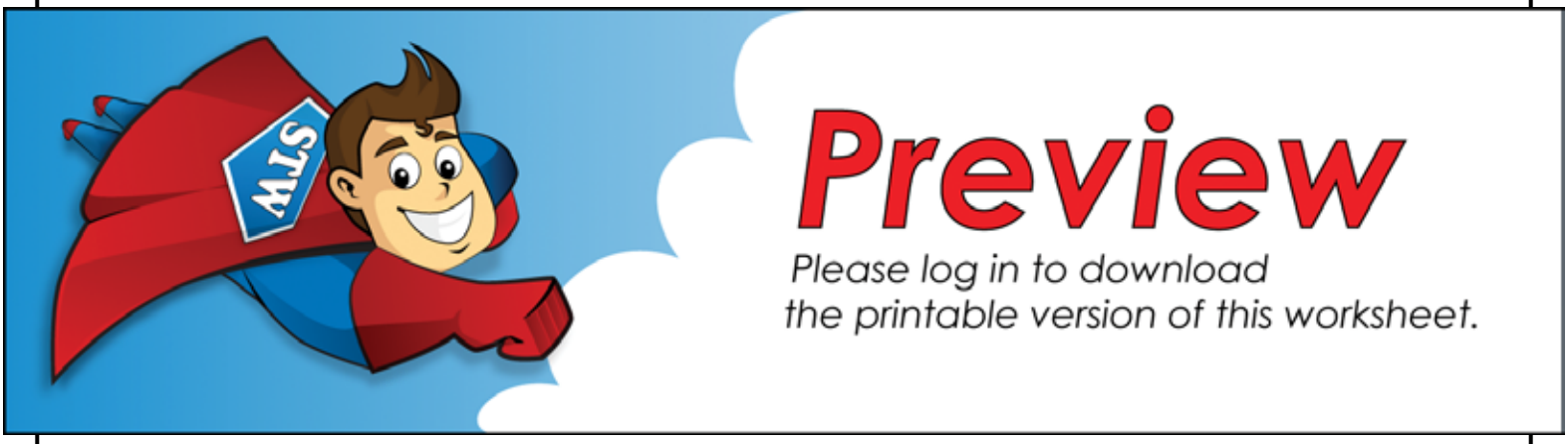

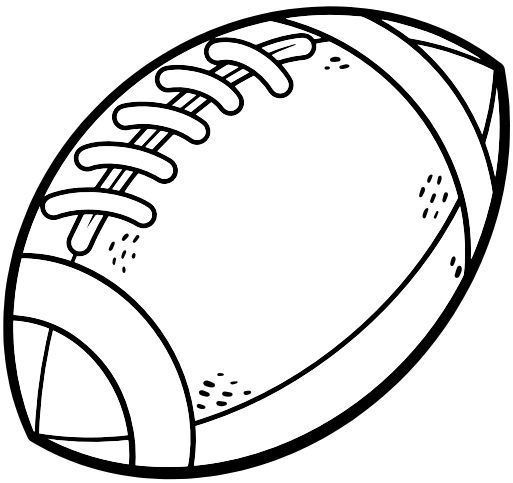

D-45 Perimeter **Single-Step**

Daily Word Problem

A football field is a rectangle that is 360 feet long by 160 feet wide. What is the perimeter of the football field?

Show your work.

answer: _____

D-41 through D-45 ANSWERS

Daily Word Problem

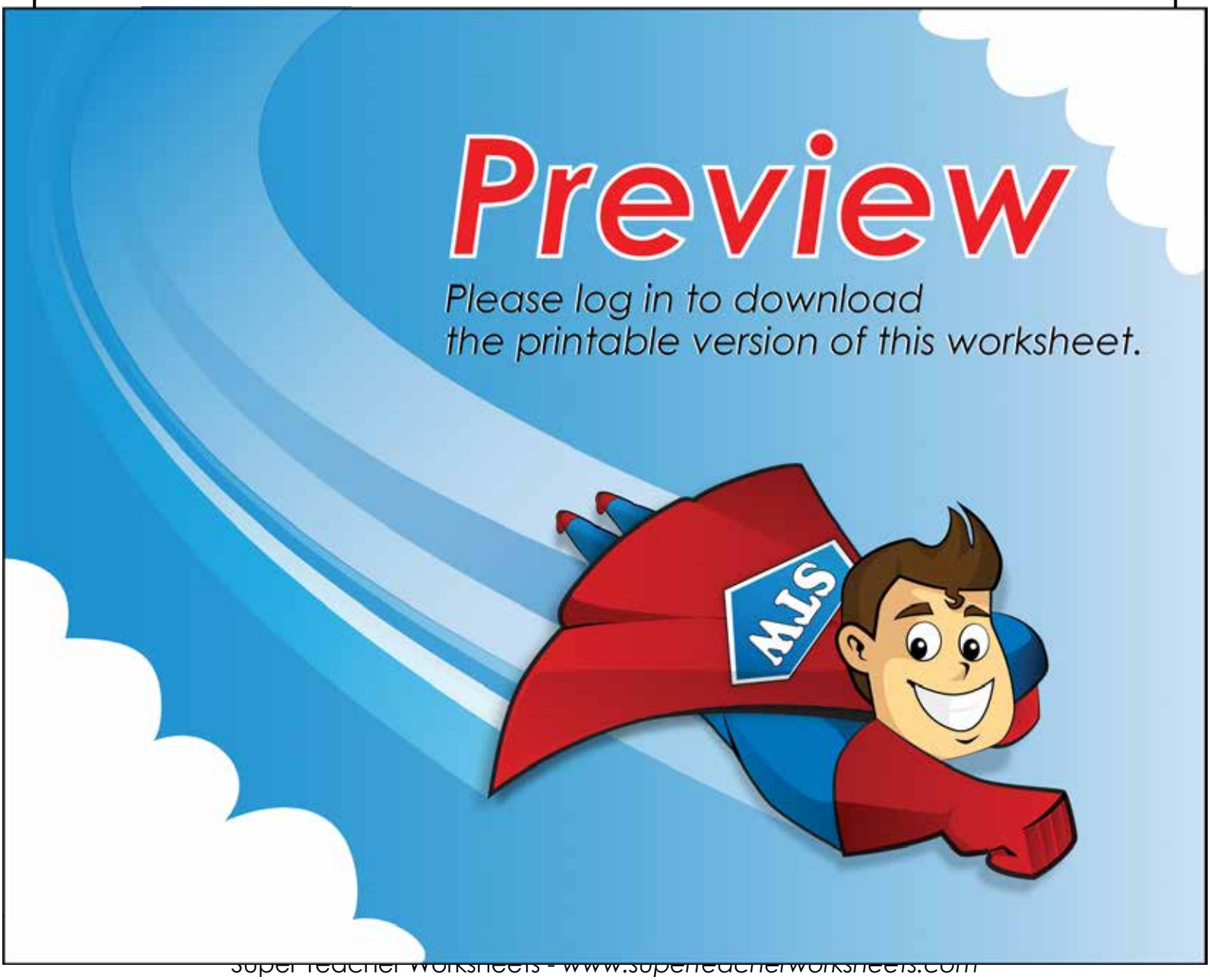

Super Teacher Worksheets - www.superteacherworksheets.com