Name: _____

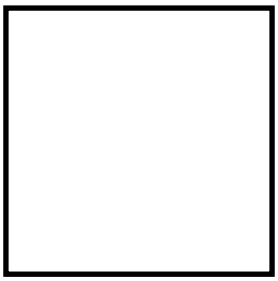

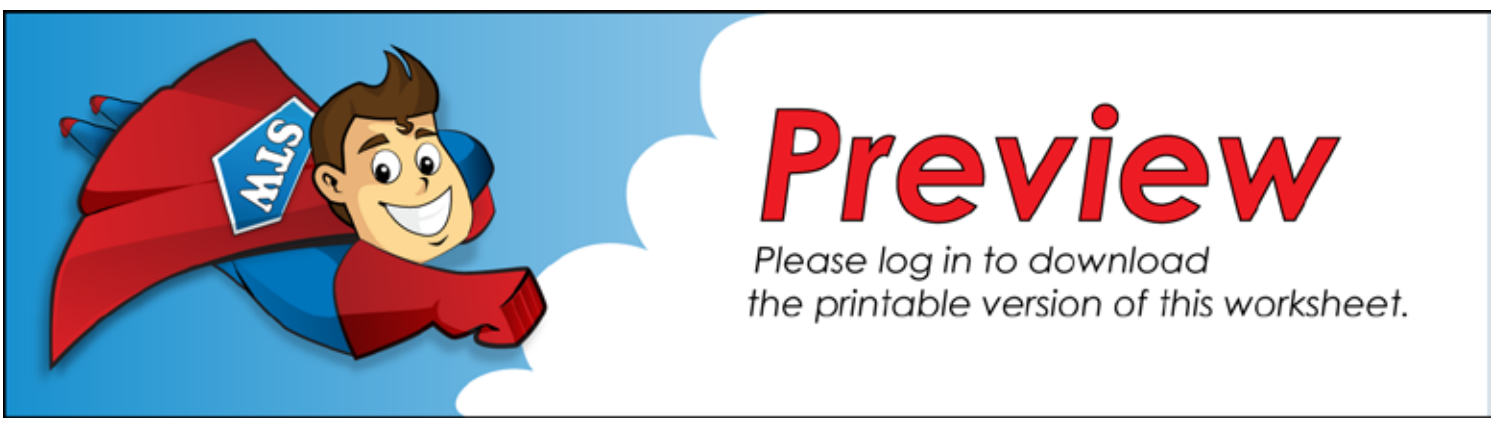

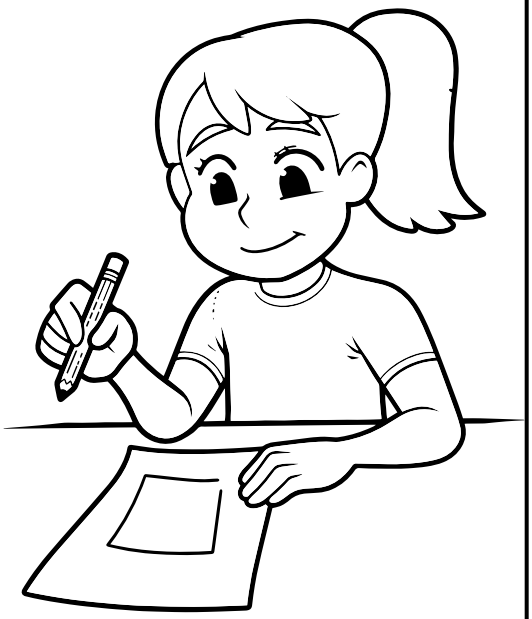

D-111 Geometry

Daily Word Problem

Dylan's teacher asked her to draw a figure that has ONLY two lines of symmetry. She drew the square below.

Name: _____

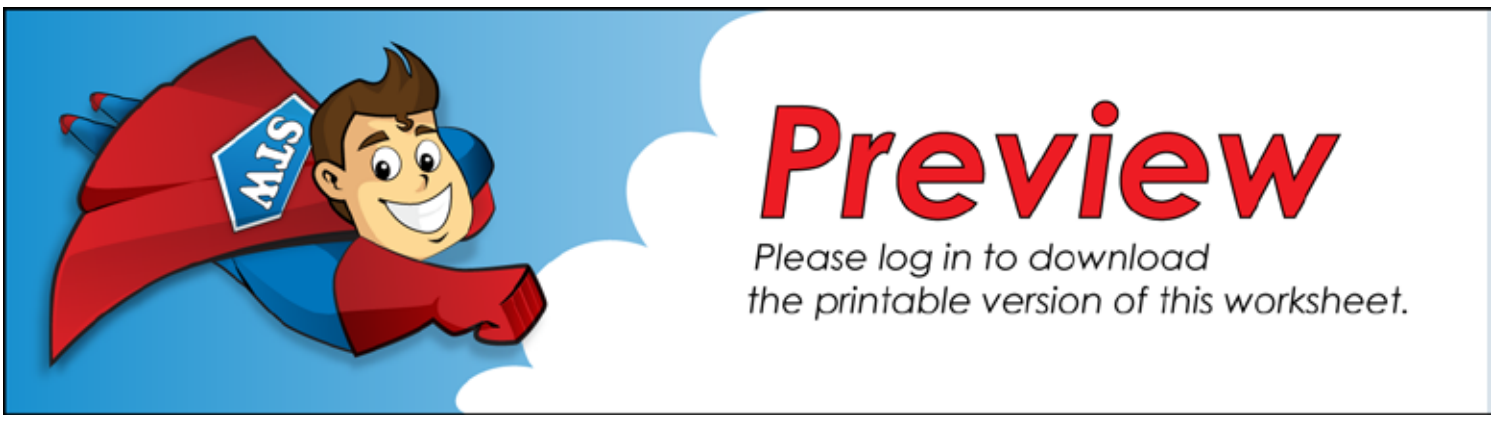

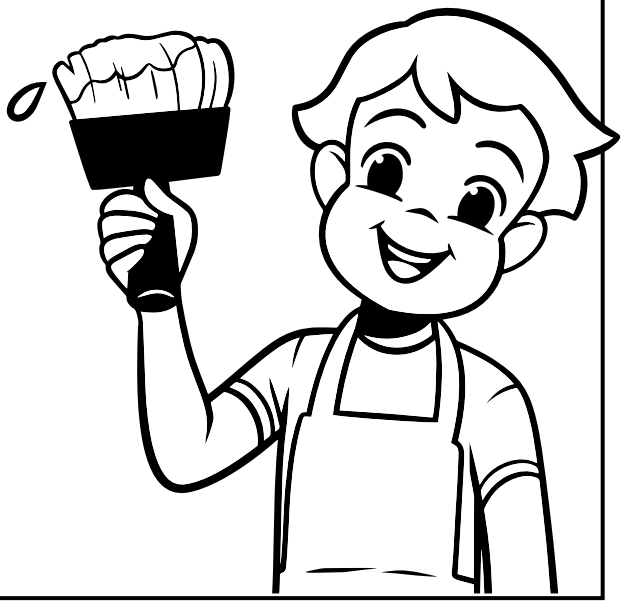

D-112 Operations with Fractions **Single-Step**

Daily Word Problem

Ronaldo paints Mr. Marco's fence in $\frac{3}{4}$ of an hour.
It takes him 3 times as long to paint Mrs. Smith's fence.
How long does it take him to paint Mrs. Smith's fence?

Show your work. ***Write your answer as a mixed number.***

answer: _____

Name: _____

D-113 Fractions & Decimals

Daily Word Problem

Fill in the chart below with the decimal equivalent and word form for each fraction.

Fraction	Decimal	Word Form
$\frac{2}{10}$		
$\frac{5}{10}$		
$\frac{6}{10}$		
$\frac{7}{10}$		

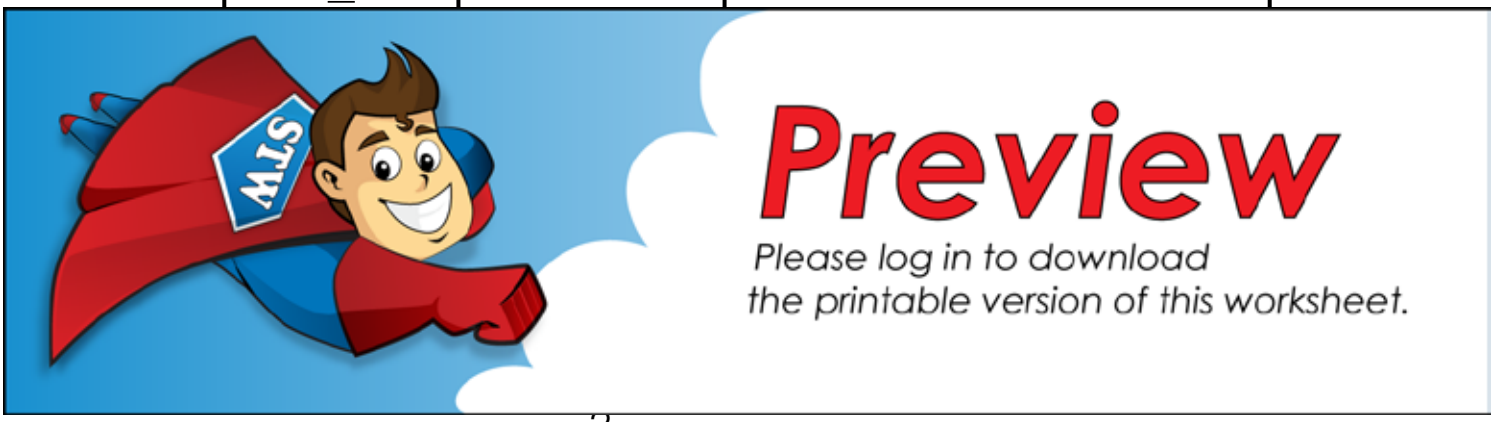

Which is smaller, 0.2 or $\frac{2}{10}$? _____

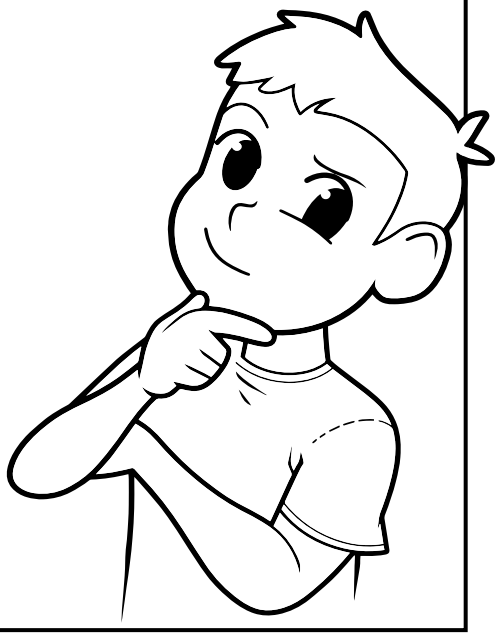

Name: _____

D-114 Geometry; Operations **Single-Step**

Daily Word Problem

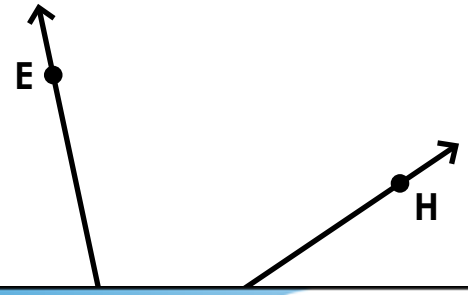

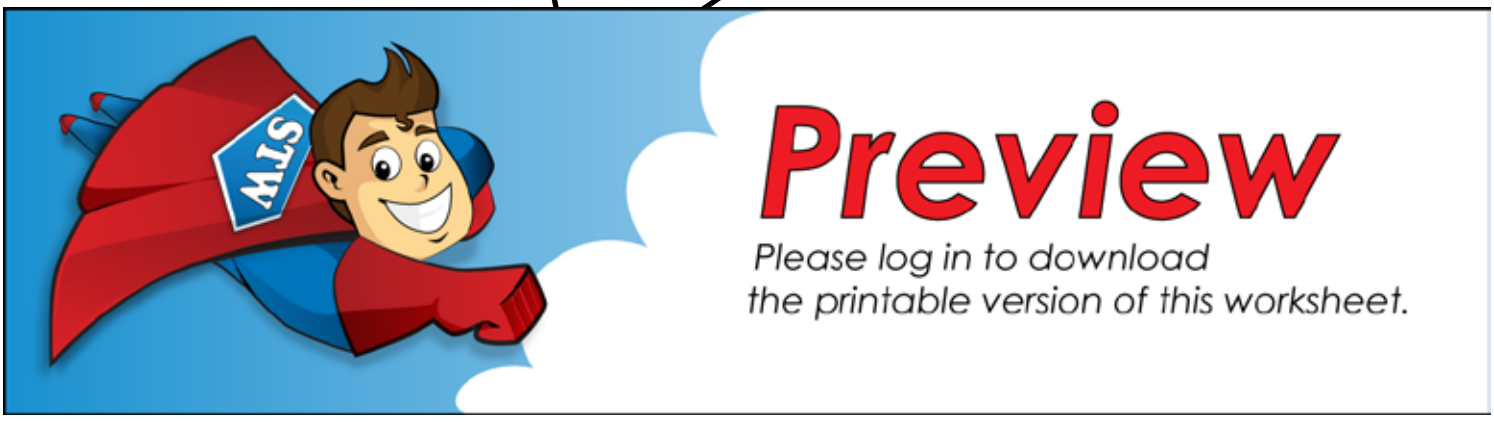

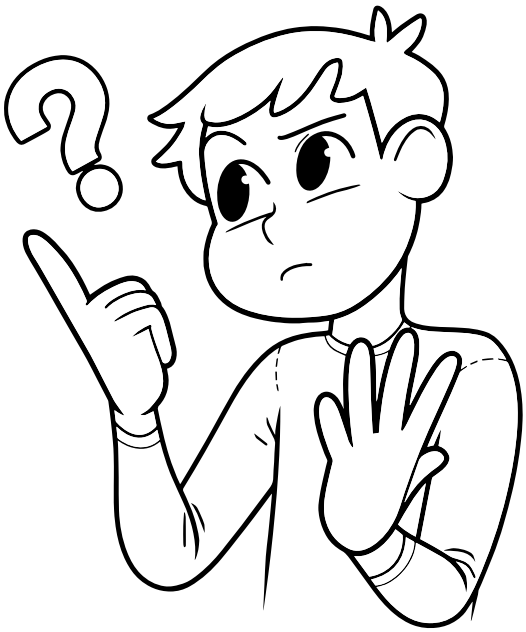

The measure of angle EFG shown below is 102 degrees.
What is the measure, in degrees, of angle EFH?

answer: _____

Name: _____

D-115 Operations with Fractions **Single-Step**

Daily Word Problem

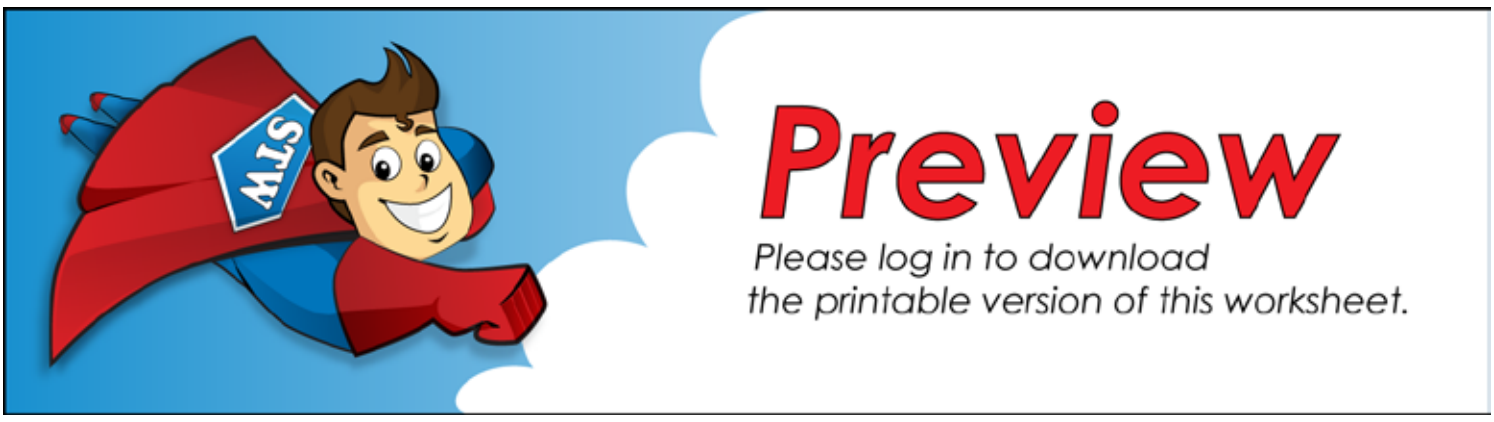

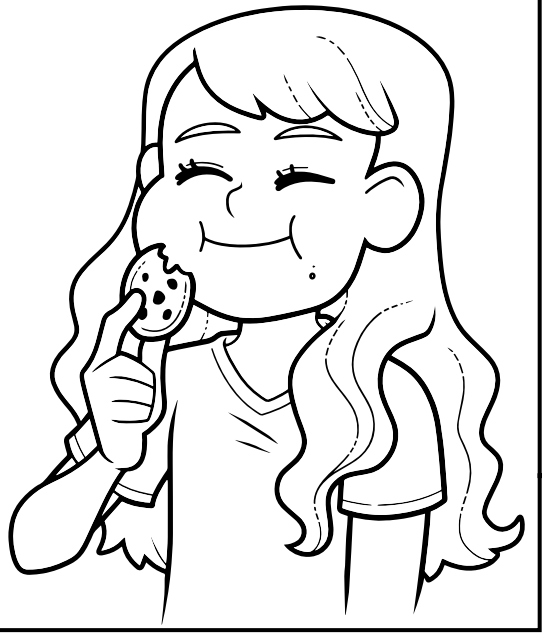

Mara has $\frac{1}{2}$ of a cookie in her lunch.

Kaitlin has 5 times as many cookies as Mara.

How many cookies does Kaitlin have?

Show your work.

answer: _____

D-111 through D-115 ANSWERS

Daily Word Problem

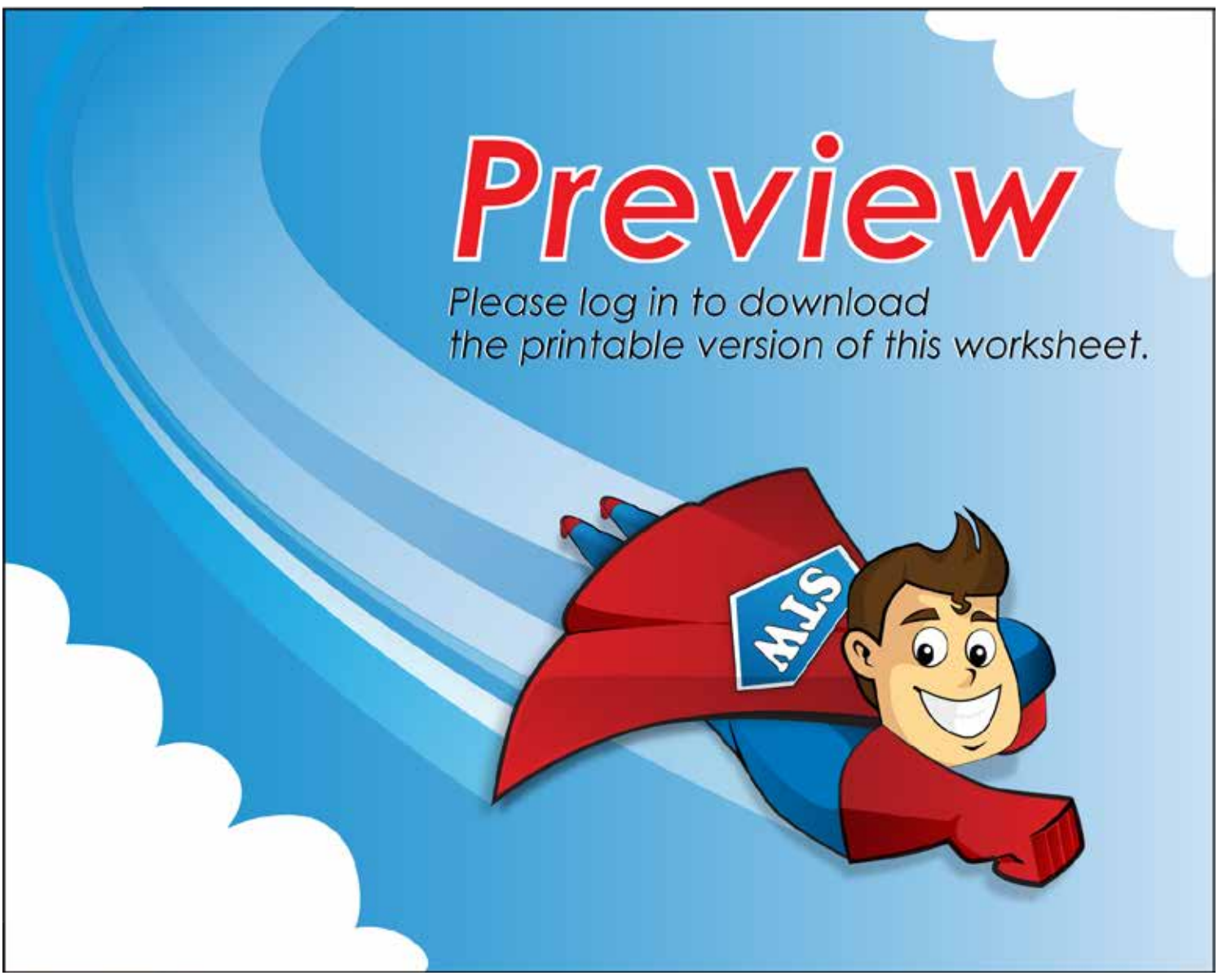

Super Teacher Worksheets - *www.superteacherworksheets.com*