Name: _____

Daily Math Practice

D

011

Math Buzz

Keia had 16 ounces of milk. She poured an equal amount of milk into two bowls of cereal. How many ounces of milk did Keia pour into each bowl? **Show your work**

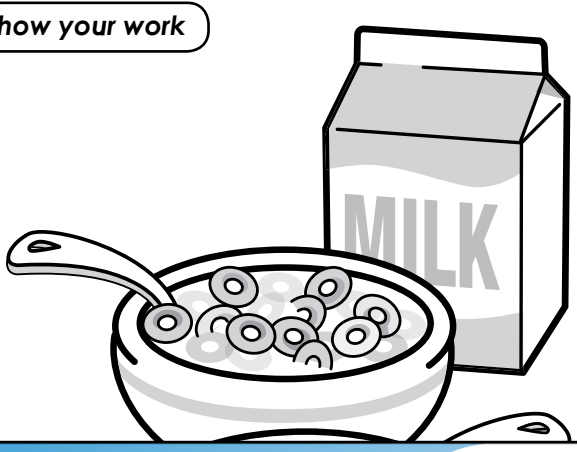

Label each shape as open or closed.

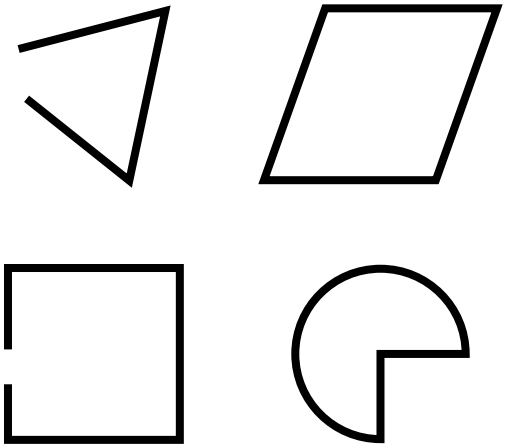

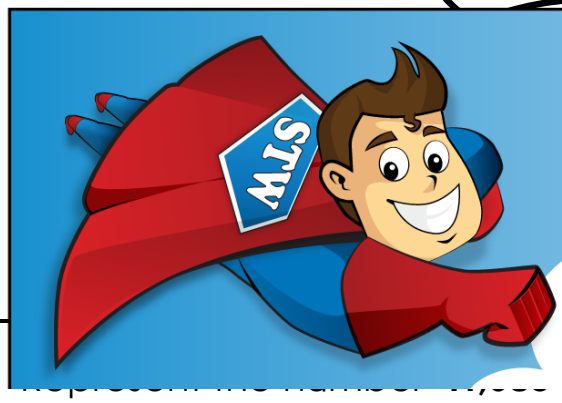

Preview

Please log in to download the printable version of this worksheet.

Represent the number 4,756 on the place value chart below.

M		H Th	T Th	Th		H	T	O
	,				,			

Write the number in word form. _____

Order the numbers from **least to greatest**.

5,293 **2,935** **3,532**

_____ _____ _____

Solve.

(171 + 897) + 6,328 = _____

519 + (1,973 + 4,756) = _____

Name: _____

Daily Math Practice

D

012

Math Buzz

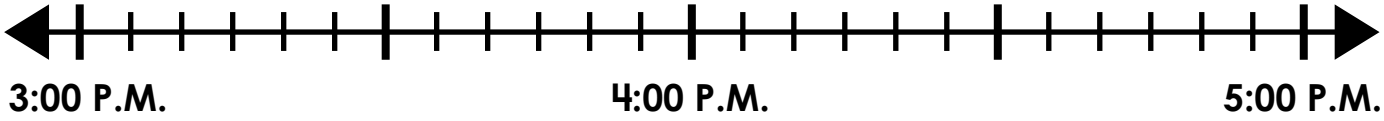

Roman ended soccer practice at 4:45 P.M. He was there for 1 hour and 30 minutes. Use the number line to find what time Roman's soccer practice started.

Start Time: _____

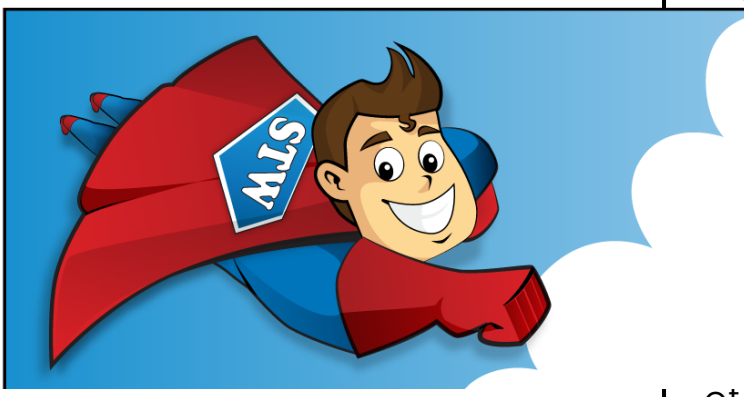

Add. ***Show your work***

Preview

Please log in to download the printable version of this worksheet.

23,936
+ 59,580

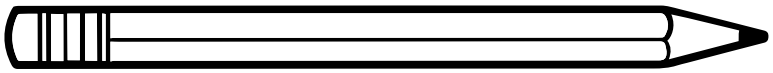

Compare each set of numbers using the words "is greater than", "is less than", or

ot a pencil.

grams **kilograms**

Represent the number **75,329** on the place value chart below.

M	,	H Th	T Th	Th	,	H	T	O

Write the number in expanded form. _____

Name: _____

Daily Math Practice

D

013

Math Buzz

Lakeview Elementary has a new playground. Find the perimeter and area of the new school playground.

9m

6m

Write the number in standard and expanded form.

twenty-eight thousand, nine hundred thirty-six

standard: _____

expanded: _____

_____

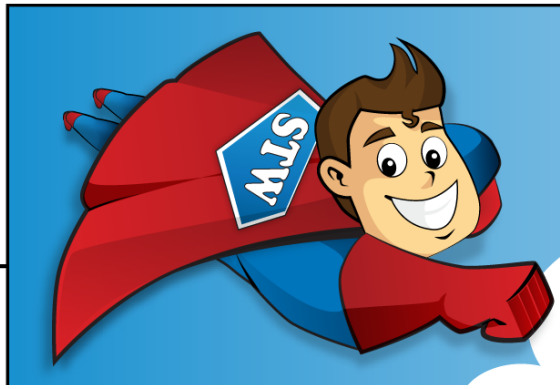

Order the numbers from **greatest to least**

Preview

Please log in to download the printable version of this worksheet.

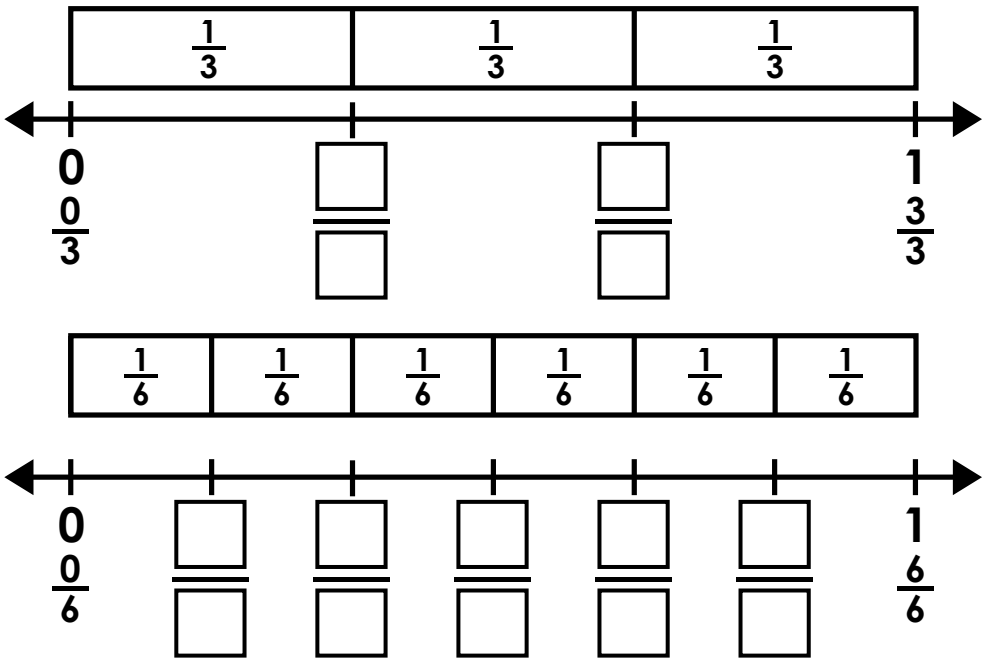

Find the product of 3 and 9.

_____

4 x 8 = _____

7
x 6
_____

Name: _____

Daily Math Practice

D

014

Math Buzz

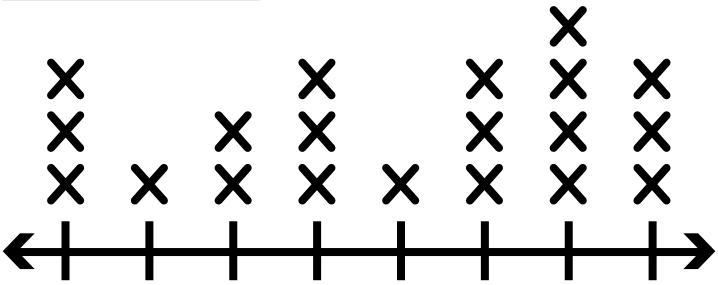

There are 438 total students enrolled in kindergarten through eighth grade at Westwood Charter School for the upcoming school year. The line plot below shows the number of students per classroom.

Westwood Charter School's Class Size

key: X = 1 class

How many classes have 21 students?

_____

How many classes have fewer than 21 students?

_____

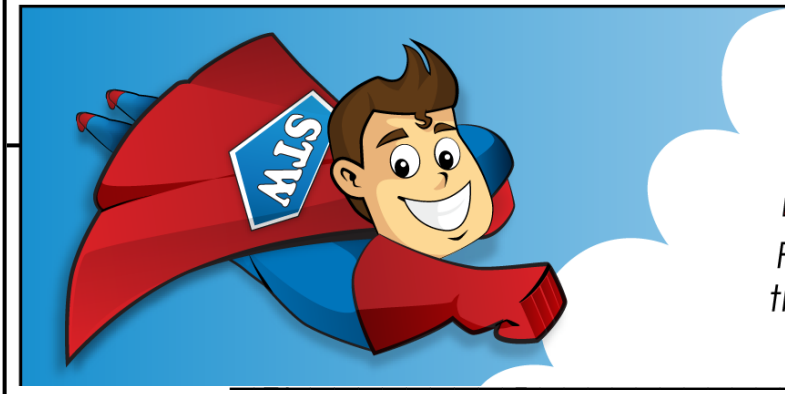

How many total classes at Westwood Charter School?

Preview

Please log in to download the printable version of this worksheet.

word: _____

_____

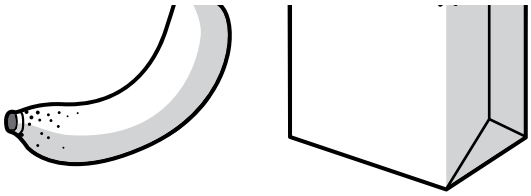

Subtract. ***Show your work***

Find the difference between 56,423 and 18,365.

_____

72,000
– 34,596

_____ **= 65,715 – 21,864**

Round each number to the **nearest thousand**.

4,716 _____

38,495 _____

Name: _____

Daily Math Practice

D

015

Math Buzz

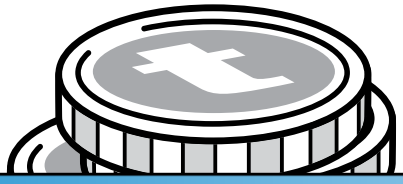

Jimena had 7 tokens to play games at the school carnival. Easton had two times as many tokens as Jimena. How many tokens did Jimena and Easton have combined?

Show your work

answer: _____ **tokens**

Order the numbers from **least to greatest**.

43,125 45,213 42,351

_____ _____ _____

Draw a line to match each figure.

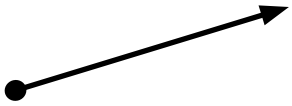

point

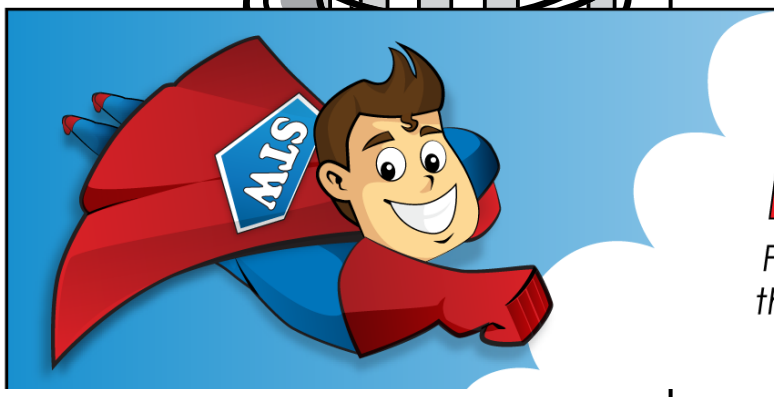

Preview

Please log in to download the printable version of this worksheet.

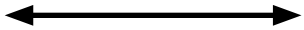

ray

Write the number in expanded and word form.

92,473

expanded: _____

_____

word: _____

_____

Divide.

Find the quotient of 36 divided by 9.

_____

30 ÷ 6 = _____

3)24

Math Buzz ANSWERS

Daily Math Practice
D
011-015

Keia had 16 ounces of milk. She poured an equal amount of milk into two bowls of cereal. How many ounces of milk did Keia pour into each bowl?

16 ÷ 2 = 8

answer: 8 ounces

Label each shape as open or closed.

open closed
open closed
closed open

Represent the number **41,685** on the place value chart below.

M	H Th	T Th	Th	H	T	O
		4	1	6	8	5

Write the number in word form.

forty-one thousand, six hundred eighty-five

Order the numbers from **least to greatest**.

5,293 2,935 3,532

2,935 3,532 5,293

Solve.

(171 + 897) + 6,328 = 7,396
1,068 + 6,328

519 + (1,973 + 4,756) = 7,248
519 + 6,729

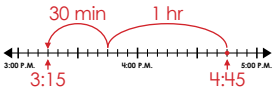

Roman ended soccer practice at 4:45 P.M. He was there for 1 hour and 30 minutes. Use the number line to find what time Roman's soccer practice started.

Add.

Find the sum of 64,092 and 31,768.

95,860

65,927 = 48,274 + 17,653

1 1 1
23,936
+ 59,580

Compare each set of numbers using the words "is greater than", "is less than", or "is equal to."

6,298 is less than 6,802

15,153 is greater than 12,365

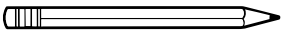

Choose the best unit to measure the mass of a pencil.

grams kilograms

Represent the number **75,329** on the place value chart below.

M	H Th	T Th	Th	H	T	O
		7	5	3	2	9

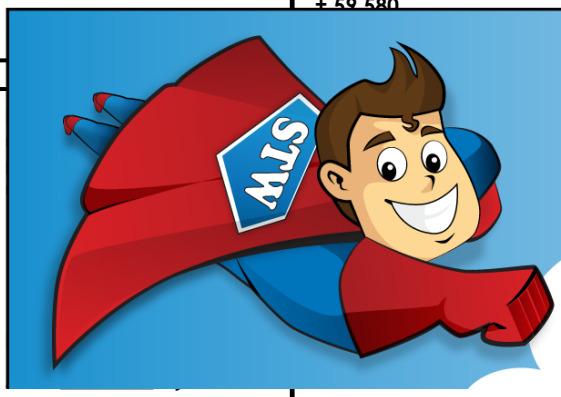

Write the number in expanded form.

70,000 + 5,000 + 300 +

Preview

Please log in to download the printable version of this worksheet.

How many classes have 21 students? 3

How many classes have fewer than 21 students? 6

How many total classes at Westwood Charter School? 20

Write the number in standard and word form.

50,000 + 3,000 + 200 + 60 + 8

standard: 53,268

word: fifty-three thousand, two hundred sixty-eight

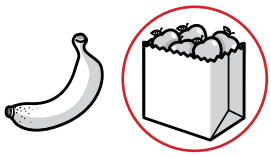

Circle the object that weighs about 3 pounds.

Subtract.

Find the difference between 56,423 and 18,365.

38,058

43,851 = 65,715 – 21,864

11 9 9
6 X 10 10 10
72,000
– 34,596
37,404

Round each number to the **nearest thousand**.

4,716 5,000

38,495 38,000

Jimena had 7 tokens to play games at the school carnival. Easton had two times as many tokens as Jimena. How many tokens did Jimena and Easton have combined?

7 x 2 = 14
14 + 7 = 21

answer: 21 tokens

Order the numbers from **least to greatest**.

43,125 45,213 42,351

42,351 43,125 45,213

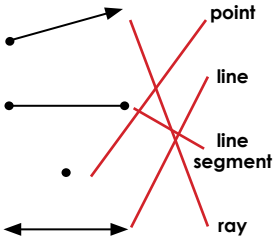

Draw a line to match each figure.

Write the number in expanded and word form.

92,473

expanded: 90,000 + 2,000 + 400 + 70 + 3

word: ninety-two thousand, four hundred seventy-three

Divide.

Find the quotient of 36 divided by 9.

4

30 ÷ 6 = 5

8
3 | 24