Name: _____

Daily Math Practice

C

031

Math Buzz

The Donnellys have family movie night every Saturday. The movie Liam chose is 107 minutes and the movie Harper chose is 130 minutes. How many more minutes is the movie Harper chose?

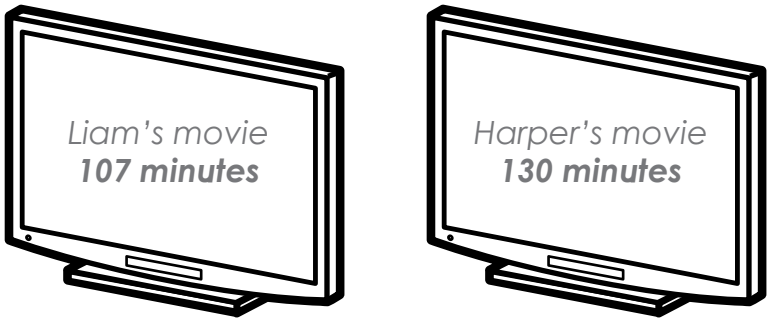

answer: _____ **minutes**

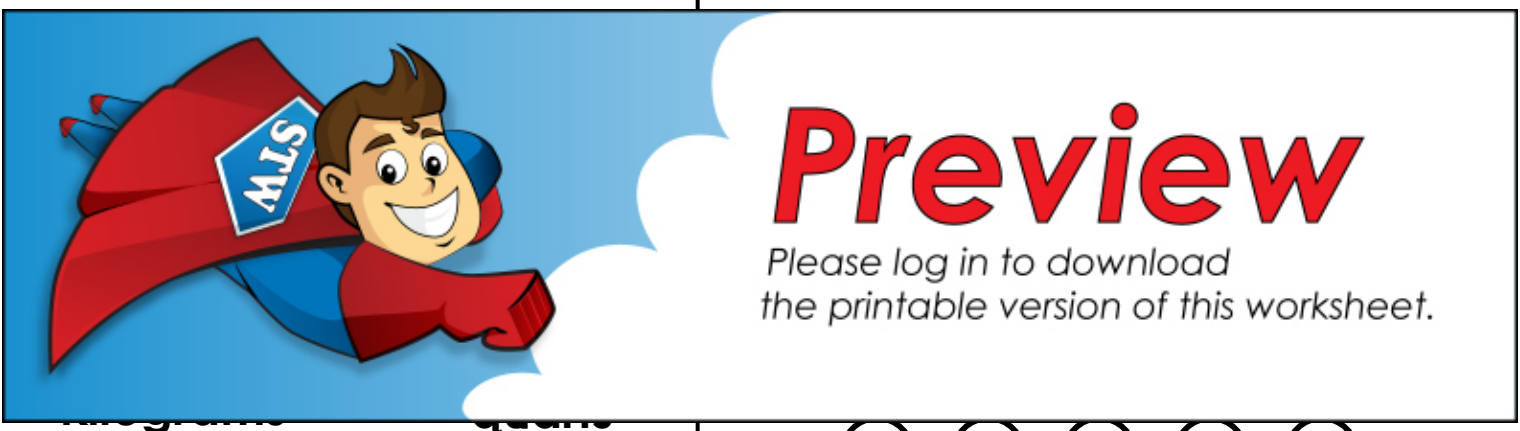

meters **pounds**

○ ○ ○ ○ ○

_____ + _____ + _____ + _____ = _____

Draw a line to match each number.

700 + 10 + 9	**709**
7 hundreds 9 ones	**790**
seven hundred ninety	**719**

Fill in the missing numbers.

538	**391**

800	
	163

Name: _____

Daily Math Practice

C

032

Math Buzz

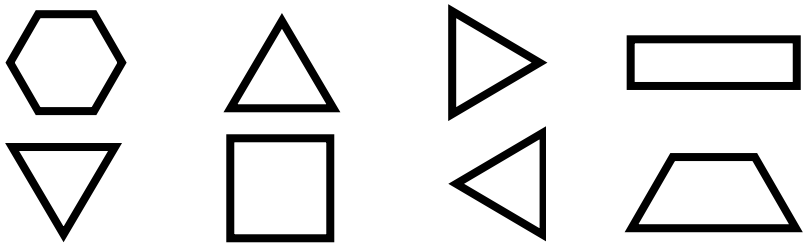

Color the shapes that have 3 angles.

Order the numbers from **least to greatest.**

560 **584** **526**

_____ _____ _____

Subtract. *Show your work*

Find the difference between 854 and 397

641

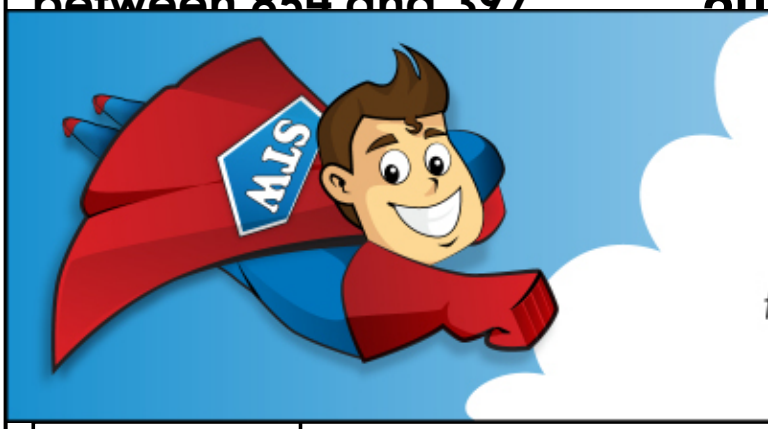

At the market, Taesha filled a bag with apples and a bag with oranges. The bag of oranges weighed 226 grams. The bag of apples weighed

Preview

Please log in to download the printable version of this worksheet.

Greyson	🍏🍏🍏🍏🍏🍏🍏🍏
Mr. Tamaka	🍏🍏🍏🍏🍏🍏
Arden	🍏🍏🍏🍏🍏🍏🍏🍏🍏
Mrs. Tamaka	🍏🍏🍏🍏🍏🍏🍏

Each 🍏 = 5 apples

How many apples did Greyson pick? answer: _____

How many more apples did Arden pick than Greyson? answer: _____

How many apples did Mr. and Mrs. Tamaka pick combined? answer: _____

Name: _____

Daily Math Practice

C

033

Math Buzz

Draw the hands on the clock to match the time shown.

4:38

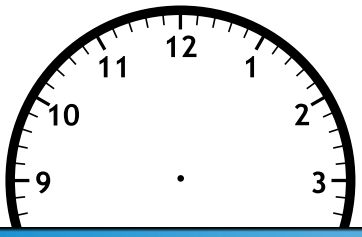

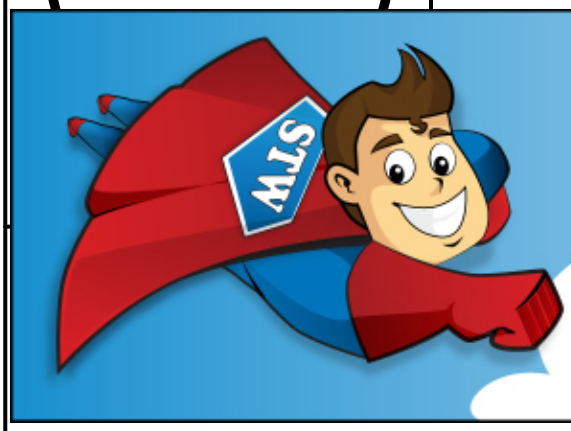

Declan bought a pencil and a folder from the school store. He paid with a $1 bill. How much change did Declan receive?

Show your work

School Store

Pencil.....15¢

Eraser.....10¢

Gel Pen.....50¢

Highlighter.....65¢

Folder.....30¢

Preview

Please log in to download the printable version of this worksheet.

_____

485 + 938 = _____

754
+ 292

Compare using >, <, =.

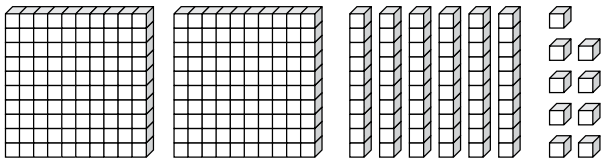

_____

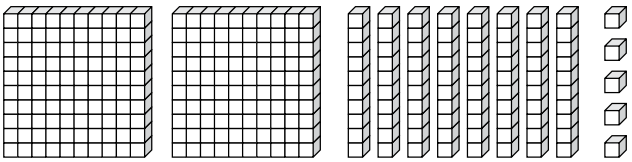

Name: _____

Daily Math Practice

C

034

Math Buzz

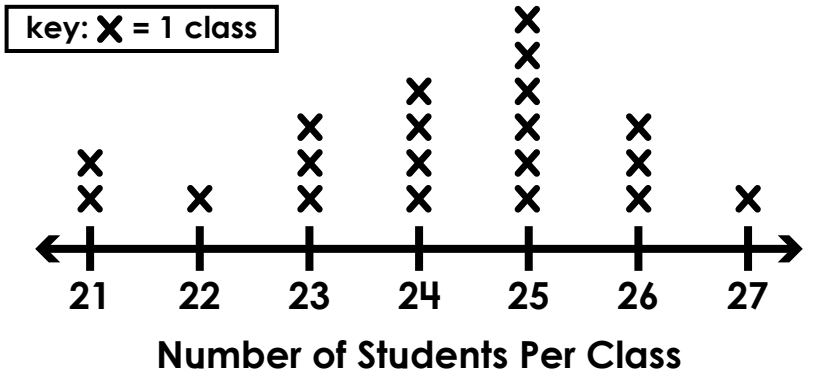

Art Classes

How many classes have 25 students?

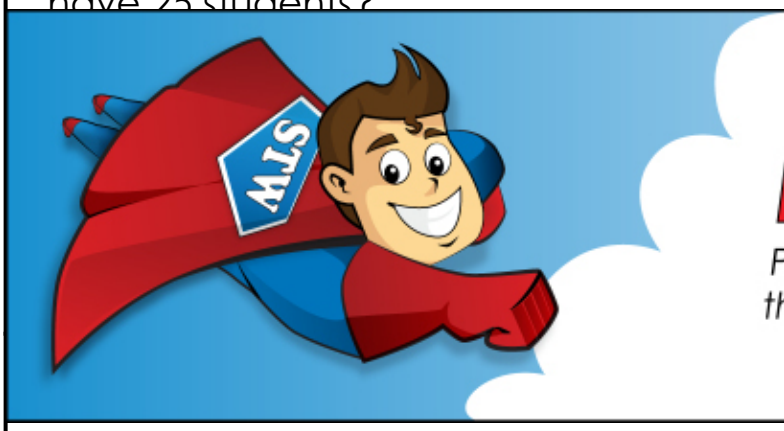

Show two ways to make 45¢.

Preview

Please log in to download the printable version of this worksheet.

nine hundred eighty _____ nine hundred eighteen

The school gymnasium has two sections of bleachers. At the pep rally, 347 students were seated in the first section and 282 students were seated in the other section. How many students were there in all?

Show your work

answer: _____ **students**

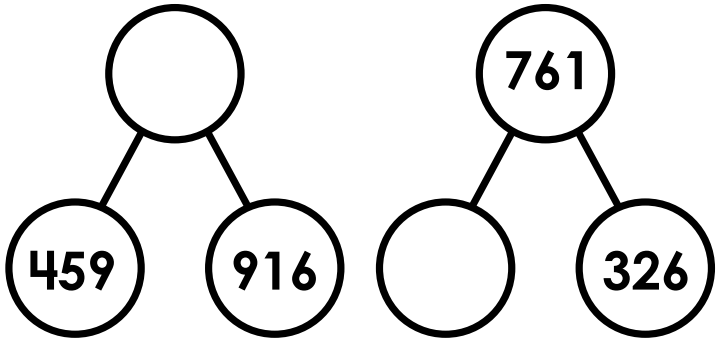

Fill in the missing numbers.

Name: _____

Daily Math Practice

C

035

Math Buzz

There are 5 rows of desks in Miss Bontempi's classroom. Each row has 5 desks. How many desks are there altogether?

Show your work

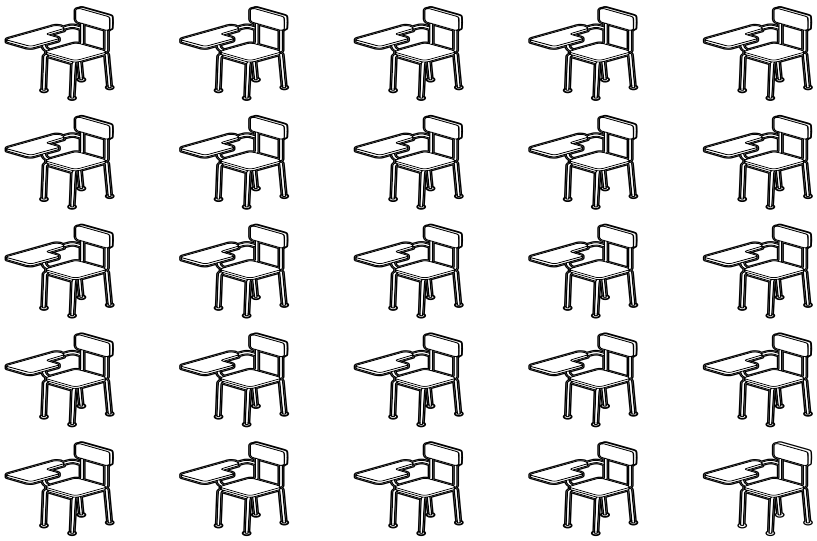

answer: _____ **desks**

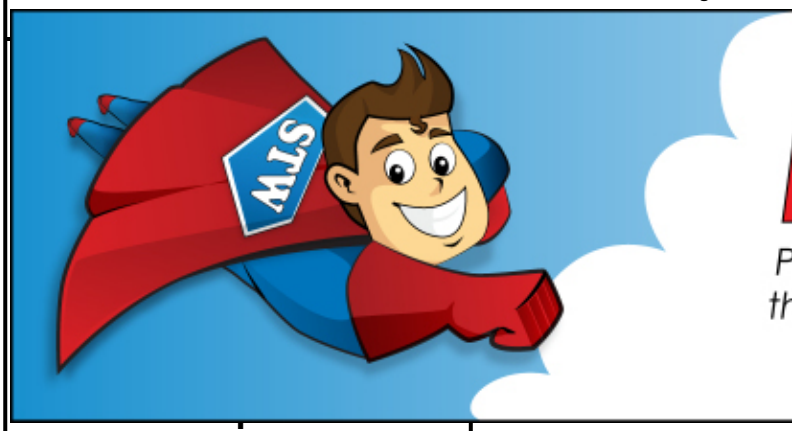

Preview

Please log in to download the printable version of this worksheet.

$\frac{1}{3}$

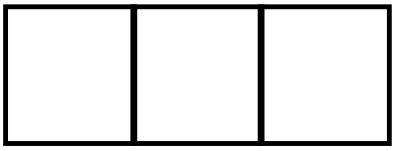

two-thirds

$\frac{2}{3}$

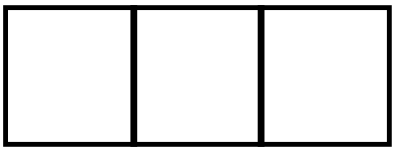

three-thirds

$\frac{3}{3}$

$$\begin{array}{r} 835 \\ -\ 489 \\ \hline \end{array} \qquad \begin{array}{r} 193 \\ +\ 641 \\ \hline \end{array}$$

654		
863		

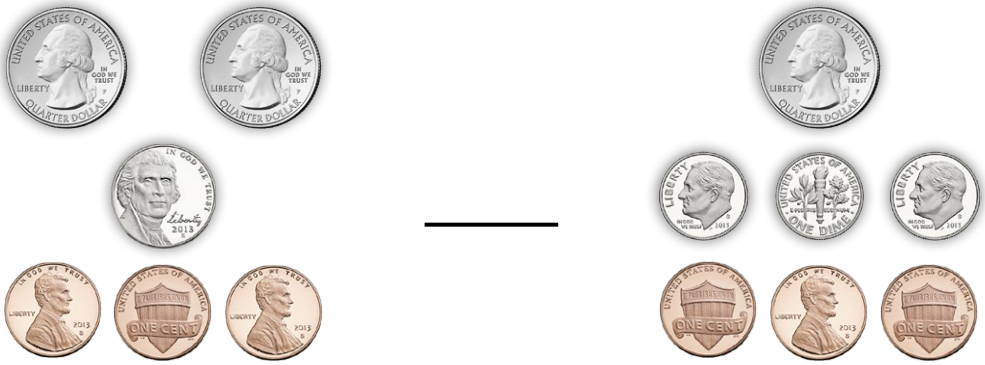

Compare using >, <, =.

_____

Math Buzz ANSWERS

Daily Math Practice C 031-035

The Donnellys have family movie night every Saturday. The movie Liam chose is 107 minutes and the movie Harper chose is 130 minutes. How many more minutes is the movie Harper chose?

Show your work

130 − 107 = 23

answer: 23 minutes

Circle the units for measuring length.

gallons, inches, centimeters, feet, kilograms, quarts, meters, pounds

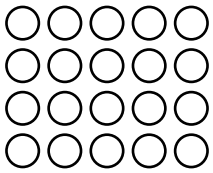

Use the array to complete the number sentence.

5 + 5 + 5 + 5 = 20

Draw a line to match each number.

700 + 10 + 9 — 709
7 hundreds 9 ones — 790
seven hundred ninety — 719

Fill in the missing numbers.

929	
538	391

538 + 391 = 929

800	
637	163

800 − 163 = 637

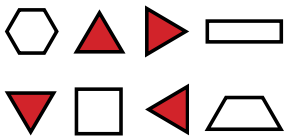

Color the shapes that have 3 angles.

Order the numbers from least to greatest.

560 584 526

526 560 584

Subtract. Show your work

Find the difference between 854 and 397.

457

920 − 585 = 335

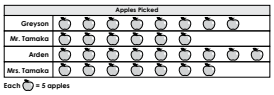

At the market, Taesha filled a bag with apples and a bag with oranges. The bag of oranges weighed 226 grams. The bag of apples weighed 454 grams more. How much did the bag of apples weigh?

Show your work

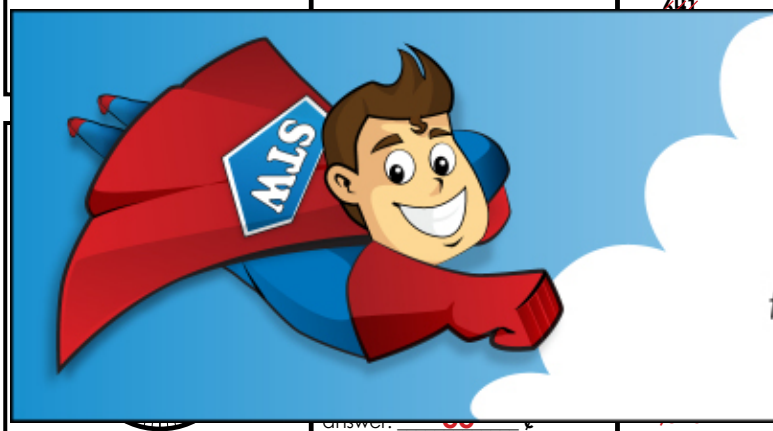

How many apples did Greyson pick?

40

How many more apples did Arden pick than Greyson?

5

Preview

Please log in to download the printable version of this worksheet.

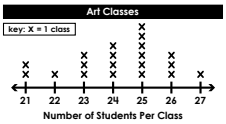

How many classes have 25 students? 6

How many classes have fewer than 25 students? 10

How many classes have more than 25 students? 4

Show two ways to make 45¢.

25¢ 10¢ 10¢

25¢ 5¢ 5¢ 10¢

(Note: answers may vary)

Compare using >, <, =.

nine hundred eighty > 980

nine hundred eighteen 918

The school gymnasium has two sections of bleachers. At the pep rally, 347 students were seated in the first section and 282 students were seated in the other section. How many students were there in all?

Show your work

347 + 282 = 629

answer: 629 students

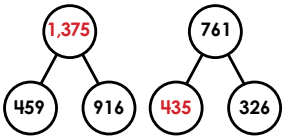

Fill in the missing numbers.

459 + 916 = 1,375

761 − 326 = 435

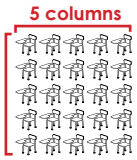

There are 5 rows of desks in Miss Bontempi's classroom. Each row has 5 desks. How many desks are there altogether?

Show your work

5 x 5 =25

answer: 25 desks

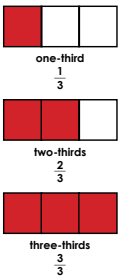

Shade to show each fraction.

Solve.

584 + 326 = 910

759 − 274 = 685

835 − 489 = 346

193 + 641 = 834

Round each number.

	Nearest Ten	Nearest Hundred
448	450	400
654	650	700
863	860	900

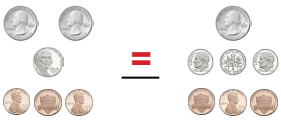

Compare using >, <, =.

58¢ = 58¢